Click to Print logout Challenges

Staff Selection Commission
(Government Of India)

REGISTRATION NUMBER :
EXAM DATE : 5-July-2017
EXAM NAME : SSC Examination
TOTAL MARKS : 200

CANDIDATE NAME :
EXAM START TIME : 14:45:00
EXAM DURATION : 02:00 Hrs
TOTAL NO OF QUESTIONS : 200

QID : 201 - In the following question, select the related word from the given alternatives.

Book : Pages : : Ladder : ?

निम्नलिखित प्रश्न में दिए गए विकल्पों मे से संबंधित शब्द को चुनिए।

पुस्तक : पृष्ठ : : सीढ़ी : ?

Options:
1) Steps
कदम
2) Walking
चलना
3) Parts
भाग
4) Levels
स्तर

Correct Answer: Steps
कदम

Candidate Answer: Steps
कदम

QID : 202 - In the following question, select the related word from the given alternatives.

Binocular : View : : ? : ?

निम्नलिखित प्रश्न में दिए गए विकल्पों मे से संबंधित शब्द को चुनिए।

दूरबीन : दर्शन : : ? : ?

Options:
1) Shovel : Scoop
करछा : निकालना
2) Spanner : Guard
नापनेवाला : रक्षक
3) Tongs : Bore
चिमटा : छिद्र
4) Chisel : Grind
छेनी : पीसना

Correct Answer: Shovel : Scoop
करछा : निकालना

Candidate Answer: Shovel : Scoop
करछा : निकालना

QID : 203 - In the following question, select the related letters from the given alternatives.

ABC : FFF : : MDP : ?

निम्नलिखित प्रश्न में दिए गए विकल्पों में से संबंधित अक्षरों को चुनिए।

ABC : FFF : : MDP : ?

Options:
1) RRR

2) HHH

3) RHS

4) RSH

Correct Answer: RHS
Candidate Answer: RHS

QID : 204 - In the following question, select the related letters from the given alternatives.

JMPQ : HKNO : : LCOP : ?

निम्नलिखित प्रश्न में दिए गए विकल्पों में से संबंधित अक्षरों को चुनिए।

JMPQ : HKNO : : LCOP : ?
Options:
1) JANM

2) JAMN

3) MAJP

4) JANN
Correct Answer: JAMN
Candidate Answer: JAMN

QID : 205 - In the following question, select the related number from the given alternatives.

11 : 1331 : : 12 : ?

निम्नलिखित प्रश्न में दिए गए विकल्पों में से संबंधित संख्या को चुनिए।

11 : 1331 : : 12 : ?
Options:
1) 1728

2) 728

3) 1528

4) 1628
Correct Answer: 1728
Candidate Answer: 1728

QID : 206 - In the following question, select the related number from the given alternatives.

6 : 215 : : 8 : ?

निम्नलिखित प्रश्न में दिए गए विकल्पों में से संबंधित संख्या को चुनिए।

6 : 215 : : 8 : ?
Options:
1) 510

2) 511

3) 512

4) 520
Correct Answer: 511
Candidate Answer: 511

QID : 207 - In the following question, select the odd word pair from the given alternatives.

निम्नलिखित प्रश्न में दिए गए विकल्पों में से विषम शब्द युग्म को चुनिए।

Options:
1) Dog : Puppy
कुत्ता : पिल्ला
2) Horse : Mare
घोड़ा : घोड़ी
3) Sheep : Lamb
भेड़ : मेमना
4) Cow : Calf
गाय : बछड़ा

Correct Answer: Horse : Mare
घोड़ा : घोड़ी

Candidate Answer: Horse : Mare
घोड़ा : घोड़ी

QID : 208 - In the following question, select the odd word pair from the given alternatives.

निम्नलिखित प्रश्न में दिए गए विकल्पों में से विषम शब्द युग्म को चुनिए।

Options:
1) Quadrilateral : Four
चतुर्भुज : चार
2) Octagon : Eight
अष्टभुज : आठ
3) Decagon : Ten
दशभुज : दस
4) Heptagon : Six
सप्तभुज : छः

Correct Answer: Heptagon : Six
सप्तभुज : छः

Candidate Answer: Heptagon : Six
सप्तभुज : छः

QID : 209 - In the following question, select the odd letters from the given alternatives.

निम्नलिखित प्रश्न में दिए गए विकल्पों में से विषम अक्षरों को चुनिए।

Options:
1) SZ

2) BJ

3) PW

4) MT
Correct Answer: BJ
Candidate Answer: BJ

QID : 210 - In the following question, select the odd letters from the given alternatives.

निम्नलिखित प्रश्न में दिए गए विकल्पों में से विषम अक्षरों को चुनिए।

Options:
1) BY

2) DW

3) FT

4) KP
Correct Answer: FT
Candidate Answer: FT

QID : 211 - In the following question, select the odd number pair from the given alternatives.

निम्नलिखित प्रश्न में दिए गए विकल्पों में से विषम संख्या युग्म को चुनिए।

Options:
1) 11 – 44

2) 8 – 34

3) 6 – 18

4) 12 – 72
Correct Answer: 8 – 34
Candidate Answer: 8 – 34

QID : 212 - In the following question, select the odd number pair from the given alternatives.

निम्नलिखित प्रश्न में दिए गए विकल्पों में से विषम संख्या युग्म को चुनिए।

Options:
1) 72 – 92

2) 33 – 53

3) 89 – 129

4) 60 – 80
Correct Answer: 89 – 129
Candidate Answer: 89 – 129

QID : 213 - Arrange the given words in the sequence in which they occur in the dictionary.

1. Pinned
2. Provoke
3. Pasture
4. Pale
5. Pond

निम्नलिखित शब्दों को शब्दकोश में आने वाले क्रम के अनुसार लिखें।

1. Pinned
2. Provoke
3. Pasture
4. Pale
5. Pond

Options:
1) 41352

2) 43152

3) 43512

4) 43215

Correct Answer: 43152

Candidate Answer: 43152

QID : 214 - Arrange the given words in the sequence in which they occur in the dictionary.

1. Pebble
2. Pager
3. Protect
4. Pest
5. Pray

निम्नलिखित शब्दों को शब्दकोश में आने वाले क्रम के अनुसार लिखें।

1. Pebble
2. Pager
3. Protect
4. Pest
5. Pray

Options:
1) 21453

2) 24153

3) 25143

4) 25413

Correct Answer: 21453

Candidate Answer: 21453

QID : 215 - A series is given with one term missing. Select the correct alternative from the given ones that will complete the series.

MP, OR, QT, SV, ?

एक अनुक्रम दिया गया है, जिसमें से एक पद लुप्त है। दिए गए विकल्पों में से वह सही विकल्प चुनिए, जो अनुक्रम को पूरा करे।

MP, OR, QT, SV, ?

Options:
1) UX

2) TW

3) TU

4) XU

Correct Answer: UX

Candidate Answer: UX

QID : 216 - A series is given with one term missing. Select the correct alternative from the given ones that will complete the series.

AAZ, CDX, EGV, ?

एक अनुक्रम दिया गया है, जिसमें से एक पद लुप्त है। दिए गए विकल्पों में से वह सही विकल्प चुनिए, जो अनुक्रम को पूरा करे।

AAZ, CDX, EGV, ?

Options:
1) FGT

2) GIT

3) GHT

4) GJT
Correct Answer: GJT
Candidate Answer: GJT

QID : 217 - In the following question, select the missing number from the given series.

2, 3, 8, 27, ?

निम्नलिखित प्रश्न में दिए गए विकल्पों में से लुप्त अंक ज्ञात कीजिए।

2, 3, 8, 27, ?
Options:
1) 76

2) 84

3) 112

4) 124
Correct Answer: 112
Candidate Answer: [NOT ANSWERED]

QID : 218 - In the following question, select the missing number from the given series.

3, 17, 73, 297, ?

निम्नलिखित प्रश्न में दिए गए विकल्पों में से लुप्त अंक ज्ञात कीजिए।

3, 17, 73, 297, ?
Options:
1) 1087

2) 1193

3) 2117

4) 2197
Correct Answer: 1193
Candidate Answer: [NOT ANSWERED]

QID : 219 - In a class of 52 children, Bilal's rank is 11th from the bottom. Salman is 9 ranks above Bilal. What is Salman's rank from the top?

52 बच्चों की एक कक्षा में, बिलाल का स्थान नीचे से 11 वाँ है। सलमान, बिलाल से 9 स्थान ऊपर है। ऊपर से सलमान का क्या स्थान है?

Options:
1) 37th
37 वाँ
2) 33rd
33 वाँ
3) 38th
38 वाँ
4) 35th
35 वाँ

Correct Answer: 33rd
33 वाँ
Candidate Answer: [NOT ANSWERED]

QID : 220 - The ratio of present ages of Kamal and Vikram is 9 : 4. If the age of Kamal ten years ago was 44 years, then what is the present age (in years) of Vikram?

कमल तथा विक्रम की वर्तमान आयु का अनुपात 9 : 4 है। यदि दस वर्ष पूर्व कमल की आयु 44 वर्ष होगी, तो विक्रम की वर्तमान आयु (वर्षों में) क्या है?

Options:
1) 24
2) 28
3) 20
4) 22
Correct Answer: 24
Candidate Answer: 24

QID : 221 - Vikram remembers that his son Vihan's birthday is after 25th December. Vikram's wife remember that Vihan's birthday is after 23rd December but before 27th December. On which date of December is Vihan's birthday?

विक्रम को याद है की उसके पुत्र विहान का जन्मदिन 25 दिसम्बर के बाद है। विक्रम की पत्नी को याद है की विहान का जन्मदिन 23 दिसम्बर के बाद लेकिन 27 दिसम्बर से पहले है। विहान का जन्मदिन दिसम्बर की कौन-सी तारीख को है?

Options:
1) 23

2) 24

3) 25

4) 26
Correct Answer: 26
Candidate Answer: 26

QID : 222 - In the following question, select the word which cannot be formed using the letters of the given word.

CORPORATION

निम्नलिखित विकल्पों में से वह शब्द चुनिए जो दिए गए शब्द के अक्षरों का प्रयोग करके नहीं बनाया जा सकता।

CORPORATION
Options:
1) RATIO

2) REPORT

3) PORT

4) TORN
Correct Answer: REPORT
Candidate Answer: REPORT

QID : 223 - In the following question, select the word which cannot be formed using the letters of the given word.

PARTICULARLY

निम्नलिखित विकल्पों में से वह शब्द चुनिए जो दिए गए शब्द के अक्षरों का प्रयोग करके नहीं बनाया जा सकता।

PARTICULARLY
Options:
1) RALLY

2) TALCUM

3) CULT

4) PART
Correct Answer: TALCUM
Candidate Answer: TALCUM

QID : 224 - In a certain code language, **"TAIL"** is written as **"42"** and **"BANT"** is written as **"37"**. How is **"GODY"** written in that code language?

एक विशिष्ट कोड भाषा में, **"TAIL"** को **"42"** लिखा जाता है तथा **"BANT"** को **"37"** लिखा जाता है। इस कोड भाषा में **"GODY"** को किस प्रकार लिखा जाएगा?

Options:
1) 79

2) 51

3) 68

4) 73
Correct Answer: 51
Candidate Answer: 51

QID : 225 - In a certain code language, **"CURING"** is written as **"XFIRMT"** and **"TRACED"** is written as **"GIZXVW"**. How is **"LATELY"** written in that code language?

एक विशिष्ट कोड भाषा में, **"CURING"** को **"XFIRMT"** लिखा जाता है तथा **"TRACED"** को **"GIZXVW"** लिखा जाता है। इस कोड भाषा में **"LATELY"** को किस प्रकार लिखा जाएगा?

Options:
1) QZXHQD

2) RXGVRC

3) OZGVOB

4) NXHVNB
Correct Answer: OZGVOB
Candidate Answer: OZGVOB

QID : 226 - If "@" denotes "multiplied by", "$" denotes "subtracted from", "%" denotes "added to" and "&" denotes "divided by", then which of the following equation must be true?

यदि "@" का अर्थ "गुणा" है, "$" का अर्थ "घटाव" है, "%" का अर्थ "जोड़" है तथा "&" का अर्थ "भाग" है, तो निम्नलिखित में से कौन सा समीकरण सही है?

Options:
1) 7 % 9 & 3 $ 5 = 4

2) 4 % 3 @ 6 $ 9 = 12

3) 3 @ 9 % 6 & 2 = 30

4) 6 % 9 @ 2 $ 7 = 16
Correct Answer: 3 @ 9 % 6 & 2 = 30
Candidate Answer: 3 @ 9 % 6 & 2 = 30

QID : 227 - In the following question, correct the equation by interchanging two numbers.

3 – 4 + 12 × 6 ÷ 8 = 28

निम्नलिखित प्रश्न में, किन्ही दो संख्याओं को आपस में परस्पर बदलकर दिए गए समीकरण को सही कीजिए।

3 – 4 + 12 × 6 ÷ 8 = 28
Options:
1) 3 and 4
3 तथा 4
2) 4 and 8
4 तथा 8
3) 3 and 8
3 तथा 8
4) 4 and 6
4 तथा 6
Correct Answer: 3 and 8
3 तथा 8
Candidate Answer: 4 and 6
4 तथा 6

QID : 228 - If **4^2 θ 2 α 16 = 146** and **3^2 θ 5 α 18 = 77**, then **4^2 θ 4 α 39 = ?**

यदि **4^2 θ 2 α 16 = 146** तथा **3^2 θ 5 α 18 = 77** हो, तो **4^2 θ 4 α 39 = ?**
Options:
1) 108
2) 125
3) 203
4) 184
Correct Answer: 125
Candidate Answer: [NOT ANSWERED]

QID : 229 - If **6 A 7 B 3 = 60** and **11 A 9 B 6 = 165**, then **10 A 11 B 5 = ?**

यदि **6 A 7 B 3 = 60** तथा **11 A 9 B 6 = 165** हो, तो **10 A 11 B 5 = ?**
Options:
1) 105
2) 160
3) 165
4) 180
Correct Answer: 160
Candidate Answer: 160

QID : 230 -

In the following question, select the number which can be placed at the sign of question mark (?) from the given alternatives.

निम्नलिखित प्रश्न में दिए गए विकल्पों में से प्रश्न चिन्ह (?) के स्थान पर आने वाली संख्या को चुनिए।

8	24
216	72

12	36
324	108

14	42
?	126

Options:
1) 178

2) 252

3) 378

4) 630
Correct Answer: 378
Candidate Answer: 378

QID : 231 -

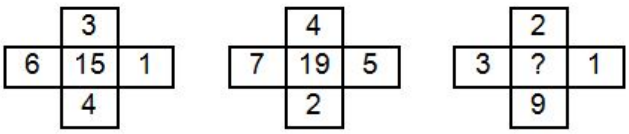

In the following question, select the number which can be placed at the sign of question mark (?) from the given alternatives.

निम्नलिखित प्रश्न में दिए गए विकल्पों में से प्रश्न चिन्ह (?) के स्थान पर आने वाली संख्या को चुनिए।

Options:
1) 16

2) 17

3) 18

4) 19
Correct Answer: 16
Candidate Answer: 16

QID : 232 -

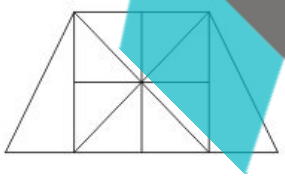

How many triangles are there in the given figure?

दी गई आकृति में कितने त्रिभुज हैं?

Options:
1) 16

2) 18

3) 20

4) 24
Correct Answer: 20
Candidate Answer: [NOT ANSWERED]

QID : 233 -

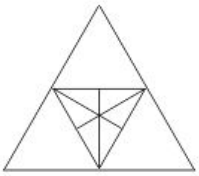

How many triangles are there in the given figure?

दी गई आकृति में कितने त्रिभुज हैं?

Options:
1) 16

2) 18

3) 19

4) 20
Correct Answer: 20
Candidate Answer: [NOT ANSWERED]

QID : 234 - In each of the following question below are given some statements followed by some conclusions. Taking the given statements to be true even if they seem to be at variance from commonly known facts, read all the conclusions and then decide which of the given conclusion logically follows the given statements.

Statements:
I. All cups are plates.
II. No plate is spoon.
III. Some spoons are pens.

Conclusions:
I. Some pens are cups.
II. Some cups are spoons.
III. No cup is spoon.
IV. Some pens are not cups.

नीचे दिए गए प्रत्येक प्रश्न में कुछ कथन और उनके बाद उन कथनों पर आधारित कुछ निष्कर्ष दिए गए हैं, हालांकि उनमें सामान्य ज्ञात तथ्यों से भिन्नता हो सकती है। सभी निष्कर्ष पढ़ें और फिर निर्धारित करें कि दिए गए कौन से निष्कर्ष, दिए गए कथनों के आधार पर युक्तिसंगत हैं।

कथन:
I. सभी कप प्लेटें हैं।
II. कोई प्लेट चम्मच नहीं है।
III. कुछ चम्मचें पेन नहीं हैं।

निष्कर्ष:
I. कुछ पेन कप हैं।
II. कुछ कप चम्मचें हैं।
III. कोई कप चम्मच नहीं है।
IV. कुछ पेन कप नहीं हैं।

Options:
1) Only conclusion (II) and (III) follow
केवल निष्कर्ष (II) तथा निष्कर्ष (III) सही हैं
2) Only conclusion (III) and (IV) follow
केवल निष्कर्ष (III) तथा निष्कर्ष (IV) सही हैं
3) Only conclusion (I) and (IV) follow
केवल निष्कर्ष (I) तथा निष्कर्ष (IV) सही हैं
4) Only conclusion (I), (II) and (III) follow
केवल निष्कर्ष (I), (II) तथा निष्कर्ष (III) सही हैं

Correct Answer: Only conclusion (III) and (IV) follow
केवल निष्कर्ष (III) तथा निष्कर्ष (IV) सही हैं

Candidate Answer: Only conclusion (III) and (IV) follow
केवल निष्कर्ष (III) तथा निष्कर्ष (IV) सही हैं

QID : 235 - In each of the following question below are given some statements followed by some conclusions. Taking the given statements to be true even if they seem to be at variance from commonly known facts, read all the conclusions and then decide which of the given conclusion logically follows the given statements.

Statements:
I. All pens are pencils.
II. No pencil is eraser.
III. Some cups are erasers.

Conclusions:
I. Some cups are not pencils.
II. Some cups are not pens.
III. Some pencils are not cups.
IV. No pen is eraser.

नीचे दिए गए प्रत्येक प्रश्न में कुछ कथन और उनके बाद उन कथनों पर आधारित कुछ निष्कर्ष दिए गए हैं, हालांकि उनमें सामान्य ज्ञात तथ्यों से भिन्नता हो सकती है। सभी निष्कर्ष पढ़ें और फिर निर्धारित करें कि दिए गए कौन से निष्कर्ष, दिए गए कथनों के आधार पर युक्तिसंगत हैं।

कथन:
I. सभी पेन पेसिंलें हैं।
II. कोई पेसिंल रबर नहीं है।
III. कुछ कप रबर हैं।

निष्कर्ष:
I. कुछ कप पेसिंले नहीं हैं।
II. कुछ कप पेन नहीं हैं।
III. कुछ पेसिंल कप नहीं है।
IV. कोई पेन रबर नहीं है।

Options:
1) Only conclusion (I), (II) and (III) follow
केवल निष्कर्ष (I), (II) तथा निष्कर्ष (III) सही हैं
2) Only conclusion (II) and (IV) follow
केवल निष्कर्ष (II) तथा निष्कर्ष (IV) सही हैं
3) Only conclusion (I), (II) and (IV) follow
केवल निष्कर्ष (I), (II) तथा निष्कर्ष (IV) सही हैं
4) All conclusions follow
सभी निष्कर्ष सही हैं

Correct Answer: Only conclusion (I), (II) and (IV) follow
केवल निष्कर्ष (I), (II) तथा निष्कर्ष (IV) सही हैं

Candidate Answer: All conclusions follow
सभी निष्कर्ष सही हैं

QID : 236 -

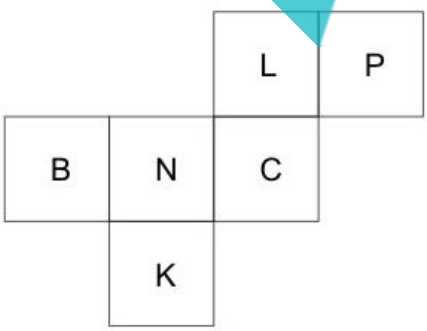

From the given options, which answer figure can be formed by folding the figure given in the question?

निम्नलिखित विकल्पों में से कौन सी उत्तर आकृति प्रश्न में दी गई आकृति को मोड़कर बनाई जा सकती है?

Options:

1)

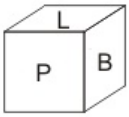

2)

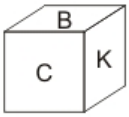

3)

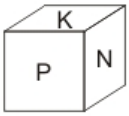

4)

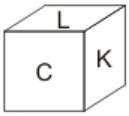

Correct Answer:

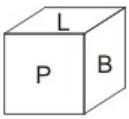

Candidate Answer: [NOT ANSWERED]

QID : 237 -

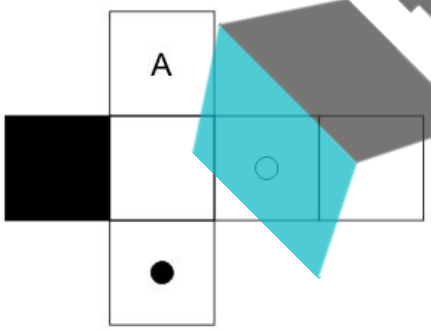

From the given options, which answer figure can be formed by folding the figure given in the question?

निम्नलिखित विकल्पों में से कौन सी आकृति प्रश्न में दी गई आकृति को मोड़कर बनाई जा सकती है?

Options:

1)

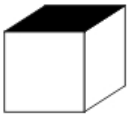

2)

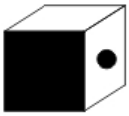

3)

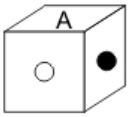

4)

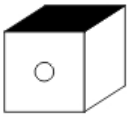

Correct Answer:

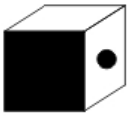

Candidate Answer:

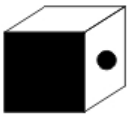

QID : 238 -

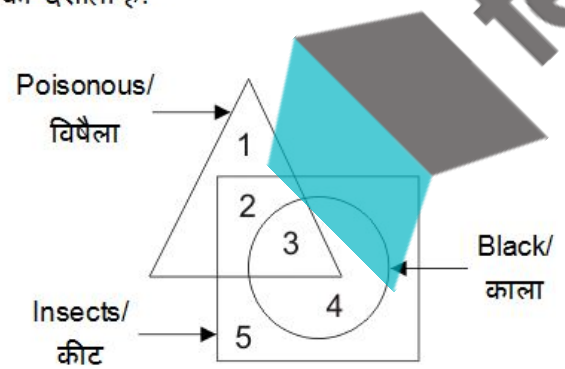

In the given figure, which number represents poisonous insects which are not black?

दी गई आकृति में, कौन सा अंक विषैले कीट जो काले नहीं हैं, को दर्शाता है?

Options:

1) 2

2) 3

3) 4

4) 5

Correct Answer: 2

Candidate Answer: 2

QID : 239 -

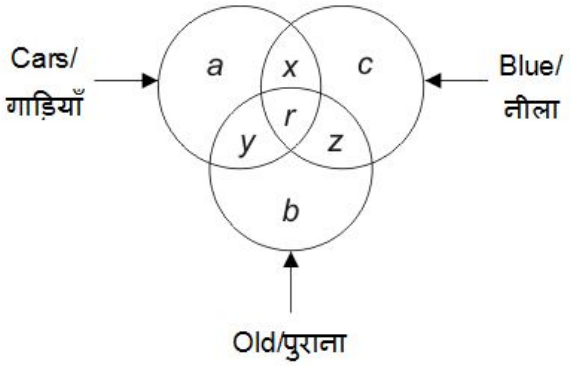

In the given figure, which alphabet/alphabets represent old cars?

दी गई आकृति में, कौन सा/से अक्षर पुरानी गाड़ियों को दर्शाता/दर्शाते है/हैं?

Options:
1) y and r
y तथा r
2) y

3) a, y and b
a, y तथा b
4) a and b
a तथा b

Correct Answer: y and r
y तथा r

Candidate Answer: y

QID : 240 -

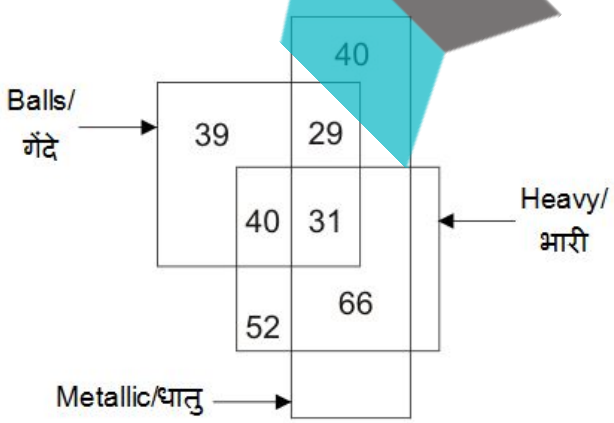

In the given figure, how many metallic balls are also heavy?

दी गई आकृति में, कितनी धातु की गेंदे भारी भी हैं?

Options:
1) 97

2) 71

3) 31

4) 66

Correct Answer: 31
Candidate Answer: 31

QID : 241 -

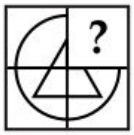

Which answer figure will complete the pattern in the question figure?

कौन सी उत्तर आकृति प्रश्न आकृति के प्रतिरूप को पूरा करेगी?

Options:

1)

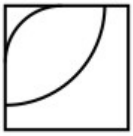

2)

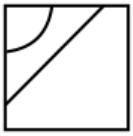

3)

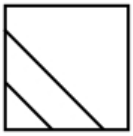

4)

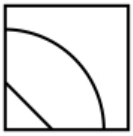

Correct Answer:

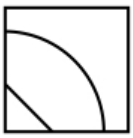

Candidate Answer:

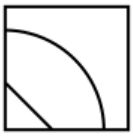

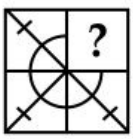

QID : 242 -

Which answer figure will complete the pattern in the question figure?

कौन सी उत्तर आकृति प्रश्न आकृति के प्रतिरूप को पूरा करेगी?

Options:

1)

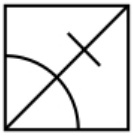

2)

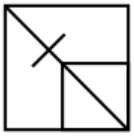

3)

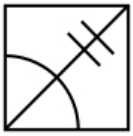

4)

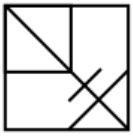

Correct Answer:

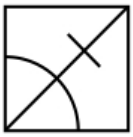

Candidate Answer:

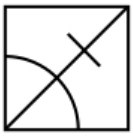

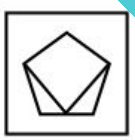

QID : 243 -

From the given answer figures, select the one in which the question figure is hidden/embedded.

दी गई उत्तर आकृतियों में से उस उत्तर आकृति को चुनिए जिस में प्रश्न आकृति निहित है।

testbook

Options:

1)

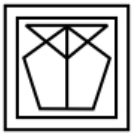

2)

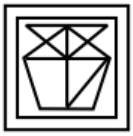

3)

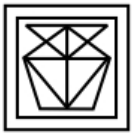

4)

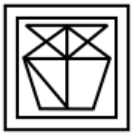

Correct Answer:

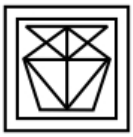

Candidate Answer:

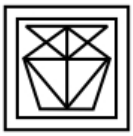

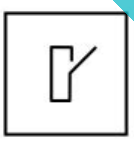

QID : 244 -

From the given answer figures, select the one in which the question figure is hidden/embedded.

दी गई उत्तर आकृतियों में से उस उत्तर आकृति को चुनिए जिस में प्रश्न आकृति निहित है।

Options:

1)

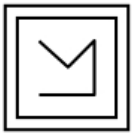

2)

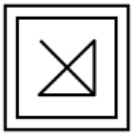

3)

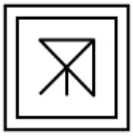

4)

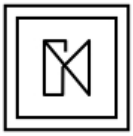

Correct Answer:

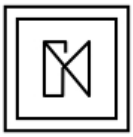

Candidate Answer:

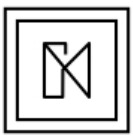

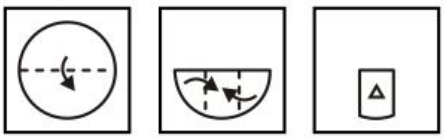

QID : 245 -

A piece of paper is folded and punched as shown below in the question figures. From the given answer figures, indicate how it will appear when opened?

नीचे के प्रश्न आकृतियों में दिखाए अनुसार कागज को मोड़कर छेदने तथा खोलने के बाद वह किस उत्तर आकृति जैसा दिखाई देगा?

Options:

1)

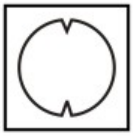

2)

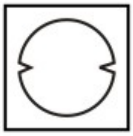

3)

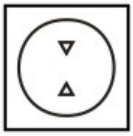

4)

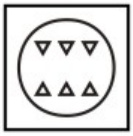

Correct Answer:

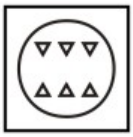

Candidate Answer:

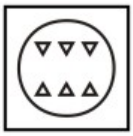

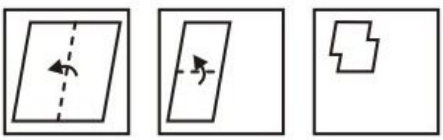

QID : 246 -

A piece of paper is folded and punched as shown below in the question figures. From the given answer figures, indicate how it will appear when opened?

नीचे के प्रश्न आकृतियों में दिखाए अनुसार कागज को मोड़कर छेदने तथा खोलने के बाद वह किस उत्तर आकृति जैसा दिखाई देगा?

Options:

1)

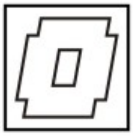

2)

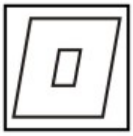

3)

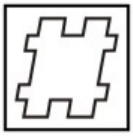

4)

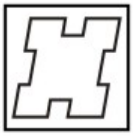

Correct Answer:

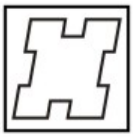

Candidate Answer:

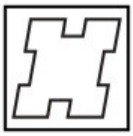

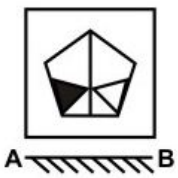

QID : 247 -

If a mirror is placed on the line AB, then which of the answer figures is the right image of the given figure?

यदि एक दर्पण को AB रेखा पर रखा जाए, तो दी गई उत्तर आकृतियों में से कौन सी आकृति प्रश्न आकृति की सही प्रतिबिम्ब होगी?

Options:

1)

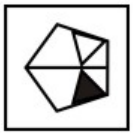

2)

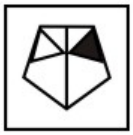

3)

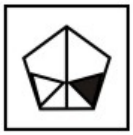

4)

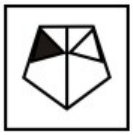

Correct Answer:

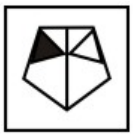

Candidate Answer:

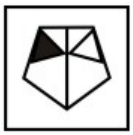

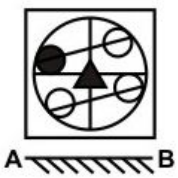

QID : 248 -

If a mirror is placed on the line AB, then which of the answer figures is the right image of the given figure?

यदि एक दर्पण को AB रेखा पर रखा जाए, तो दी गई उत्तर आकृतियों में से कौन सी आकृति प्रश्न आकृति की सही प्रतिबिम्ब होगी?

Options:

1)

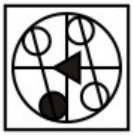

2)

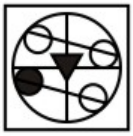

3)

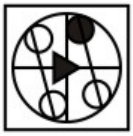

4)

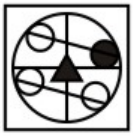

Correct Answer:

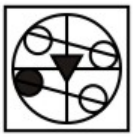

Candidate Answer:

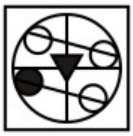

QID : 249 -

A word is represented by only one set of numbers as given in any one of the alternatives. The sets of numbers given in the alternatives are represented by two classes of alphabets as shown in the given two matrices. The columns and rows of **Matrix-I** are numbered from 0 to 4 and that of **Matrix-II** are numbered from 5 to 9. A letter from these matrices can be represented first by its row and next by its column, for example, **'L'** can be represented by 11, 42, etc., and **'A'** can be represented by 65, 96, etc. Similarly, you have to identify the set for the word "**FISH**".

एक शब्द केवल एक संख्या-समूह द्वारा दर्शाया गया है, जैसा कि विकल्पों में से किसी एक में दिया गया है। विकल्पों में दिए गए संख्या-समूह अक्षरों के दो वर्गों द्वारा दर्शाए गए हैं, जैसा कि दिए गए दो आव्यूहों में है। **आव्यूह-I** के स्तम्भ और पंक्ति की संख्या 0 से 4 है और **आव्यूह-II** की 5 से 9। इन आव्यूहों से एक अक्षर को पहले उसकी पंक्ति और बाद में स्तम्भ संख्या द्वारा दर्शाया जा सकता है। उदाहरण के लिए **'L'** को 11, 42, आदि द्वारा दर्शाया जा सकता है तथा **'A'** को 65, 96, आदि द्वारा दर्शाया जा सकता है। इसी तरह से आपको प्रश्न में दिए शब्द "**FISH**" के लिए समूह को पहचानना है।

Matrix-I
आव्यूह-I

	0	1	2	3	4
0	P	I	Y	F	L
1	F	L	P	I	Y
2	I	Y	F	L	P
3	L	P	I	Y	F
4	Y	F	L	P	I

Matrix-II
आव्यूह-II

	5	6	7	8	9
5	H	S	E	A	P
6	A	P	H	S	E
7	S	E	A	P	H
8	P	H	S	E	A
9	E	A	P	H	S

Options:
1) 34, 02, 56, 67

2) 03, 20, 69, 79

3) 22, 13, 75, 98

4) 10, 43, 99, 55
Correct Answer: 22, 13, 75, 98
Candidate Answer: 22, 13, 75, 98

QID : 250 -

A word is represented by only one set of numbers as given in any one of the alternatives. The sets of numbers given in the alternatives are represented by two classes of alphabets as shown in the given two matrices. The columns and rows of **Matrix-I** are numbered from 0 to 4 and that of **Matrix-II** are numbered from 5 to 9. A letter from these matrices can be represented first by its row and next by its column, for example, **'M'** can be represented by 22, 44, etc., and **'T'** can be represented by 67, 96, etc. Similarly, you have to identify the set for the word **"CROPS"**.

एक शब्द केवल एक संख्या-समूह द्वारा दर्शाया गया है, जैसा कि विकल्पों में से किसी एक में दिया गया है। विकल्पों में दिए गए संख्या-समूह अक्षरों के दो वर्गों द्वारा दर्शाए गए हैं, जैसा कि दिए गए दो आव्यूहों में है। **आव्यूह-I** के स्तम्भ और पंक्ति की संख्या 0 से 4 है और **आव्यूह-II** की 5 से 9। इन आव्यूहों से एक अक्षर को पहले उसकी पंक्ति और बाद में स्तम्भ संख्या द्वारा दर्शाया जा सकता है। उदाहरण के लिए **'M'** को 22, 44, आदि द्वारा दर्शाया जा सकता है तथा **'T'** को 67, 96, आदि द्वारा दर्शाया जा सकता है। इसी तरह से आपको प्रश्न में दिए शब्द **"CROPS"** के लिए समूह को पहचानना है।

Matrix-I
आव्यूह-I

	0	1	2	3	4
0	M	C	O	S	N
1	C	N	S	M	O
2	N	O	M	C	S
3	S	M	N	O	C
4	O	S	C	N	M

Matrix-II
आव्यूह-II

	5	6	7	8	9
5	T	U	Q	P	R
6	P	R	T	U	Q
7	U	Q	P	R	T
8	Q	P	R	T	U
9	R	T	U	Q	P

Options:
1) 10, 59, 02, 65, 00

2) 23, 78, 14, 99, 30

3) 42, 95, 40, 76, 03

4) 34, 66, 33, 86, 22
Correct Answer: 23, 78, 14, 99, 30
Candidate Answer: 23, 78, 14, 99, 30

QID : 251 - Which of the following is the prime reason for inflation?

निम्नलिखित में से मुद्रास्फीति का मुख्य कारण कौन है?

Options:
1) Decrease in money supply
पूँजी पूर्ति में कमी
2) Increase in money supply
पूँजी पूर्ति में वृद्धि
3) Decrease in supply of goods
वस्तु की पूर्ति में कमी
4) Increase in government cash
सरकारी पूँजी में वृद्धि

Correct Answer: Increase in money supply
पूँजी पूर्ति में वृद्धि

Candidate Answer: [NOT ANSWERED]

QID : 252 - What is Disposable Personal Income?

वैयक्तिक प्रयोज्य आय से क्या अभिप्राय है?

Options:
1) Personal Income + Subsidies
व्यक्तिगत आय + अनुदान
2) Personal Income – Subsidies
व्यक्तिगत आय – अनुदान
3) Personal Income – Direct Taxes
व्यक्तिगत आय – प्रत्यक्ष कर
4) Personal Income – Indirect Taxes
व्यक्तिगत आय – अप्रत्यक्ष कर

Correct Answer: Personal Income – Direct Taxes
व्यक्तिगत आय – प्रत्यक्ष कर

Candidate Answer: [NOT ANSWERED]

QID : 253 - What is the full form of CRR?

सीआरआर का असंक्षिप्त रूप क्या है?

Options:
1) Cash Return Ratio
नकद वापसी अनुपात
2) Cash Reserve Ratio
नकद आरक्षित अनुपात
3) Cash Revenue Ratio
नकद राजस्व अनुपात
4) Cash Return Reserve
नकद वापसी आरक्षित

Correct Answer: Cash Reserve Ratio
नकद आरक्षित अनुपात

Candidate Answer: Cash Reserve Ratio
नकद आरक्षित अनुपात

QID : 254 - Which among the following is used to measure slope of indifference curve?

निम्नलिखित में से किसका प्रयोग अपक्षपात वक्र के झुकाव को मापने के लिए किया जाता है?

Options:
1) Marginal Rate of Transformation
परिवर्तन की सीमांत दर
2) Marginal Rate of Substitution
प्रतिस्थापन की सीमांत दर
3) Marginal Rate of Technical Substitution
तकनीकी प्रतिस्थापन की सीमांत दर
4) None of these
इनमें से कोई नहीं

Correct Answer: Marginal Rate of Substitution
प्रतिस्थापन की सीमांत दर

Candidate Answer: [NOT ANSWERED]

QID : 255 - 'Food For Work Programme' was introduced at time of which Five Year Plan?

निम्नलिखित में से किस पंचवर्षीय योजना के समय 'कार्य के लिए खाद्य योजना' आरंभ की गई थी?

Options:
1) Fifth
पाँचवी
2) Tenth
दसवाँ
3) Seventh
सातवीं
4) Ninth
नौवीं

Correct Answer: Tenth
दसवाँ

Candidate Answer: [NOT ANSWERED]

QID : 256 - Which type of federalism is seen in India?

भारत में किस प्रकार का संघवाद देखा जाता है?

Options:
1) Coming together federation
साथ आकर संघ बनाना
2) Holding together federation
संघ बनाकर राज्यों का गठन करना
3) Coming together federation and Holding together federation both
साथ आकर संघ बनाना तथा संघ बनाकर राज्यों का गठन करना दोनों
4) None of these
इनमें से कोई नहीं

Correct Answer: Holding together federation
संघ बनाकर राज्यों का गठन करना

Candidate Answer: [NOT ANSWERED]

QID : 257 -

Match the following.

निम्नलिखित का मिलान कीजिए।

Term / शब्द	Meaning / अर्थ
1. Executive कार्यपालिका	a. An institution empowered to administer justice and provide a mechanism for the resolution of legal disputes. एक राजनैतिक संस्था जिसके पास न्याय करने तथा कानूनी विवादों के निबटारे का अधिकार होता है।
2. Judiciary न्यायपालिका	b. An assembly of people's representatives with the power to enact laws for a country. जनप्रतिनिधियों की सभा जिसके पास देश का कानून बनाने का अधिकार होता है।
3. Legislature विधानसभा	c. A body of persons having authority to initiate major policies, make decisions and implement them on the basis of the constitution and laws of the country. व्यक्तियों का ऐसा निकाय जिसके पास देश के संविधान तथा कानून के आधार पर प्रमुख नीति बनाने, फैसले करने तथा उन्हें लागू करने का अधिकार होता है।

Options:
1) 1 – c, 2 – a, 3 – b

2) 1 – b, 2 – c, 3 – a

3) 1 – a, 2 – c, 3 – b

4) 1 – b, 2 – a, 3 – c
Correct Answer: 1 – c, 2 – a, 3 – b
Candidate Answer: [NOT ANSWERED]

QID : 258 - A _____ government rules within limits set by constitutional law and citizen right.

एक _____ सरकार संवैधानिक कानूनों तथा नागरिक अधिकारों द्वारा खींची निर्धारित सीमाओं के भीतर ही काम करती है।

Options:
1) Autocratic
निरंकुश
2) Democratic
लोकतांत्रिक
3) Monarchic
राजतंत्रवादी
4) Authoritarian
अधिकारवादी

Correct Answer: Democratic
लोकतांत्रिक

Candidate Answer: Democratic
लोकतांत्रिक

QID : 259 - What are the maximum number of seats fixed for Lok Sabha in India?

भारत मे लोक सभा के लिए अधिकतम कितनी सीटें निर्धारित है?

Options:
1) 545 seats
545 सीटें
2) 552 seats
552 सीटें
3) 560 seats
560 सीटें
4) 550 seats
550 सीटें

Correct Answer: 552 seats
552 सीटें

Candidate Answer: 552 seats
552 सीटें

QID : 260 - Which of the following article deals with the appointment of Prime Minster of India?

निम्नलिखित में से कौन सा अनुच्छेद भारत के प्रधानमंत्री की नियुक्ति से सम्बन्धित है?

Options:
1) Article 356
अनुच्छेद 356
2) Article 32
अनुच्छेद 32
3) Article 75
अनुच्छेद 75
4) Article 348
अनुच्छेद 348

Correct Answer: Article 75
अनुच्छेद 75

Candidate Answer: [NOT ANSWERED]

QID : 261 - Who among the following issues a notification for prorogation of legislative session?

निम्नलिखित में से कौन विधायकीय सत्र को स्थगित करने की अधिसूचना जारी करता है?

Options:
1) Speaker
सभापति
2) Chairman
अध्यक्ष
3) President
राष्ट्रपति
4) Prime Minister
प्रधानमंत्री

Correct Answer: President
राष्ट्रपति

Candidate Answer: [NOT ANSWERED]

QID : 262 - Which of the following fundamental right has been deleted from Indian Constitution?

निम्नलिखित में से कौन सा मौलिक अधिकार भारतीय संविधान से हटाया जा चुका है?

Options:
1) Right to freedom
स्वतंत्रता का अधिकार
2) Right to speech
भाषण की स्वतंत्रता का अधिकार
3) Right to property
संपत्ति का अधिकार
4) Right to equality
समानता का अधिकार

Correct Answer: Right to property
संपत्ति का अधिकार

Candidate Answer: Right to property
संपत्ति का अधिकार

QID : 263 - Which among the following writ is issued by a court to a public official asking him to perform his official duties?

निम्नलिखित में से कौन सी याचिका या परमादेश कोर्ट द्वारा किसी सरकारी अधिकारी को उसके आधिकारिक कार्य करने के लिए दी जाती है?

Options:
1) Prohibition
प्रतिषेध
2) Mandamus
परमादेश
3) Quo Warranto
अधिकार पृच्छा
4) Habeas Corpus
बन्दी प्रत्यक्षीकरण

Correct Answer: Mandamus
परमादेश

Candidate Answer: Mandamus
परमादेश

QID : 264 - In which century, Qutub Minar of Delhi was built?

किस शताब्दी में, दिल्ली का कुतुबमीनार बनाया गया था?

Options:
1) 12th Century
12 वीं शताब्दी

2) 13th Century
13वीं शताब्दी

3) 14th Century
14 वीं शताब्दी

4) 11th Century
11 वीं शताब्दी

Correct Answer: 12th Century
12 वीं शताब्दी

Candidate Answer: [NOT ANSWERED]

QID : 265 - Shatughai (Indus Valley Civilization site) is in which country?

शतुघई (सिंधु घाटी सभ्यता) किस देश में है?

Options:
1) India
भारत

2) Pakistan
पाकिस्तान

3) Afghanistan
अफ़ग़ानिस्तान

4) Tibet
तिब्बत

Correct Answer: Afghanistan
अफ़ग़ानिस्तान

Candidate Answer: [NOT ANSWERED]

QID : 266 - Who was the founder of Indian National Congress?

भारतीय राष्ट्रीय कांग्रेस के संस्थापक कौन थे?

Options:
1) Mahatma Gandhi
महात्मा गांधी

2) Dr. B. R. Ambedkar
डॉ. बी. आर. अम्बेडकर

3) A.O. Hume
ए. ओ. ह्यूम

4) W.C. Banerjee
डब्ल्यू. सी. बनर्जी

Correct Answer: A.O. Hume
ए. ओ. ह्यूम

Candidate Answer: A.O. Hume
ए. ओ. ह्यूम

QID : 267 - Who among of the following constructed the Panch Mahal at Fatehpur Sikri?

निम्नलिखित में से किसने फतेहपुर सीकरी के पंच महल का निर्माण करवाया था?

Options:
1) Akbar
अकबर

2) Jahangir
जंहागीर

3) Shahjahan
शाहजहाँ

4) Aurangzeb
औरंगजेब

Correct Answer: Akbar
अकबर

Candidate Answer: [NOT ANSWERED]

QID : 268 - Mohenjo-daro was locally named as _____.

मोहन जोदड़ो का स्थानीय नाम _____ था।

Options:
1) Mound of desert
रेगिस्तान का टीला
2) Mound of delta
नदीमुख-भूमि का टीला
3) Mound of dead
मृतकों का टीला
4) Mound of life
जीवन का टीला

Correct Answer: Mound of dead
मृतकों का टीला

Candidate Answer: [NOT ANSWERED]

QID : 269 - On which of the following date, winter solstice is observed in Southern Hemisphere?

निम्नलिखित में से किस तिथि पर दक्षिणी गोलार्द्ध में शीतकाल अयनांत को देखा जाता है?

Options:
1) 5th August
5 अगस्त
2) 10th August
10 अगस्त
3) 15th February
15 फरवरी
4) 21th June
21 जून

Correct Answer: 21th June
21 जून

Candidate Answer: [NOT ANSWERED]

QID : 270 - Which of the following pair is CORRECT?

I. Prime Meridian – Longitude
II. Tropic of Cancer – Latitude
III. Equator – Latitude

निम्नलिखित में से कौन सा युग्म सही है?

I. प्रधान मध्याह्न रेखा – रेखांश
II. कर्क रेखा – अक्षांश
III. भूमध्यरेखा – अक्षांश

Options:
1) I and II
I तथा II
2) I and III
I तथा III
3) II and III
II तथा III
4) All options are correct
सभी विकल्प सही हैं I

Correct Answer: All options are correct
सभी विकल्प सही हैं I

Candidate Answer: All options are correct
सभी विकल्प सही हैं I

QID : 271 - Stalagmite is a kind of special deposition that is caused by which of the following?

स्टलैग्माइट एक प्रकार का विशेष निक्षेप है जो निम्नलिखित में से किस के कारण होती है?

Options:
1) Glacier
हिमनद
2) Wind
वायु
3) Surface water
सतह का पानी
4) Underground water
भूमिगत पानी

Correct Answer: Underground water
भूमिगत पानी

Candidate Answer: [NOT ANSWERED]

QID : 272 - Which of the following water current is not a cold current?

निम्नलिखित में से कौन सी जलीय धारा एक शीतल धारा नहीं है?

Options:
1) Humbolt current
हम्बोल्ट धारा
2) Brazil current
ब्राजील धारा
3) Oyashio current
ओयाशियो धारा
4) Canary current
कनारी धारा

Correct Answer: Brazil current
ब्राजील धारा

Candidate Answer: [NOT ANSWERED]

QID : 273 - Which of the following clouds are responsible for rainfall?

निम्नलिखित में से कौन सा बादल वर्षा के लिए उत्तरदायी होता है?

Options:
1) Cumulonimbus
क्यूम्यलोनिम्बस
2) Cumulostratus
क्यूम्यलोस्ट्रैट्स
3) Cumulocirrus
क्यूम्यलोसीरस
4) Altocumulus
ऑल्टोक्यूम्यलस

Correct Answer: Cumulonimbus
क्यूम्यलोनिम्बस

Candidate Answer: [NOT ANSWERED]

QID : 274 - Which of the following cell organelle is also called as 'Suicidal Bag of Cell'?

निम्नलिखित में से किस कोशिका अंगक को 'कोशिका की आत्मघाती थैली' कहा जाता है?

Options:
1) Mitochondria
सूत्रकणिका
2) Nucleus
केन्द्रक
3) Nucleolus
केन्द्रिका
4) Lysosomes
लयनकाय

Correct Answer: Lysosomes
लयनकाय

Candidate Answer: [NOT ANSWERED]

QID : 275 - Where is Stapes bone found in human body?

रकाब (स्टेपीज़) हड्डी मानव शरीर में कहाँ पाई जाती है?

Options:
1) Fingers
अँगुलियाँ
2) Nose
नाक
3) Ears
कान
4) Thumb
अंगूठा

Correct Answer: Ears
कान

Candidate Answer: [NOT ANSWERED]

QID : 276 - Which of the following protein is found in nails?

निम्नलिखित में से कौन सा प्रोटीन नाखूनों में पाया जाता है?

Options:
1) Histone
हिस्टोन
2) Keratin
केरेटिन
3) Elastin
इलास्टिन
4) Actin
एक्टिन

Correct Answer: Keratin
केरेटिन

Candidate Answer: Keratin
केरेटिन

QID : 277 - Bamboo is a type of _____.

बांस एक तरह की _____ है।

Options:
1) Herb
जड़ी
2) Tree
वृक्ष
3) Shrub
झाड़ी
4) Grass
घास

Correct Answer: Grass
घास

Candidate Answer: Tree
वृक्ष

QID : 278 - Which among the following has open circulatory system?

I. Cockroach
II. Human
III. Prawn

निम्नलिखित में से किसमें वाहिकीय परिसंचरण प्रणाली होती है?

I. तिलचट्टा
II. मनुष्य
III. झींगा

Options:
1) I and II
I तथा II
2) I and III
I तथा III
3) II and III
II तथा III
4) Only III
केवल III

Correct Answer: I and III
I तथा III

Candidate Answer: I and III
I तथा III

QID : 279 - How many canine teeth are there in adult human?

एक व्यस्क मनुष्य में कितने श्वदन्त होते हैं?

Options:
1) 2

2) 8

3) 6

4) 4

Correct Answer: 4

Candidate Answer: 4

QID : 280 - Which of the following is CORRECT about Moon's gravitation?

निम्नलिखित मे से कौन सा चंद्रमा के गुरूत्वाकर्षण के बारे में सही है?

Options:
1) Moon's gravitation = 1/6th of Earth's gravitation
चंद्रमा का गुरूत्वाकर्षण = पृथ्वी के गुरूत्वाकर्षण का 1/6 वाँ
2) Moon's gravitation = 1/6th of Mars gravitation
चंद्रमा का गुरूत्वाकर्षण = मंगल के गुरूत्वाकर्षण का 1/6 वाँ
3) Moon's gravitation = 1/8th of Earth's gravitation
चंद्रमा का गुरूत्वाकर्षण = पृथ्वी के गुरूत्वाकर्षण का 1/8 वाँ
4) Moon's gravitation = 1/8th of Mars gravitation
चंद्रमा का गुरूत्वाकर्षण = मंगल के गुरूत्वाकर्षण का 1/8 वाँ

Correct Answer: Moon's gravitation = 1/6th of Earth's gravitation
चंद्रमा का गुरूत्वाकर्षण = पृथ्वी के गुरूत्वाकर्षण का 1/6 वाँ

Candidate Answer: Moon's gravitation = 1/6th of Earth's gravitation
चंद्रमा का गुरूत्वाकर्षण = पृथ्वी के गुरूत्वाकर्षण का 1/6 वाँ

QID : 281 - The force of attraction between an electron revolving around the nucleus and the nucleus is a _____ force?

नाभिक की परिक्रमा करने वाले एक इलेक्ट्रोन तथा नाभिक के बीच की आकर्षण शक्ति एक _____ शक्ति है।

Options:
1) Mechanical
यांत्रिक
2) Electric
विद्युतीय
3) Magnetic
चुम्बकीय
4) Gravitational
गुरूत्वाकर्षण

Correct Answer: Electric
विद्युतीय

Candidate Answer: [NOT ANSWERED]

QID : 282 - Which of the following elements has the highest electrical conductivity?

निम्नलिखित में से किस तत्व की विद्युत चालकता अधिकतम होती है?

Options:
1) Copper
ताँबा
2) Silver
चाँदी
3) Zinc
जस्ता
4) Lead
सीसा

Correct Answer: Silver
चाँदी

Candidate Answer: [NOT ANSWERED]

QID : 283 - In fluid mechanics, Mach number is 1, if the speed of an object is equal to the _____?

द्रव यांत्रिकी में, मैक संख्या 1 होगी यदि वस्तु की गति _____ के बराबर हो?

Options:
1) Speed of light
प्रकाश की गति
2) Rotational speed of sun
सूर्य की गति का घूर्णन
3) Speed of sound
ध्वनि की गति
4) Speed of revolution of earth around the sun
पृथ्वी की सूर्य की परिभ्रमण की गति

Correct Answer: Speed of sound
ध्वनि की गति

Candidate Answer: Speed of sound
ध्वनि की गति

QID : 284 - Router is used in which of the following layer?

राउटर निम्नलिखित में से किस लेयर में प्रयुक्त की जाती है?

Options:
1) Transport layer
ट्रांसपोर्ट लेयर
2) Network layer
नेटवर्क लेयर
3) Physical layer
फिसीकल लेयर
4) Application layer
एप्लिकेशन लेयर

Correct Answer: Network layer
नेटवर्क लेयर

Candidate Answer: Network layer
नेटवर्क लेयर

QID : 285 - Which of the following language is used by computer to process data?

निम्नलिखित में से किस भाषा का प्रयोग कम्प्यूटर द्वारा डाटा संसाधित करने के लिए किया जाता है?

testbook

Options:
1) Octanary
अष्टआधारी
2) Binary
द्विआधारी
3) Hexanary
षट्आधारी
4) Tertianary
त्रिआधारी

Correct Answer: Binary
द्विआधारी

Candidate Answer: Binary
द्विआधारी

QID : 286 - What is the chemical name of vinegar?

सिरका (विनेगर) का रासायनिक नाम क्या है?

Options:
1) Acetic Acid
एसिटिक अम्ल
2) Citric Acid
सिट्रिक अम्ल
3) Lactic Acid
लैक्टिक अम्ल
4) Formic Acid
फॉर्मिक अम्ल

Correct Answer: Acetic Acid
एसिटिक अम्ल

Candidate Answer: Acetic Acid
एसिटिक अम्ल

QID : 287 - What is the common name of Calcium Hypochlorite?

कैलशियम हाइपोक्लोराईट का समान्य नाम क्या है?

Options:
1) Water
जल
2) Bleaching powder
ब्लीचिंग पॉउडर
3) Baking soda
बेकिंग सोडा
4) Baking powder
बेकिंग पॉउडर

Correct Answer: Bleaching powder
ब्लीचिंग पॉउडर

Candidate Answer: [NOT ANSWERED]

QID : 288 - Which of the following has least melting point?

निम्नलिखित में से सबसे कम गलनांक किसका है?

Options:
1) Carbon
कार्बन
2) Silver
चाँदी
3) Mercury
पारा
4) Gold
सोना

Correct Answer: Mercury
पारा

Candidate Answer: Mercury
पारा

QID : 289 - 'Rn' is chemical symbol of which element?

'Rn' किस तत्व का रासायनिक चिह्न है?

Options:
1) Radium
रेडियम
2) Radon
रेडॉन
3) Rhenium
रीनीअम
4) Ruthenium
रूथीनीयम

Correct Answer: Radon
रेडॉन

Candidate Answer: [NOT ANSWERED]

QID : 290 - Jhum cultivation refers to _____.

झूम कृषि _____ से संबंधित है।

Options:
1) Terrace farming
छत खेती
2) Step farming
सीढ़ीनुमा खेती
3) Shifting agriculture
स्थानांतरण कृषि
4) Jamun cultivation
जामुन की खेती

Correct Answer: Shifting agriculture
स्थानांतरण कृषि

Candidate Answer: [NOT ANSWERED]

QID : 291 - Which of the following ecosystem has highest bio-mass?

निम्नलिखित में से किस परिस्थितिक तंत्र में सबसे अधिक बायोमास पाया जाता है?

Options:
1) Desert Ecosystem
मरूस्थल पारिस्थितिकी
2) Fresh water Ecosystem
मीठा पानी पारिस्थितिकी
3) Tundra Ecosystem
टुंड्रा पारिस्थितिकी
4) Forest Ecosystem
वन पारिस्थितिकी

Correct Answer: Forest Ecosystem
वन पारिस्थितिकी

Candidate Answer: [NOT ANSWERED]

QID : 292 - What was the main aim of Ramsar Convention?

रामसर सम्मेलन का मुख्य उद्देश्य क्या था?

Options:
1) Conservation of wetlands
आर्द्रभूमि का संरक्षण
2) Bio-diversity Conservation
जैव विविधता का संरक्षण
3) Global Warming
ग्लोबल वॉर्मिंग
4) Climate Change
जलवायु परिवर्तन

Correct Answer: Conservation of wetlands
आर्द्रभूमि का संरक्षण

Candidate Answer: [NOT ANSWERED]

QID : 293 - Under UDAN scheme five operators will operate on 128 routes. Which among the following operator is not one of them?

उड़ान योजना के अंतर्गत पाँच संचालक 128 मार्गों पर संचालन करेंगे। निम्नलिखित में से कौन सा संचालक उनमें से एक नहीं है?

Options:
1) Air Deccan
एयर डेक्कन
2) Air Odisha
एयर उड़िसा
3) Turbo Megha
टरबो मेघा
4) Indigo
इंडिगो

Correct Answer: Indigo
इंडिगो

Candidate Answer: [NOT ANSWERED]

QID : 294 - Who discovered Law of Conservation of Electric Charge?

विद्युत आवेश के संरक्षण का नियम का खोज किसने किया?

Options:
1) Michael Faraday
माइकल फैराडे
2) Guglielmo Marconi
गुल्येल्मो मार्कोनी
3) Benjamin Franklin
बेंजामिन फ्रैंकलिन
4) Isaac Newton
आइज़क न्यूटन

Correct Answer: Benjamin Franklin
बेंजामिन फ्रैंकलिन

Candidate Answer: Michael Faraday
माइकल फैराडे

QID : 295 - Shiva Thapa is related to which sports?

शिव थापा किस खेल से संबंधित है?

Options:
1) Football
फुटबॉल
2) Boxing
मुक्केबाजी
3) Gymnastic
जिमनास्टिक
4) Swimming
तैराकी

Correct Answer: Boxing
मुक्केबाजी

Candidate Answer: [NOT ANSWERED]

QID : 296 -

Match the following.

निम्नलिखित का मिलान कीजिए।

	Temple / मंदिर		State / राज्य
1.	Somnath Temple सोमनाथ मन्दिर	a.	Assam असम
2.	Kamakhya Temple कामाख्या मंदिर	b.	Tamil Nadu तमिलनाडु
3.	Ramnathaswamy Temple रामनाथ स्वामी मंदिर	c.	Gujarat गुजरात
4.	Mahabodhi Temple महाबोधि मंदिर	d.	Bihar बिहार

Options:
1) 1-b, 2-a, 3-d, 4-c

2) 1-c, 2-b, 3-a, 4-d

3) 1-c, 2-a, 3-b, 4-d

4) 1-b, 2-c, 3-a, 4-d
Correct Answer: 1-c, 2-a, 3-b, 4-d
Candidate Answer: 1-c, 2-a, 3-b, 4-d

QID : 297 - Who has won 2017 Pulitzer Prize for 'Underground Railroad'?

'अंडरग्राउंड रेलरोड' के लिए 2017 का पुलित्जर पुरस्कार किसने जीता है?

Options:
1) Lynn Nottage
लिन नोटाज
2) Colson Whitehead
कोलसन व्हाइटहेड
3) Tyehimba Jess
तायोहिम्बा जेस
4) Du Yun
डू यून

Correct Answer: Colson Whitehead
कोलसन व्हाइटहेड

Candidate Answer: [NOT ANSWERED]

QID : 298 - Who has authored the book 'The Unseen Indira Gandhi'?

'दि अनसीन इंदिरा गांधी' पुस्तक किसने लिखी है?

Options:
1) Jayram Naresh
जयराम नरेश
2) Dr. K. P. Mathur
डॉ. के. पी. माथुर
3) Dr. Anna Suvorova
डॉ. ऐना सुवोरोवा
4) Santosh Singh
संतोष सिंह

Correct Answer: Dr. K. P. Mathur
डॉ. के. पी. माथुर

Candidate Answer: [NOT ANSWERED]

QID : 299 - How many agreements were signed between India and Portugal on 7 January 2017?

7 जनवरी 2017 को भारत तथा पुर्तगाल के बीच कितने समझौतों पर हस्ताक्षर किया गये थे?

Options:
1) 3

2) 4

3) 5

4) 6

Correct Answer: 6
Candidate Answer: [NOT ANSWERED]

QID : 300 - India shares its least International boundary with which country?

भारत अपनी अंतर्राष्ट्रीय सीमा सबसे कम किस देश से साझा करता है?

Options:
1) Pakistan
पाकिस्तान
2) China
चीन
3) Afghanistan
अफ़ग़ानिस्तान
4) Nepal
नेपाल

Correct Answer: Afghanistan
अफ़ग़ानिस्तान

Candidate Answer: Afghanistan
अफ़ग़ानिस्तान

QID : 301 - If N = (√8 + √6)/(√8 - √6), then what is the value of N - (1/N)?

यदि N = (√8 + √6)/(√8 - √6) है, तो N - (1/N) का मान क्या होगा?

Options:
1) 8√3
2) 14
3) 7
4) 0

Correct Answer: 8√3
Candidate Answer: [NOT ANSWERED]

QID : 302 -

Which one among $\sqrt[3]{6}, \sqrt[2]{5}$ and $\sqrt[6]{12}$ is the largest?

$\sqrt[3]{6}, \sqrt[2]{5}$ तथा $\sqrt[6]{12}$ में से सबसे बड़ा कौन है?

Options:
1)
$\sqrt[3]{6}$

2)
$\sqrt[2]{5}$

3)
$\sqrt[6]{12}$

4) All are equal
सभी बराबर हैं

Correct Answer:
$\sqrt[2]{5}$

Candidate Answer:
$\sqrt[2]{5}$

QID : 303 - What is the value of positive square root of 14 + 6√5?

14 + 6√5 का धनात्मक वर्गमूल का मान क्या है?

Options:
1) 3 + √5

2) 3 - √5

3) 5 + √3

4) 5 - √3
Correct Answer: 3 + √5
Candidate Answer: 3 + √5

QID : 304 -

What is the value of $\frac{(0.7)^3+(0.3)^3}{(0.7)^2-0.7\times0.3+(0.3)^2}$?

$\frac{(0.7)^3+(0.3)^3}{(0.7)^2-0.7\times0.3+(0.3)^2}$ का मान क्या है?

Options:
1) 1.2

2) 0.8

3) 1

4) 1.4
Correct Answer: 1
Candidate Answer: 1

QID : 305 - A boy added all natural numbers from 1 to 10, however he added one number twice due to which the sum becomes 58. What is the number which he added twice?

एक लड़का 1 से 10 तक की सभी प्राकृतिक संख्याओं को जोड़ता है लेकिन वह एक संख्या को दो बार जोड़ देता है जिसके कारण योग 58 हो जाता है। वह कौन सी संख्या है जिसको उसने दो बार जोड़ा है?

Options:
1) 3
2) 4
3) 7
4) 8
Correct Answer: 3
Candidate Answer: 3

QID : 306 - Ram is five times as efficient as Rohit. Ram can complete a work in 60 days less than Rohit. If both of them work together then in how many days the work would be completed ?

राम की क्षमता रोहित से पाँच गुनी है। राम एक कार्य को करने में रोहित से 60 दिन कम लेता है। यदि दोनों मिलकर उस कार्य को करते हैं, तो वह कार्य कितने दिन में पूरा होगा?

Options:
1) 10
2) 12.5
3) 15
4) 20

Correct Answer: 12.5

Candidate Answer: 12.5

QID : 307 - A and B together can complete a work in 20 days. They started together but after 4 days A left the work. The remaining work was completed by B alone in 24 more days. In how many days can A complete the entire work alone?

A तथा B एक कार्य को मिलकर 20 दिन में पूरा कर सकते हैं। वे एक साथ कार्य करना आरंभ करते हैं परंतु 4 दिनों के बाद A कार्य छोड़ देता है। शेष कार्य B अकेला 24 अतिरिक्त दिनों में पूरा करता है। A सम्पूर्ण कार्य को अकेला कितने दिनों में पूरा कर सकता है?

Options:
1) 75

2) 25

3) 45

4) 60

Correct Answer: 60

Candidate Answer: 60

QID : 308 - What will be the net discount (in percentage) after two successive discounts of 20% and 10%?

20% तथा 10% की दो क्रमिक छूट के बाद निवल (नेट) छूट (प्रतिशत में) क्या होगी?

Options:
1) 28
2) 30
3) 32
4) 42

Correct Answer: 28

Candidate Answer: 28

QID : 309 - An article is sold for Rs 4080 after a discount of 15%. What is the marked price (in Rs) of the article?

15% की छूट के बाद एक वस्तु को 4080 रु. में बेचा जाता है। वस्तु का अंकित मूल्य (रु. में) क्या है?

Options:
1) 4600

2) 4800

3) 4950

4) 5150

Correct Answer: 4800

Candidate Answer: 5150

QID : 310 - A, B and C are partners and invest in a business. A invests 1/5th of total and B invests 1/4th of the total. What is the ratio of profit of A, B and C respectively?

A, B तथा C साझेदार हैं तथा एक व्यापार में निवेश करते हैं। A कुल निवेश का 1/5 भाग तथा B कुल निवेश का 1/4 भाग निवेश करता है। क्रमशः A, B तथा C के लाभ का अनुपात क्या होगा?

Options:
1) 5 : 4 : 9
2) 5 : 4 : 1
3) 4 : 5 : 1
4) 4 : 5 : 11

Correct Answer: 4 : 5 : 11

Candidate Answer: [NOT ANSWERED]

QID : 311 - Three bottles of equal capacity contain mixture of milk and water in ratio 2 : 3, 3 : 5 and 4 : 5 respectively. These three bottles are emptied into a large bottle. What is the ratio of milk and water respectively in the large bottle?

तीन समान क्षमता की बोतलों में दूध तथा पानी के मिश्रण का अनुपात क्रमशः 2 : 3, 3 : 5 तथा 4 : 5 है। इन तीन बोतलों को एक बड़ी बोतल में खाली कर दिया जाता है। बड़ी बोतल में क्रमशः दूध तथा पानी का अनुपात क्या है?

Options:
1) 439 : 1080

2) 439 : 641

3) 439 : 360

4) 439 : 79

Correct Answer: 439 : 641

Candidate Answer: 439 : 641

QID : 312 - What is the average of first 17 odd numbers?

प्रथम 17 विषम संख्याओं का औसत क्या है?

Options:
1) 16

2) 17

3) 18

4) 19
Correct Answer: 17
Candidate Answer: [NOT ANSWERED]

QID : 313 - The average of 4 consecutive even numbers is 51. What is the third number?

4 क्रमागत सम संख्याओं का औसत 51 है। तो तीसरी संख्या क्या है?

Options:
1) 46

2) 52

3) 54

4) 56
Correct Answer: 52
Candidate Answer: 52

QID : 314 - Rohit buys an old bat for Rs 1230 and spends Rs 180 on its repairs. If he sells it for Rs 1128, then what is his loss percentage?

रोहित एक पुराना बल्ला 1230 रू. में खरीदता है तथा 180 रू. उसकी मरम्मत पर खर्चता करता है। यदि वह बल्ले को 1128 रू. में बेचता है, तो उसका हानि प्रतिशत क्या है?

Options:
1) 12.5

2) 15

3) 20

4) 25
Correct Answer: 20
Candidate Answer: 20

QID : 315 - A trader sells two articles for Rs 1875 each. If he gains 25% on one and losses 25% on other, then what is the value (in Rs) of the loss?

एक व्यापारी दो वस्तुओं को 1875 रु प्रति वस्तु के दाम पर बेचता है। यदि उसे एक वस्तु पर 25% का लाभ तथा दूसरी वस्तु पर 25% की हानि होती है, तो हानि का मान (रु में) क्या होगा?

Options:
1) 150
2) 250
3) 400
4) 500
Correct Answer: 250
Candidate Answer: [NOT ANSWERED]

QID : 316 - If the price of milk increases from Rs 60/kg to Rs 70/kg, then by what percentage a person should decrease the consumption of milk so that expenditure remains same?

यदि दूध का मूल्य 60 रू. प्रति किग्रा. से बढ़कर 70 रू. प्रति किग्रा. हो जाता है, तो एक व्यक्ति को दूध की खपत कितने प्रतिशत से कम कर देनी चाहिए, ताकि खर्चा समान रहे?

Options:
1) 16.66

2) 14.28

3) 12.33

4) 17.33
Correct Answer: 14.28
Candidate Answer: [NOT ANSWERED]

QID : 317 - If length of a rectangle is increased by 20% and breadth is increased by 30%, then what will be the percentage increase in the area of rectangle?

यदि एक आयत की लम्बाई में 20% की वृद्धि तथा चौड़ाई में 30% की वृद्धि की जाती है, तो आयत के क्षेत्रफल में कितने प्रतिशत की वृद्धि होगी?

Options:
1) 50

2) 46

3) 56

4) 62
Correct Answer: 56
Candidate Answer: 56

QID : 318 - Two cars are travelling towards each other with speeds of 45 km/hr and 63 km/hr respectively. What is the distance (in kilometres) between the two cars ten second before they collide?

दो गाड़ियाँ एक दूसरे की तरफ क्रमशः 45 कि.मी. प्रति घंटा तथा 63 कि.मी. प्रति घंटा की गति से चल रही है। टकराने से दस सेकंड पहले उनके बीच कितनी दूरी (किलोमीटर में) होगी?

Options:
1) 0.5
2) 0.2
3) 0.3
4) 0.45
Correct Answer: 0.3
Candidate Answer: [NOT ANSWERED]

QID : 319 - 29 boys are standing in a line such that distance between any two consecutive boys is same. A teacher takes 7 seconds to reach from first boy to 15th boy. How much more time (in seconds) will he take to reach the 22nd boy?

29 लड़के एक सीधी पंक्ति में इस प्रकार खड़े हैं कि किसी भी दो क्रमागत लड़को के बीच की दूरी एक समान है। एक शिक्षक पहले लड़के से 15 वें लड़के तक पहुँचने में 7 सेकंड लेता है। 22 वें लड़के तक पहुँचने में वह कितना समय (सेकण्ड में) और लेगा?

Options:
1) 2.5

2) 3

3) 3.5

4) 4
Correct Answer: 3.5
Candidate Answer: 2.5

QID : 320 - If a certain sum becomes 2 times in 5 years at compound interest, then in how many years, it will become 8 times?

यदि कोई धनराशि चक्रवृद्धि ब्याज पर 5 वर्षों में 2 गुना हो जाती है, तो कितने वर्षों में वह 8 गुना हो जाएगी?

Options:
1) 10

2) 20

3) 15

4) 30
Correct Answer: 15
Candidate Answer: 15

QID : 321 - A certain sum becomes Rs 840 in 3 years and Rs 1200 in 7 years at simple interest. What is the value (in Rs.) of principal?

कोई धनराशि साधारण ब्याज पर 3 वर्षों में 840 रु. तथा 7 वर्षों में 1200 रु. हो जाती है। मूलधन का मान (रू में) क्या है?

Options:
1) 520
2) 570
3) 620
4) 670
Correct Answer: 570
Candidate Answer: 670

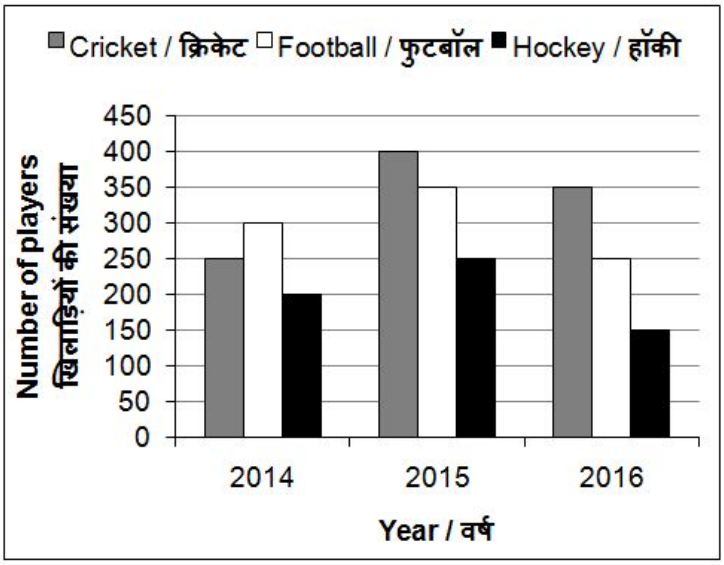

QID : 322 -

The bar graph given below represents the number of players of a college taking part in three games for 3 years.

नीचे एक दण्ड चित्र में 3 वर्षों के लिए एक कॉलेज में तीन खेलों में भाग लेने वाले खिलाड़ियों की संख्या को दर्शाया गया है।

What is the total number of players playing all three games in 2015?

वर्ष 2015 में तीनों खेल खेलने वाले खिलाड़ियों की कुल संख्या क्या है?

Options:

1) 950

2) 900

3) 1000

4) 1050

Correct Answer: 1000

Candidate Answer: 1000

QID : 323 -

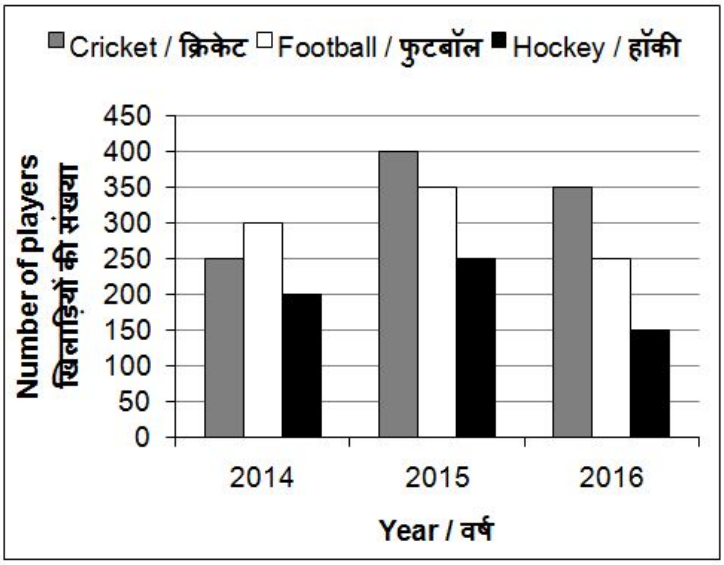

The bar graph given below represents the number of players of a college taking part in three games for 3 years.

नीचे एक दण्ड चित्र में 3 वर्षों के लिए एक कॉलेज में तीन खेलों में भाग लेने वाले खिलाड़ियों की संख्या को दर्शाया गया है।

Number of players playing football in 2016 is how much percent less than the players playing football in 2014?

वर्ष 2016 में फुटबॉल खेलने वाले खिलाड़ियों की संख्या वर्ष 2014 में फुटबॉल खेलने वाले खिलाड़ियों से कितना प्रतिशत कम है?

Options:

1) 14.28

2) 16.66

3) 33.33

4) 8.33

Correct Answer: 16.66

Candidate Answer: 16.66

testbook

QID : 324 -

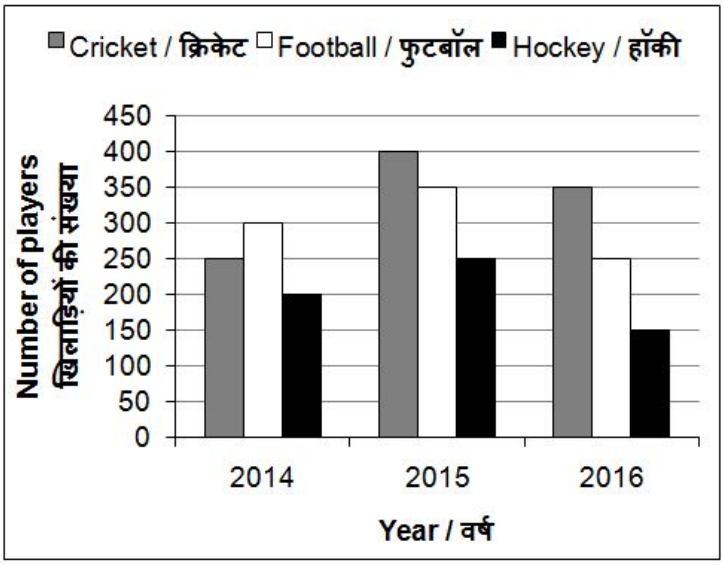

The bar graph given below represents the number of players of a college taking part in three games for 3 years.

नीचे एक दण्ड चित्र में 3 वर्षों के लिए एक कॉलेज में तीन खेलों में भाग लेने वाले खिलाड़ियों की संख्या को दर्शाया गया है।

Number of players playing hockey in 2015 is what percent of total players playing all the three games in 2015?

वर्ष 2015 में हॉकी खेलने वाले खिलाड़ियों की संख्या वर्ष 2015 में सभी तीनों खेल खेलने वाले खिलाड़ियों की संख्या का कितना प्रतिशत है?

Options:

1) 25

2) 33.33

3) 22

4) 28

Correct Answer: 25

Candidate Answer: 25

testbook

QID : 325 -

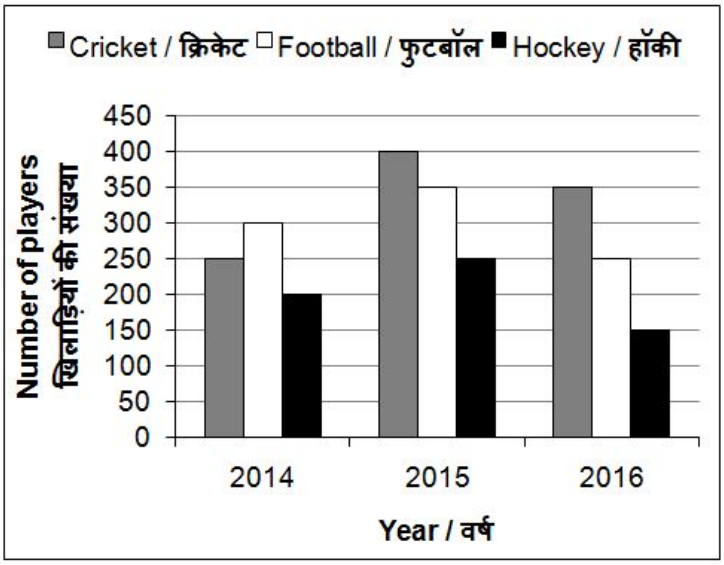

The bar graph given below represents the number of players of a college taking part in three games for 3 years.

नीचे एक दण्ड चित्र में 3 वर्षों के लिए एक कॉलेज में तीन खेलों में भाग लेने वाले खिलाड़ियों की संख्या को दर्शाया गया है।

Total number of players in 2015 is what percent of total number of players in 2016?

वर्ष 2015 के सभी खिलाड़ियों की संख्या वर्ष 2016 के सभी खिलाड़ियों की संख्या का कितना प्रतिशत है?

Options:
1) 75

2) 112.5

3) 141.11

4) 133.33
Correct Answer: 133.33
Candidate Answer: [NOT ANSWERED]

QID : 326 - If diagonals of a rhombus are 36 cm and 48 cm, then what is the perimeter (in cm) of the rhombus?

यदि किसी समचतुर्भुज के विकर्ण 36 से.मी. तथा 48 से.मी. है, तो उस समचतुर्भुज का परिमाप (से.मी. में) क्या है?

Options:
1) 30

2) 60

3) 120

4) 240
Correct Answer: 120
Candidate Answer: [NOT ANSWERED]

QID : 327 - Three spherical balls of radius 3 cm, 2 cm and 1 cm are melted to form a new spherical ball. In this process there is a loss of 25% of the material. What is the radius (in cm) of the new ball?

तीन गोले जिनकी त्रिज्याएँ 3 से.मी., 2 से.मी. तथा 1 से.मी. है, को पिघलाकर एक नया गोला बनाया जाता है। इस प्रक्रिया में 25% पदार्थ का नुकसान हो जाता है। नए गोले की त्रिज्या (से.मी. में) क्या है?

Options:
1) 5

2) 3

3) 6

4) 8
Correct Answer: 3
Candidate Answer: 3

QID : 328 - The perimeter of base of a right circular cone is 88 cm. If the height of the cone is 48 cm, then what is the curved surface area (in cm^2) of the cone?

एक लम्ब वृत्तीय शंकु के आधार का परिमाप 88 से.मी. है। यदि शंकु की ऊँचाई 48 से.मी. है, तो इसका वक्र पृष्ठीय क्षेत्रफल (से.मी.^{2} में) क्या है?

Options:
1) 550

2) 1100

3) 2200

4) 2700
Correct Answer: 2200
Candidate Answer: [NOT ANSWERED]

QID : 329 - The radius of a wheel is 14 cm. What is the distance (in cm) travelled by the wheel in 15 revolutions?

एक पहिये का त्रिज्या 14 से.मी. है। 15 चक्करों में पहिया कितनी दूरी (से.मी. में) तय करेगा?

Options:
1) 440

2) 660

3) 1320

4) 1980
Correct Answer: 1320
Candidate Answer: 1320

QID : 330 - A cuboid of sides 9 cm, 27 cm and 24 cm is melted to form a cube. What is the ratio between the total surface area of the cuboid and that of the cube?

एक घनाभ जिसकी भुजाएँ 9 से.मी., 27 से.मी. तथा 24 से.मी. है, को पिघलाकर एक घन बनाया जाता है। घनाभ और घन के कुल पृष्ठीय क्षेत्रफल का क्या अनुपात है?

Options:
1) 41 : 35
2) 41 : 36
3) 47 : 38
4) 49 : 36
Correct Answer: 41 : 36
Candidate Answer: [NOT ANSWERED]

QID : 331 - If (1/x) + (1/y) + (1/z) = 0 and x + y + z = 7, then what is the value of $x^3 + y^3 + z^3 - 3xyz$?

यदि (1/x) + (1/y) + (1/z) = 0 तथा x + y + z = 7 है, तो $x^3 + y^3 + z^3 - 3xyz$ का मान क्या होगा?

Options:
1) 49
2) 343
3) 1029
4) 2401
Correct Answer: 343
Candidate Answer: 343

QID : 332 - If x + (1/x) = 5, then what is the value of $x^6 + (1/x^6)$?

यदि x + (1/x) = 5 है, तो $x^6 + (1/x^6)$ का मान क्या होगा?

Options:
1) 623
2) 627
3) 12098
4) 12102
Correct Answer: 12098
Candidate Answer: [NOT ANSWERED]

QID : 333 -

If $x^2 + \frac{1}{x^2} = \frac{7}{4}$ for $x > 0$ then what is the value of $x^4 + \frac{1}{x^4}$?

यदि $x > 0$ के लिए $x^2 + \frac{1}{x^2} = \frac{7}{4}$ हो, तो $x^4 + \frac{1}{x^4}$ का मान क्या है?

Options:
1) 1

2) 17/16

3) 15/16

4) 51/16
Correct Answer: 17/16
Candidate Answer: 17/16

QID : 334 -

If $x+\frac{1}{x}=-2$, then what is the value of $1 + x^3 + x^6$?

यदि $x+\frac{1}{x}=-2$ हो, तो $1 + x^3 + x^6$ का मान क्या है?

Options:
1) 0
2) 1
3) 2
4) -1
Correct Answer: 1
Candidate Answer: 1

QID : 335 -

What is the simplified value of

$$\left(x+\frac{1}{x}\right)\left(x^2+\frac{1}{x^2}\right)\left(x^4+\frac{1}{x^4}\right)\left(x^8+\frac{1}{x^8}\right)\left(x^{16}+\frac{1}{x^{16}}\right)?$$

$$\left(x+\frac{1}{x}\right)\left(x^2+\frac{1}{x^2}\right)\left(x^4+\frac{1}{x^4}\right)\left(x^8+\frac{1}{x^8}\right)\left(x^{16}+\frac{1}{x^{16}}\right)$$

का सरलीकृत मान क्या है?

Options:
1)

$$\frac{\left(x^{64}-\frac{1}{x^{64}}\right)}{\left(x-\frac{1}{x}\right)}$$

2)

$$\frac{\left(x^{8}-\frac{1}{x^{8}}\right)}{\left(x-\frac{1}{x}\right)}$$

3)

$$\frac{\left(x^{16}-\frac{1}{x^{16}}\right)}{\left(x-\frac{1}{x}\right)}$$

4)

$$\frac{\left(x^{32}-\frac{1}{x^{32}}\right)}{\left(x-\frac{1}{x}\right)}$$

Correct Answer:

$$\frac{\left(x^{32}-\frac{1}{x^{32}}\right)}{\left(x-\frac{1}{x}\right)}$$

Candidate Answer: [NOT ANSWERED]

QID : 336 - In ΔABC, ∠A : ∠B : ∠C = 5 : 4 : 1. What is the value (in degrees) of ∠B + ∠C?

ΔABC में, ∠A : ∠B : ∠C = 5 : 4 : 1 है। ∠B + ∠C का मान (डिग्री में) क्या है?

Options:
1) 50
2) 70
3) 90
4) 100

Correct Answer: 90

Candidate Answer: 90

QID : 337 - If O is the circum-center in ΔPQR and ∠QOR = 40°, then what is the value (in degrees) of ∠QPR?

यदि ΔPQR का परिकेंद्र O है तथा ∠QOR = 40° है, तो ∠QPR का मान (डिग्री में) क्या है?

Options:
1) 40
2) 60
3) 80
4) 20

Correct Answer: 20

Candidate Answer: 20

QID : 338 - In ΔDEF, ∠EFD = 90°, DF = 7 cm and EF = 24. What is the radius (in cm) of the circum-circle of ΔDEF?

यदि ΔDEF में, ∠EFD = 90°, DF = 7 से.मी. तथा EF = 24 से.मी. है। ΔDEF के परिवृत्त की त्रिज्या (से.मी. में) क्या है?

Options:
1) 26

2) 12.5

3) 13

4) 25

Correct Answer: 12.5

Candidate Answer: 12.5

QID : 339 - In ΔPQR, PQ = PR and the value of ∠QPR is equal to half of external angle at R. What is the value (in degrees) of ∠QPR?

ΔPQR में, PQ = PR है तथा ∠QPR का मान R के बाह्य कोण का आधा है। ∠QPR का मान (डिग्री में) क्या है?

Options:
1) 30

2) 45

3) 60

4) 75

Correct Answer: 60

Candidate Answer: 60

testbook

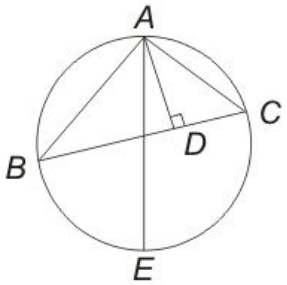

QID : 340 -

In the given figure, ABC is a triangle in which, AB = 12 cm, AC = 6 cm and altitude AD = 4 cm. If AE is the diameter of the circum-circle, then what is the length (in cm) of circum-radius?

दी गई आकृति में, ABC एक त्रिभुज है जिसमें AB = 12 से.मी., AC = 6 से.मी. तथा शीर्षलम्ब AD = 4 से.मी. है। यदि AE बाह्य वृत्त का व्यास है, तो बाह्य त्रिज्या की लम्बाई (से.मी. में) क्या होगी?

Options:

1) 6

2) 8

3) 9

4) 10

Correct Answer: 9

Candidate Answer: [NOT ANSWERED]

QID : 341 -

If $\text{cosec}^2\,\theta = \frac{25}{16}$ and θ is acute, then what is the value of $\left(\sqrt{\cot\theta + \tan\theta}\right)$?

यदि $\text{cosec}^2\,\theta = \frac{25}{16}$ तथा θ न्यूनकोण है, तो $\left(\sqrt{\cot\theta + \tan\theta}\right)$ का मान क्या है?

Options:

1) $\frac{\sqrt{3}}{2}$

2) $\frac{5}{2\sqrt{3}}$

3) $\frac{12}{\sqrt{3}}$

4) $\frac{2\sqrt{3}}{3}$

Correct Answer:

$$\frac{5}{2\sqrt{3}}$$

Candidate Answer:

$$\frac{5}{2\sqrt{3}}$$

QID : 342 -

If $(\text{cosec}^2\theta - 1) = \frac{144}{25}$ and θ is acute, then what is the value of $\left(\sqrt{\cot\theta + \tan\theta}\right)$?

यदि $(\text{cosec}^2\theta - 1) = \frac{144}{25}$ तथा θ न्यूनकोण है, तो $\left(\sqrt{\cot\theta + \tan\theta}\right)$ का मान क्या है?

Options:

1) 13/5

2) 60/13

3)

$$\frac{2\sqrt{15}}{13}$$

4)

$$\frac{13}{2\sqrt{15}}$$

Correct Answer:

$$\frac{13}{2\sqrt{15}}$$

Candidate Answer:

$$\frac{13}{2\sqrt{15}}$$

QID : 343 -

If $\tan\theta = \sqrt{\frac{1}{13}}$ and θ is acute, then what is the value of $\frac{\text{cosec}^2\theta - \sec^2\theta}{\text{cosec}^2\theta + \sec^2\theta}$?

यदि $\tan\theta = \sqrt{\frac{1}{13}}$ तथा θ न्यूनकोण है, तो $\frac{\text{cosec}^2\theta - \sec^2\theta}{\text{cosec}^2\theta + \sec^2\theta}$ का मान क्या है?

Options:

1) 2/3

2) 3/4

3) 5/6

4) 6/7

Correct Answer: 6/7

Candidate Answer: [NOT ANSWERED]

QID : 344 -

If $\frac{\sin^2\theta}{1+\cos^2\theta}+\frac{\sin^2\theta}{1-\cos^2\theta}=\frac{8}{5}$ and θ is acute, then what is the value (in degrees) of θ?

यदि $\frac{\sin^2\theta}{1+\cos^2\theta}+\frac{\sin^2\theta}{1-\cos^2\theta}=\frac{8}{5}$ तथा θ न्यूनकोण है, तो θ का मान (डिग्री में) क्या है?

Options:
1) 0

2) 30

3) 45

4) 60
Correct Answer: 60
Candidate Answer: 60

QID : 345 - If $\sec^2\theta - \sec\theta = 1$, then what is the value of $(\tan^{12}\theta - 3\tan^{10}\theta + 3\tan^8\theta - \tan^6\theta)$?

यदि $\sec^2\theta - \sec\theta = 1$ है, तो $(\tan^{12}\theta - 3\tan^{10}\theta + 3\tan^8\theta - \tan^6\theta)$ का मान क्या है?

Options:
1) -1

2) 0

3) 1

4) 2
Correct Answer: 1
Candidate Answer: [NOT ANSWERED]

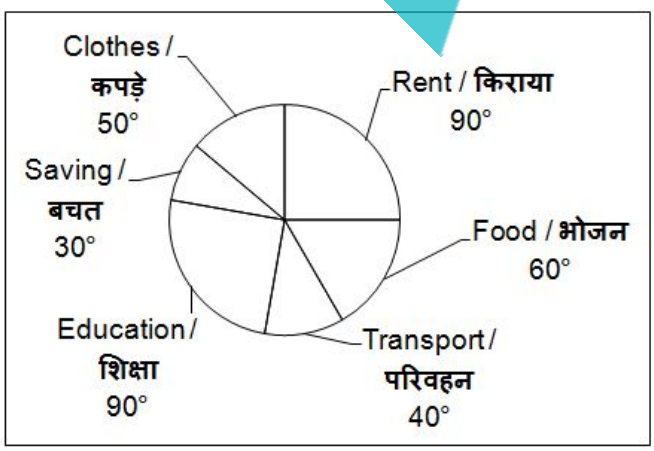

QID : 346 -

The following pie chart shows the distribution of expenses (in degrees) of a family during 2016. Total income of the family in 2016 = Rs 1080000

नीचे दिए गए वृत्त चित्र में वर्ष 2016 के दौरान एक परिवार के व्यय के वितरण (डिग्री में) को दर्शाया गया है। वर्ष 2016 में परिवार की कुल आय = 1080000 रु.

How much they spend (in Rs) on clothes?

उन्होंने कपड़ों पर कितना खर्च (रु. में) किया?

Options:
1) 150000

2) 180000

3) 200000

4) 240000
Correct Answer: 150000
Candidate Answer: 150000

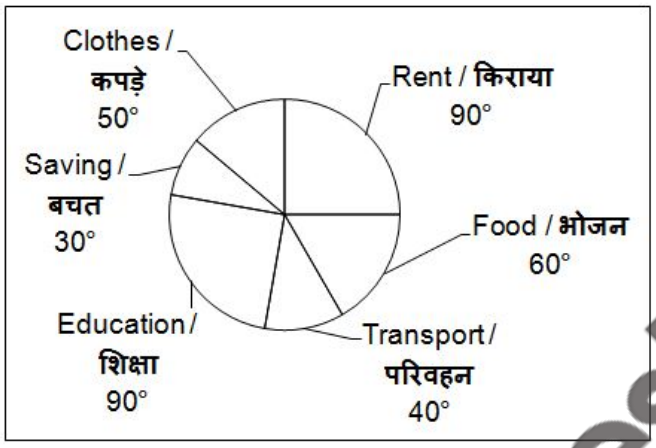

QID : 347 -

The following pie chart shows the distribution of expenses (in degrees) of a family during 2016. Total income of the family in 2016 = Rs 1080000

नीचे दिए गए वृत्त चित्र में वर्ष 2016 के दौरान एक परिवार के व्यय के वितरण (डिग्री में) को दर्शाया गया है। वर्ष 2016 में परिवार की कुल आय = 1080000 रु.

Their expenditure on rent is what percentage of their expenditure on Education?

किराये पर उनका व्यय, शिक्षा पर उनके व्यय का कितने प्रतिशत है?

Options:
1) 33.33

2) 50

3) 100

4) 90
Correct Answer: 100
Candidate Answer: 100

QID : 348 -

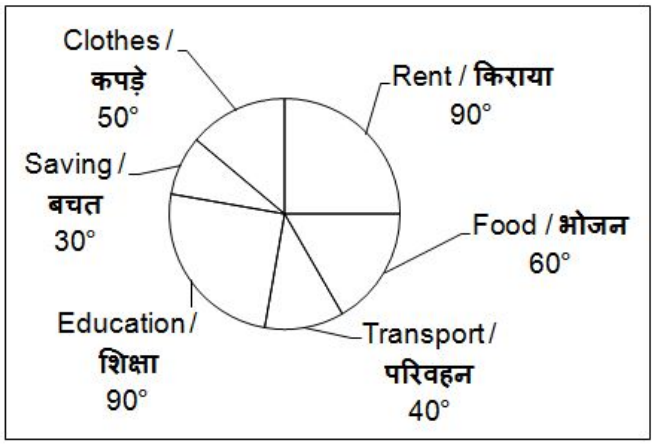

The following pie chart shows the distribution of expenses (in degrees) of a family during 2016. Total income of the family in 2016 = Rs 1080000

नीचे दिए गए वृत्त चित्र में वर्ष 2016 के दौरान एक परिवार के व्यय के वितरण (डिग्री में) को दर्शाया गया है। वर्ष 2016 में परिवार की कुल आय = 1080000 रु.

What is the total expenditure (in Rs) on Rent, Food and Transport together?

किराये, भोजन तथा परिवहन पर मिलाकर कुल कितना व्यय हुआ?

Options:

1) 450000

2) 390000

3) 570000

4) 500000

Correct Answer: 570000

Candidate Answer: 570000

testbook

QID : 349 -

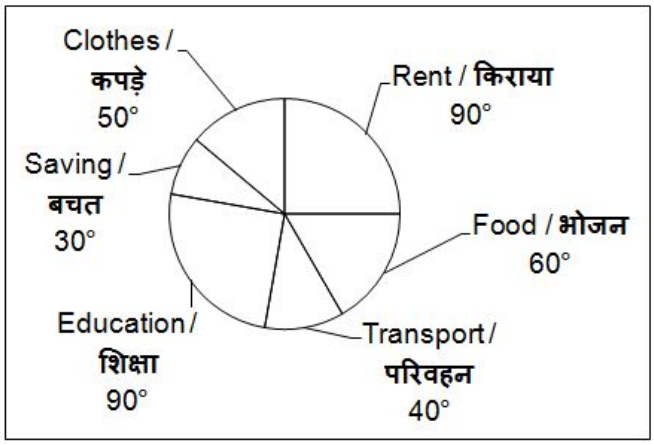

The following pie chart shows the distribution of expenses (in degrees) of a family during 2016.
Total income of the family in 2016 = Rs 1080000

नीचे दिए गए वृत्त चित्र में वर्ष 2016 के दौरान एक परिवार के व्यय के वितरण (डिग्री में) को दर्शाया गया है। वर्ष 2016 में परिवार की कुल आय = 1080000 रु.

What will be the average (in Rs) of total income spent by the family on Education, Savings and Rent?

शिक्षा, बचत तथा किराये पर किए गए कुल व्यय का औसत (रु. में) क्या होगा?

Options:
1) 220000

2) 215000

3) 205000

4) 210000
Correct Answer: 210000
Candidate Answer: 210000

QID : 350 -

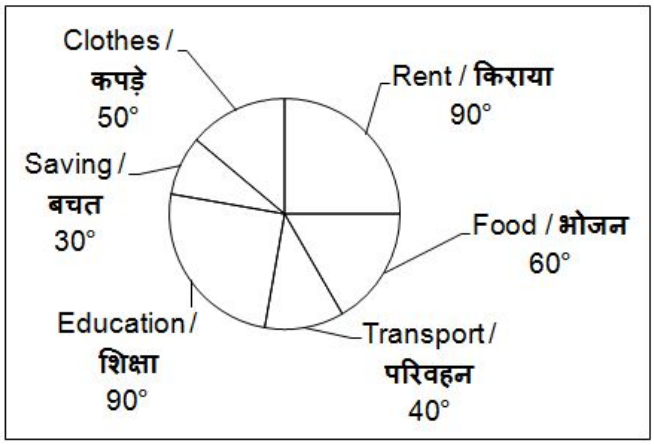

The following pie chart shows the distribution of expenses (in degrees) of a family during 2016. Total income of the family in 2016 = Rs 1080000

नीचे दिए गए वृत्त चित्र में वर्ष 2016 के दौरान एक परिवार के व्यय के वितरण (डिग्री में) को दर्शाया गया है। वर्ष 2016 में परिवार की कुल आय = 1080000 रु.

Income of the family in the year 2015 was 20% less than that in the year 2016 and the ratio of their savings in 2015 and 2016 is 2 : 5. Approximately what percentage they saved in the year 2015?

परिवार की आय वर्ष 2015 में वर्ष 2016 की आय से 20% कम थी और वर्ष 2015 तथा वर्ष 2016 में उनकी बचत का अनुपात 2 : 5 है। वर्ष 2015 में उन्होंने अपनी आय का लगभग कितने प्रतिशत बचत किया था?

Options:
1) 6.17

2) 4.166

3) 3.24

4) 5.66
Correct Answer: 4.166
Candidate Answer: [NOT ANSWERED]

QID : 351 - In the following question, some part of the sentence may have errors. Find out which part of the sentence has an error and select the appropriate option. If a sentence is free from error, select 'No Error'.

Roshni always want (1)/ to get the best of facilities (2)/ whether she deserves it or not. (3)/ No Error (4)
Options:
1) 1
2) 2
3) 3
4) 4
Correct Answer: 1
Candidate Answer: 2

QID : 352 - In the following question, some part of the sentence may have errors. Find out which part of the sentence has an error and select the appropriate option. If a sentence is free from error, select 'No Error'.

Rohan's mother advised (1)/ him not to drive the (2)/ car lately at night. (3)/ No Error (4)
Options:
1) 1
2) 2
3) 3
4) 4
Correct Answer: 3
Candidate Answer: 3

QID : 353 - In the following question, some part of the sentence may have errors. Find out which part of the sentence has an error and select the appropriate option. If a sentence is free from error, select 'No Error'.

I insisted but neither Praveen or his (1)/ friend Bharat is ready (2)/ to work on holiday. (3)/ No Error (4)

Options:
1) 1
2) 2
3) 3
4) 4

Correct Answer: 1

Candidate Answer: 1

QID : 354 - In the following question, some part of the sentence may have errors. Find out which part of the sentence has an error and select the appropriate option. If a sentence is free from error, select 'No Error'.

Prabhat is impressed by his (1)/ younger brother because he is cleverer (2)/ and amusing than he is. (3)/ No Error (4)

Options:
1) 1
2) 2
3) 3
4) 4

Correct Answer: 3

Candidate Answer: [NOT ANSWERED]

QID : 355 - In the following question, some part of the sentence may have errors. Find out which part of the sentence has an error and select the appropriate option. If a sentence is free from error, select 'No Error'.

In order to reach his office on time (1)/ Rohan has jogged two miles a day (2)/ until he bought his bike. (3)/ No Error (4)

Options:
1) 1
2) 2
3) 3
4) 4

Correct Answer: 2

Candidate Answer: 2

QID : 356 - In the following question, the sentence given with blank to be filled in with an appropriate word. Select the correct alternative out of the four and indicate it by selecting the appropriate option.

My house is adjacent _____ Central park.

Options:
1) to
2) with
3) of
4) from

Correct Answer: to

Candidate Answer: to

QID : 357 - In the following question, the sentence given with blank to be filled in with an appropriate word. Select the correct alternative out of the four and indicate it by selecting the appropriate option.

I prefer walking _____ jogging because I enjoy the gentle exercise of walking much more than jogging.

Options:
1) than
2) while
3) to
4) upon

Correct Answer: to

Candidate Answer: to

QID : 358 - In the following question, the sentence given with blank to be filled in with an appropriate word. Select the correct alternative out of the four and indicate it by selecting the appropriate option.

Rohan _____ for this company since 2007.

Options:
1) has been working
2) is working
3) had worked
4) worked

Correct Answer: has been working

Candidate Answer: has been working

QID : 359 - In the following question, the sentence given with blank to be filled in with an appropriate word. Select the correct alternative out of the four and indicate it by selecting the appropriate option.

Though he is old _____ he is strong.

Options:
1) but
2) yet
3) till
4) although

Correct Answer: yet

Candidate Answer: yet

QID : 360 - In the following question, the sentence given with blank to be filled in with an appropriate word. Select the correct alternative out of the four and indicate it by selecting the appropriate option.

She is a little suspicious _____ Naraine's true intentions.

Options:
1) on
2) of
3) with
4) for

Correct Answer: of

Candidate Answer: on

QID : 361 - In the following question, out of the four alternatives, select the word similar in meaning to the word given.

Antipathy

Options:
1) Clumsy
2) Dislike
3) Annoying
4) Afraid

Correct Answer: Dislike

Candidate Answer: Dislike

QID : 362 - In the following question, out of the four alternatives, select the word similar in meaning to the word given.

Dearth

Options:
1) reduce
2) contrast
3) shortage
4) glorify

Correct Answer: shortage

Candidate Answer: shortage

QID : 363 - In the following question, out of the four alternatives, select the word similar in meaning to the word given.

Piquant

Options:
1) distressing
2) gabble
3) appealing
4) pliable

Correct Answer: appealing

Candidate Answer: [NOT ANSWERED]

QID : 364 - In the following question, out of the four alternatives, select the word similar in meaning to the word given.

Presumptuous

Options:
1) arrogant
2) negligent
3) resonant
4) assumption

Correct Answer: arrogant

Candidate Answer: assumption

QID : 365 - In the following question, out of the four alternatives, select the word similar in meaning to the word given.

Stentorian

Options:
1) loyal and committed
2) extremely loud
3) unnecessary
4) very strict

Correct Answer: extremely loud

Candidate Answer: [NOT ANSWERED]

QID : 366 - In the following question, out of the four alternatives, select the word opposite in meaning to the word given.

Tedious

Options:
1) ambiguity
2) interesting
3) incidental
4) devotional

Correct Answer: interesting

Candidate Answer: [NOT ANSWERED]

QID : 367 - In the following question, out of the four alternatives, select the word opposite in meaning to the word given.

Turbulent

Options:
1) vivacious
2) peaceful
3) prophecy
4) affirm

Correct Answer: peaceful

Candidate Answer: peaceful

QID : 368 - In the following question, out of the four alternatives, select the word opposite in meaning to the word given.

Ulterior

Options:
1) damp
2) hoarse
3) defiant
4) overt

Correct Answer: overt

Candidate Answer: [NOT ANSWERED]

QID : 369 - In the following question, out of the four alternatives, select the word opposite in meaning to the word given.

Vanity

Options:
1) zest
2) abdicate
3) conceit
4) modesty

Correct Answer: modesty

Candidate Answer: modesty

QID : 370 - In the following question, out of the four alternatives, select the word opposite in meaning to the word given.

Malaise

Options:
1) despair
2) sickness
3) healthy
4) enervation

Correct Answer: healthy

Candidate Answer: healthy

QID : 371 - In the following question, out of the four alternatives, select the alternative which best expresses the meaning of the idiom/phrase.

A cock and bull story

Options:
1) An important story
2) An imaginary story
3) A long story
4) A short story

Correct Answer: An imaginary story

Candidate Answer: An imaginary story

QID : 372 - In the following question, out of the four alternatives, select the alternative which best expresses the meaning of the idiom/phrase.

Black ox

Options:
1) Nervous
2) Impossible
3) Misfortune
4) Ugly

Correct Answer: Misfortune

Candidate Answer: [NOT ANSWERED]

QID : 373 - In the following question, out of the four alternatives, select the alternative which best expresses the meaning of the idiom/phrase.

Broke a lance with

Options:
1) To appear suddenly
2) To argue against
3) To burst out
4) To break promise

Correct Answer: To argue against

Candidate Answer: To break promise

QID : 374 - In the following question, out of the four alternatives, select the alternative which best expresses the meaning of the idiom/phrase.

Cry wolf

Options:
1) To condemn
2) To praise aloud
3) To raise a false alarm
4) Clamour

Correct Answer: To raise a false alarm

Candidate Answer: To condemn

QID : 375 - In the following question, out of the four alternatives, select the alternative which best expresses the meaning of the idiom/phrase.

Broke Reed

Options:
1) Stiffness
2) To break trust
3) Support that failed
4) To break peace

Correct Answer: Support that failed

Candidate Answer: To break trust

QID : 376 - Improve the bracketed part of the sentence.

The burglar **(broke in)** Mr. Mehta's house last night.

Options:
1) broke open
2) broke through
3) broke into
4) no improvement

Correct Answer: broke into

Candidate Answer: broke into

QID : 377 - Improve the bracketed part of the sentence.

No sooner **(he had returned home then)** his grandparents felt happy.

Options:
1) did he return home than
2) he had returned home than
3) had he returned home when
4) no improvement

Correct Answer: did he return home than

Candidate Answer: did he return home than

QID : 378 - Improve the bracketed part of the sentence.

Ayesha purchased **(the very good)** of all the suits kept in the shop.

Options:
1) the most good
2) the best
3) the very better
4) no improvement

Correct Answer: the best

Candidate Answer: the best

QID : 379 - Improve the bracketed part of the sentence.

The train **(left)** before she reached the station.

Options:
1) would have left
2) has had left
3) had left
4) no improvement

Correct Answer: had left

Candidate Answer: had left

QID : 380 - Improve the bracketed part of the sentence.

My opinion **(for)** this film is that it will buy the Oscar award.

Options:
1) on
2) about
3) to
4) no improvement

Correct Answer: about

Candidate Answer: about

testbook

QID : 381 - In the following question, out of the four alternatives, select the alternative which is the best substitute of the phrase.

A short journey for pleasure

Options:
1) holiday
2) stroll
3) excursion
4) sniper

Correct Answer: excursion

Candidate Answer: excursion

QID : 382 - In the following question, out of the four alternatives, select the alternative which is the best substitute of the phrase.

Receiving guests warmly

Options:
1) hospitality
2) philanderer
3) docility
4) obituary

Correct Answer: hospitality

Candidate Answer: hospitality

QID : 383 - In the following question, out of the four alternatives, select the alternative which is the best substitute of the phrase.

Science of the constitution of the whole universe

Options:
1) ethnology
2) ornithology
3) physiology
4) cosmography

Correct Answer: cosmography

Candidate Answer: cosmography

QID : 384 - In the following question, out of the four alternatives, select the alternative which is the best substitute of the phrase.

Tale that brings bad reputation to somebody

Options:
1) pantheon
2) felony
3) scandal
4) portico

Correct Answer: scandal

Candidate Answer: [NOT ANSWERED]

QID : 385 - In the following question, out of the four alternatives, select the alternative which is the best substitute of the phrase.

A man who is recovering from illness.

Options:
1) dilettante
2) emeritus
3) convalescent
4) bohemian

Correct Answer: convalescent

Candidate Answer: convalescent

QID : 386 - In the following question, four words are given out of which one word is incorrectly spelt. Select the incorrectly spelt word.

Options:
1) commission
2) commentary
3) commitee
4) competition

Correct Answer: commitee

Candidate Answer: competition

QID : 387 - In the following question, four words are given out of which one word is incorrectly spelt. Select the incorrectly spelt word.

Options:
1) millennium
2) millionaire
3) millenerian
4) manageable

Correct Answer: millenerian

Candidate Answer: millionaire

QID : 388 - In the following question, four words are given out of which one word is incorrectly spelt. Select the incorrectly spelt word.

Options:
1) patience
2) pancreas
3) omnisceint
4) occurrence

Correct Answer: omnisceint

Candidate Answer: omnisceint

QID : 389 - In the following question, four words are given out of which one word is incorrectly spelt. Select the incorrectly spelt word.

Options:
1) quiesence
2) quotient
3) quinine
4) questionnaire

Correct Answer: quiesence

Candidate Answer: quiesence

QID : 390 - In the following question, four words are given out of which one word is incorrectly spelt. Select the incorrectly spelt word.

Options:
1) mellifluence
2) seudomonas
3) syndrome
4) vicissitude

Correct Answer: seudomonas

Candidate Answer: seudomonas

QID : 391 - **In the following passage some of the words have been left out. Read the passage carefully and select the correct answer for the given blank out of the four alternatives.**

World unity will bring many great _____. Life will become happier and more _____ on account of the elimination of fear of war and mental tension. With the _____ of machinery man will be relieved of the _____ of monotonous and hard physical labour. The _____ pressure of depression and discontent will be lifted and the whole world will become man's own home.

World unity will bring many great _____.

Options:
1) consequences
2) advantages
3) personalities
4) resources

Correct Answer: advantages

Candidate Answer: advantages

QID : 392 - **In the following passage some of the words have been left out. Read the passage carefully and select the correct answer for the given blank out of the four alternatives.**

World unity will bring many great _____. Life will become happier and more _____ on account of the elimination of fear of war and mental tension. With the _____ of machinery man will be relieved of the _____ of monotonous and hard physical labour. The _____ pressure of depression and discontent will be lifted and the whole world will become man's own home.

more _____ on account of the elimination of fear of war

Options:
1) secure
2) sophisticated
3) complicated
4) sensible

Correct Answer: secure

Candidate Answer: secure

QID : 393 - **In the following passage some of the words have been left out. Read the passage carefully and select the correct answer for the given blank out of the four alternatives.**

World unity will bring many great _____. Life will become happier and more _____ on account of the elimination of fear of war and mental tension. With the _____ of machinery man will be relieved of the _____ of monotonous and hard physical labour. The _____ pressure of depression and discontent will be lifted and the whole world will become man's own home.

With the _____ of machinery

Options:
1) introduction
2) repair
3) installation
4) elimination

Correct Answer: introduction

Candidate Answer: introduction

QID : 394 - **In the following passage some of the words have been left out. Read the passage carefully and select the correct answer for the given blank out of the four alternatives.**

World unity will bring many great _____. Life will become happier and more _____ on account of the elimination of fear of war and mental tension. With the _____ of machinery man will be relieved of the _____ of monotonous and hard physical labour. The _____ pressure of depression and discontent will be lifted and the whole world will become man's own home.

relieved of the _____ of monotonous and hard physical labour.

Options:
1) fewer
2) drudgery
3) piety
4) ardor

Correct Answer: drudgery

Candidate Answer: [NOT ANSWERED]

QID : 395 - **In the following passage some of the words have been left out. Read the passage carefully and select the correct answer for the given blank out of the four alternatives.**

World unity will bring many great _____. Life will become happier and more _____ on account of the elimination of fear of war and mental tension. With the _____ of machinery man will be relieved of the _____ of monotonous and hard physical labour. The _____ pressure of depression and discontent will be lifted and the whole world will become man's own home.

The _____ pressure of depression and discontent will be lifted

Options:
1) atmospheric
2) decreasing
3) constant
4) blood

Correct Answer: constant

Candidate Answer: decreasing

QID : 396 - **A passage is given with five questions following it. Read the passage carefully and select the best answer to each question out of the given four alternatives.**

Morality is identified with ethics and symbolizes the doctrine of actions right or wrong. Politics is the notion of expediency and need not always by right. If something is wrong and merely expedient; it cannot be moral. To put it the other way round, whatever is right or just, or born of sound principles and designed to promote the social good, cannot be immoral. There appears a basic confrontation between morality and politics.
The great Utilitarian Bentham maintains that, "The greatest happiness of the greatest numbers is the foundation of morals and legislation." However, often it is found that there is a conflict between convictions and principles, on the one hand, and expediency on the other. Thus, morality and politics do not often go hand in hand, for politics is based upon expediency and its foundations are of 'power'. Power corrupts, and absolute power corrupts absolutely, said Lord Acton and surely enough, corruption cannot breed morality. While morality establishes justice and fair play, politics, as Sidney Hillman opines, is the science of who gets what, when and why. Morality requires an equitable distribution of wealth, goods and commodities and opportunities while politics reeks of opportunism, of grabbing and seizing whatever you can, irrespective of the needs and claims of others. Morality stands for justice of all, while the politicians are generally selfish and self-seeking. All this goes to show that morality and politics do not go together. Any democracy today merely reiterates the story of a struggle for power, for perpetuating the safe citadel, and for keeping at bay any kind of opposition or criticism. Political parties symbolize nothing more than a bitter rivalry and quest for power by ousting all other rivals. Means and methods are thrown to the winds as long as selfish short-term aims and objectives are duly achieved and fulfilled. On the other hand, morals and morality do not permit the adoption of just any means. Values are the foremost consideration. The traditional values which are in themselves moral, and symbols of rectitude and righteousness, have undergone a radical change in our modern times. Most of the cherished old values and morals are being sacrificed at the altar of circumstances for the sake of expediency and quick gains. The current political atmosphere and scene in most parts of the world is devoid of moral ardour and sound convictions. Opportunism has become a matter of faith with politicians or those having even a slight bent of mind towards politics. Patriotism has come to be identified with politics and well illustrates Johnson's dictum of patriotism being the last refuge of scoundrels.

What do you mean by the line "Politics is the notion of expediency"?

Options:
1) politics promotes social good
2) politics proves everything to be right even if it is wrong
3) politics is an indispensable part of one's life
4) politics ensures moral justice

Correct Answer: politics proves everything to be right even if it is wrong

Candidate Answer: [NOT ANSWERED]

QID : 397 - **A passage is given with five questions following it. Read the passage carefully and select the best answer to each question out of the given four alternatives.**

Morality is identified with ethics and symbolizes the doctrine of actions right or wrong. Politics is the notion of expediency and need not always by right. If something is wrong and merely expedient; it cannot be moral. To put it the other way round, whatever is right or just, or born of sound principles and designed to promote the social good, cannot be immoral. There appears a basic confrontation between morality and politics.
The great Utilitarian Bentham maintains that, "The greatest happiness of the greatest numbers is the foundation of morals and legislation." However, often it is found that there is a conflict between convictions and principles, on the one hand, and expediency on the other. Thus, morality and politics do not often go hand in hand, for politics is based upon expediency and its foundations are of 'power'. Power corrupts, and absolute power corrupts absolutely, said Lord Acton and surely enough, corruption cannot breed morality. While morality establishes justice and fair play, politics, as Sidney Hillman opines, is the science of who gets what, when and why. Morality requires an equitable distribution of wealth, goods and commodities and opportunities while politics reeks of opportunism, of grabbing and seizing whatever you can, irrespective of the needs and claims of others. Morality stands for justice of all, while the politicians are generally selfish and self-seeking. All this goes to show that morality and politics do not go together. Any democracy today merely reiterates the story of a struggle for power, for perpetuating the safe citadel, and for keeping at bay any kind of opposition or criticism. Political parties symbolize nothing more than a bitter rivalry and quest for power by ousting all other rivals. Means and methods are thrown to the winds as long as selfish short-term aims and objectives are duly achieved and fulfilled. On the other hand, morals and morality do not permit the adoption of just any means. Values are the foremost consideration. The traditional values which are in themselves moral, and symbols of rectitude and righteousness, have undergone a radical change in our modern times. Most of the cherished old values and morals are being sacrificed at the altar of circumstances for the sake of expediency and quick gains. The current political atmosphere and scene in most parts of the world is devoid of moral ardour and sound convictions. Opportunism has become a matter of faith with politicians or those having even a slight bent of mind towards politics. Patriotism has come to be identified with politics and well illustrates Johnson's dictum of patriotism being the last refuge of scoundrels.

What does 'greatest numbers' refers to in the first line of the second paragraph of the passage?

Options:
1) people at large
2) big organizations
3) wealth of the people
4) politicians of the country

Correct Answer: people at large

Candidate Answer: people at large

QID : 398 - **A passage is given with five questions following it. Read the passage carefully and select the best answer to each question out of the given four alternatives.**

Morality is identified with ethics and symbolizes the doctrine of actions right or wrong. Politics is the notion of expediency and need not always by right. If something is wrong and merely expedient; it cannot be moral. To put it the other way round, whatever is right or just, or born of sound principles and designed to promote the social good, cannot be immoral. There appears a basic confrontation between morality and politics.
The great Utilitarian Bentham maintains that, "The greatest happiness of the greatest numbers is the foundation of morals and legislation." However, often it is found that there is a conflict between convictions and principles, on the one hand, and expediency on the other. Thus, morality and politics do not often go hand in hand, for politics is based upon expediency and its foundations are of 'power'. Power corrupts, and absolute power corrupts absolutely, said Lord Acton and surely enough, corruption cannot breed morality. While morality establishes justice and fair play, politics, as Sidney Hillman opines, is the science of who gets what, when and why. Morality requires an equitable distribution of wealth, goods and commodities and opportunities while politics reeks of opportunism, of grabbing and seizing whatever you can, irrespective of the needs and claims of others. Morality stands for justice of all, while the politicians are generally selfish and self-seeking. All this goes to show that morality and politics do not go together. Any democracy today merely reiterates the story of a struggle for power, for perpetuating the safe citadel, and for keeping at bay any kind of opposition or criticism. Political parties symbolize nothing more than a bitter rivalry and quest for power by ousting all other rivals. Means and methods are thrown to the winds as long as selfish short-term aims and objectives are duly achieved and fulfilled. On the other hand, morals and morality do not permit the adoption of just any means. Values are the foremost consideration. The traditional values which are in themselves moral, and symbols of rectitude and righteousness, have undergone a radical change in our modern times. Most of the cherished old values and morals are being sacrificed at the altar of circumstances for the sake of expediency and quick gains. The current political atmosphere and scene in most parts of the world is devoid of moral ardour and sound convictions. Opportunism has become a matter of faith with politicians or those having even a slight bent of mind towards politics. Patriotism has come to be identified with politics and well illustrates Johnson's dictum of patriotism being the last refuge of scoundrels.

Which of the following statement is 'INCORRECT' with respect to the passage?

Options:
1) morality stands for justice for all
2) power is the foundation of politics
3) morality and politics do not often go hand in hand
4) morals and morality permit the adoption of just any means

Correct Answer: morals and morality permit the adoption of just any means

Candidate Answer: [NOT ANSWERED]

QID : 399 - **A passage is given with five questions following it. Read the passage carefully and select the best answer to each question out of the given four alternatives.**

Morality is identified with ethics and symbolizes the doctrine of actions right or wrong. Politics is the notion of expediency and need not always by right. If something is wrong and merely expedient; it cannot be moral. To put it the other way round, whatever is right or just, or born of sound principles and designed to promote the social good, cannot be immoral. There appears a basic confrontation between morality and politics.
The great Utilitarian Bentham maintains that, "The greatest happiness of the greatest numbers is the foundation of morals and legislation." However, often it is found that there is a conflict between convictions and principles, on the one hand, and expediency on the other. Thus, morality and politics do not often go hand in hand, for politics is based upon expediency and its foundations are of 'power'. Power corrupts, and absolute power corrupts absolutely, said Lord Acton and surely enough, corruption cannot breed morality. While morality establishes justice and fair play, politics, as Sidney Hillman opines, is the science of who gets what, when and why. Morality requires an equitable distribution of wealth, goods and commodities and opportunities while politics reeks of opportunism, of grabbing and seizing whatever you can, irrespective of the needs and claims of others. Morality stands for justice of all, while the politicians are generally selfish and self-seeking. All this goes to show that morality and politics do not go together. Any democracy today merely reiterates the story of a struggle for power, for perpetuating the safe citadel, and for keeping at bay any kind of opposition or criticism. Political parties symbolize nothing more than a bitter rivalry and quest for power by ousting all other rivals. Means and methods are thrown to the winds as long as selfish short-term aims and objectives are duly achieved and fulfilled. On the other hand, morals and morality do not permit the adoption of just any means. Values are the foremost consideration. The traditional values which are in themselves moral, and symbols of rectitude and righteousness, have undergone a radical change in our modern times. Most of the cherished old values and morals are being sacrificed at the altar of circumstances for the sake of expediency and quick gains. The current political atmosphere and scene in most parts of the world is devoid of moral ardour and sound convictions. Opportunism has become a matter of faith with politicians or those having even a slight bent of mind towards politics. Patriotism has come to be identified with politics and well illustrates Johnson's dictum of patriotism being the last refuge of scoundrels.

What can be the suitable title to the passage?

Options:
1) Right means truth, values important to morality
2) Politics- selfish and self seeking
3) Politics based on power and power corrupts
4) Morality and politics don't go together

Correct Answer: Morality and politics don't go together

Candidate Answer: [NOT ANSWERED]

QID : 400 - **A passage is given with five questions following it. Read the passage carefully and select the best answer to each question out of the given four alternatives.**

Morality is identified with ethics and symbolizes the doctrine of actions right or wrong. Politics is the notion of expediency and need not always by right. If something is wrong and merely expedient; it cannot be moral. To put it the other way round, whatever is right or just, or born of sound principles and designed to promote the social good, cannot be immoral. There appears a basic confrontation between morality and politics.
The great Utilitarian Bentham maintains that, "The greatest happiness of the greatest numbers is the foundation of morals and legislation." However, often it is found that there is a conflict between convictions and principles, on the one hand, and expediency on the other. Thus, morality and politics do not often go hand in hand, for politics is based upon expediency and its foundations are of 'power'. Power corrupts, and absolute power corrupts absolutely, said Lord Acton and surely enough, corruption cannot breed morality. While morality establishes justice and fair play, politics, as Sidney Hillman opines, is the science of who gets what, when and why. Morality requires an equitable distribution of wealth, goods and commodities and opportunities while politics reeks of opportunism, of grabbing and seizing whatever you can, irrespective of the needs and claims of others. Morality stands for justice of all, while the politicians are generally selfish and self-seeking. All this goes to show that morality and politics do not go together. Any democracy today merely reiterates the story of a struggle for power, for perpetuating the safe citadel, and for keeping at bay any kind of opposition or criticism. Political parties symbolize nothing more than a bitter rivalry and quest for power by ousting all other rivals. Means and methods are thrown to the winds as long as selfish short-term aims and objectives are duly achieved and fulfilled. On the other hand, morals and morality do not permit the adoption of just any means. Values are the foremost consideration. The traditional values which are in themselves moral, and symbols of rectitude and righteousness, have undergone a radical change in our modern times. Most of the cherished old values and morals are being sacrificed at the altar of circumstances for the sake of expediency and quick gains. The current political atmosphere and scene in most parts of the world is devoid of moral ardour and sound convictions. Opportunism has become a matter of faith with politicians or those having even a slight bent of mind towards politics. Patriotism has come to be identified with politics and well illustrates Johnson's dictum of patriotism being the last refuge of scoundrels.

Which of the following is 'CORRECT' with respect to the passage?

Options:
1) current politics has moral ardours and sound convictions
2) traditional values are not the symbol of rectitude and righteousness
3) politics is the science who gets what, when and how
4) politicians are selfish and self-seeking

Correct Answer: politicians are selfish and self-seeking

Candidate Answer: [NOT ANSWERED]

testbook