testbook PASS ATTEMPT ALL TESTS ACROSS ALL EXAMS
₹599 FOR 1 YEAR BUY NOW testbook

Railway Group D Expected Questions - Reasoning 2018

Question 1

In the following question, select the number which can be placed at the sign of question mark (?) from the given alternatives

125	7	2	25
39	9	8	39
98	6	4	?

a) 23 b)27
c) 35 d) 49

Question 2

In the question, a statement is given, followed by two arguments, I and II. You must consider the statement to be true even if it seems to be at variance from commonly known facts. You must decide which of the given arguments, if any, is a strong argument.

Statement: Should speed breakers be banned?
Argument I: Yes, data shows that number of accidents increase after putting the speed breakers.
Argument II: No, it teaches fast drivers a lesson.

a) if only argument I is strong
b) if only argument II is strong.
c) if both I and II are strong.
d) if neither I nor II is strong.

Question 3

A series is given with one term missing. Select the correct alternative from the given ones that will complete the series.

a) EK b) DL
c) EJ d) DK

Question 4

Pointing to the photograph, Sunita said, "This boy is the son of my sister's mother - in - law's only son's wife." How is Sunita related to the boy?

a) Aunt b) Mother
c) Grandmother d) Can't be determined

Question 5

Arrange the given words in the sequence in which they occur in the dictionary.

1. Loathe 2. Living 3. Locate 4. Local 5. Literate

a) 52143 b) 52134
c) 51234 d) 51243

Question 6

In a row of boys, Atul is seventh from the start and twenty second from end. How many boys are there in the row?

a) 27 b) 28
c) 29 d) 30

Question 7

In the following question, select the related word from the given alternatives.

Cricket : 11 : Volleyball : ?

a) 5 b) 6
c) 9 d) 11

testbook.com

CURRENT AFFAIRS FASTEST WAY TO PREPARE CURRENT AFFAIRS GET IT ON Google Play

testbook PASS ATTEMPT ALL TESTS ACROSS ALL EXAMS
₹400 FOR 4 MONTHS BUY NOW testbook

Question 8

Direction: Below a question is given with two statements (I) and (II). These statements may be either independent causes or may be effects of independent causes or a common cause. One of these statements may be the effect of the other statement. Read both the statements and decide which of the following answer choice correctly depicts the relationship between these two statements.

Statements:

I. The college banned students from using cell phones inside classrooms.

II. Many of the students of the college were found playing with cell phones during lectures.

a) Statement I is the cause and statement II is its effect.
b) Statement II is the cause and statement I is its effect.
c) Both the statements I and II are independent causes.
d) Both the statements I and II are effects of independent causes.

Question 9

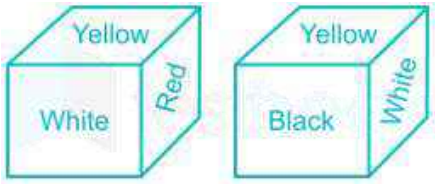

Two positions of a dice are given below. Identify the face opposite the face showing Red.

a) Blue b) White
c) Black d) Cannot be determined

Question 10

In a certain code language, "RANGE" is written as "FIQEW" and "ARAGE" is written as "FIDVF". How is "PRANK" written in that code language?

a) MQEWV b) LPDVU
c) UVDPL d) VWEQM

Question 11

If 4th day of the month is Tuesday, which day will fall on the 5th day after the 21st of that month?

a) Monday b) Tuesday
c) Wednesday d) Thursday

Question 12

Direction: One statement is given followed by two conclusions/assumptions, I and II. You must consider the statement to be true, even if it seems to be at variance from commonly known facts. You are to decide which of the given conclusions/assumptions be drawn from the given statement.

Statement:

The price of vegetables are rising in the market.

Conclusions:

I. Vegetables are becoming a rare commodity.
II. People cannot eat vegetables.

a) Only Conclusion I follows
b) Only Conclusion II follows

testbook PASS ATTEMPT ALL TESTS ACROSS ALL EXAMS
₹200 FOR 1 MONTH BUY NOW testbook

testbook PASS ATTEMPT ALL TESTS ACROSS ALL EXAMS
₹599 FOR 1 YEAR BUY NOW testbook

c) Both the Conclusions I and II follow
d) Neither Conclusion I nor II follows

Question 13

A statement is given followed by two inferences I and II. You have to consider the statement to be true even if it seems to be at variance from commonly known facts. You have to decide which of the given inferences, if any, follow from the given statement?

Statement: Government has announced a relief package for the flood affected area.

Inferences:

I. Severe flood has occurred in an area.
II. Relief measures have not been taken in that area before this step taken by the Government.

a) Only inference I follows
b) Only inference II follows
c) Both the inferences follow
d) None of the inferences follow

Question 14

At what time between 3 o'clock and 4 o'clock the hands of a clock are together.

a) $16\frac{4}{11}$ b) $14\frac{4}{13}$

c) $15\frac{4}{11}$ d) $11\frac{4}{19}$

Question 15

A series is given with one term missing. Select the correct alternative from the given ones that will complete the series.
6, 8, 28, 146, ?

a) 276 b) 588
c) 1030 d) 1254

Question 16

In the following question, select the related word from the given alternatives.

Hermit : Solitude :: Intruder : ?

a) Police b) Thief
c) Burglar d) Guest

Question 17

In a certain code language, "WILDHORN" is written as "1133" and "RAPTURE" is written as "1089". How is "PORTLOUIS" written in that code language?

a) 1395 b) 1485
c) 1584 d) 1595

Question 18

In the question below is given a statement followed by two assumptions numbered I and II. An assumption is something supposed or taken for granted. You have to consider the statement and the following assumptions and decide which of the assumptions is implicit in the statement.

Statement: The odd-even traffic system to fight increased air pollution has received mixed response from people.

CURRENT AFFAIRS FASTEST WAY TO PREPARE CURRENT AFFAIRS GET IT ON Google Play

testbook PASS ATTEMPT ALL TESTS ACROSS ALL EXAMS
₹400 FOR 4 MONTHS BUY NOW testbook

Assumptions:

I. Air pollution has decreased due to odd-even system.
II. Every citizen has welcomed the odd-even system.

a) Only assumption I is implicit.
b) Only assumption II is implicit.
c) Neither assumption I nor II is implicit.
d) Both assumptions I and II are implicit

Question 19

Four girls Riya, Tina, Niti and Mona are playing Ludo, Riya is facing south, Mona is facing east, Niti is facing west and Tina is sitting left of the Niti.
Who is sitting in front of Tina?

a) Riya b) Niti
c) Can't determine d) Mona

Question 20

If Neha says, "Anusha's father Ramu is the only son of my father - in - law Manish", then how is Bindhu, who is the sister of Anusha, related to Manish?

a) Niece b) Daughter
c) Granddaughter d) Daughter-in-law

Question 21

From the alternatives, select the word that cannot be formed using the letters in the given word.

Given Word: INDUSTRY

a) TURN b) DRY
c) DUSTER d) STUDY

testbook.com

testbook PASS ATTEMPT ALL TESTS ACROSS ALL EXAMS
₹200 FOR 1 MONTH BUY NOW testbook