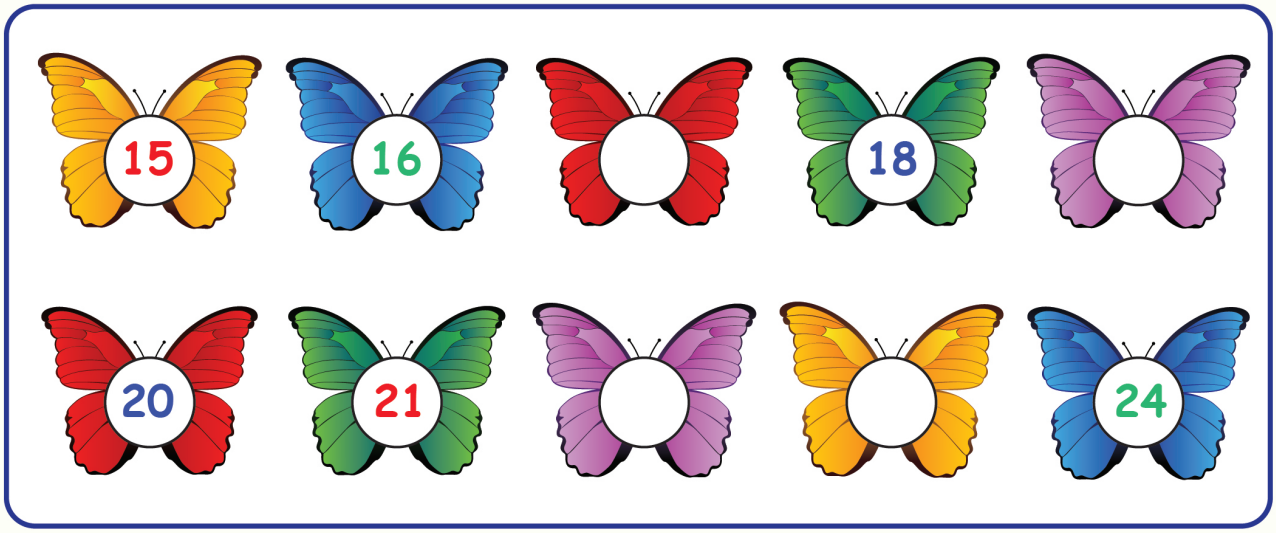

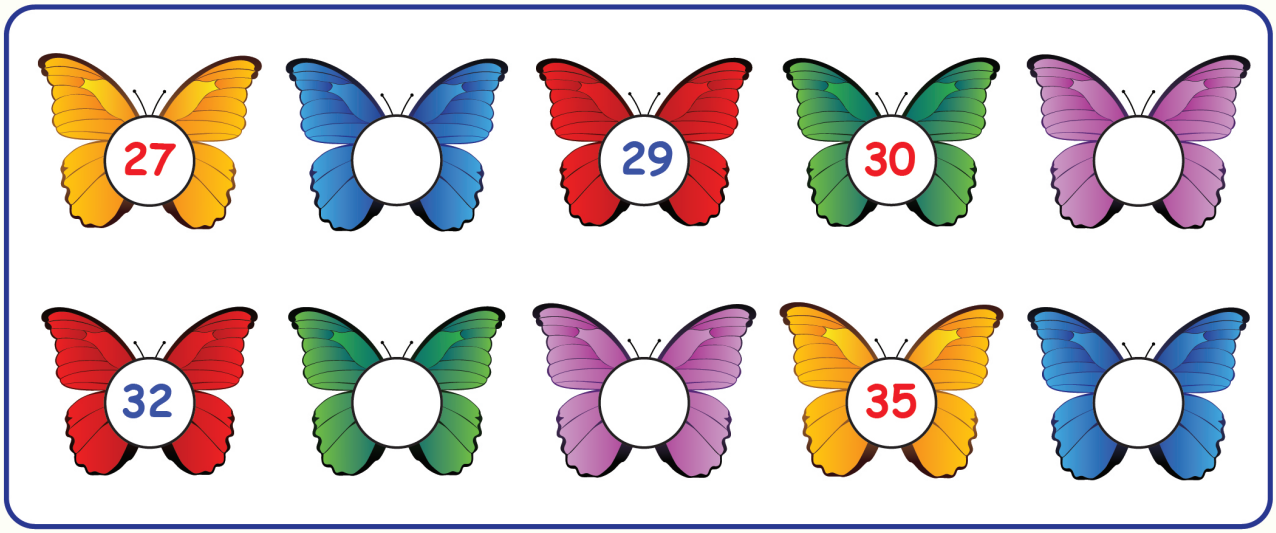

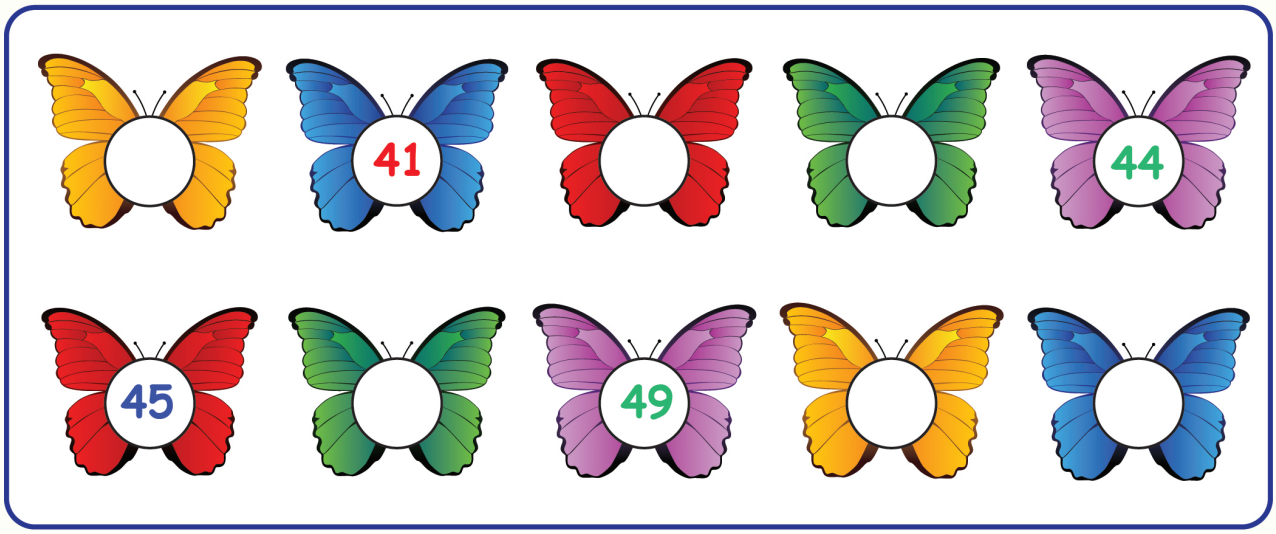

Fill in the missing numbers.

ClassMonitor
Scan with
ClassMonitor for help.