Name: _____ Date: _____

Volume of a Sphere

$$V = \frac{4}{3}\pi r^3$$

SPHERE:	PROCESS:	ANSWER:
1) 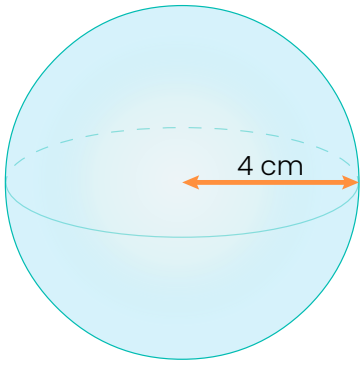		
2) 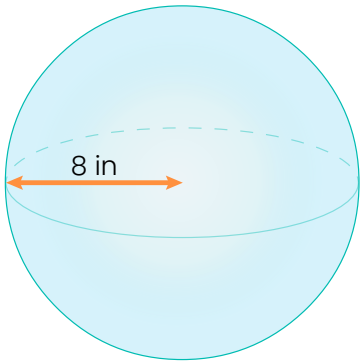		

kami

Name: _____ Date: _____

Volume of a Sphere

SPHERE:	PROCESS:	ANSWER:
3) 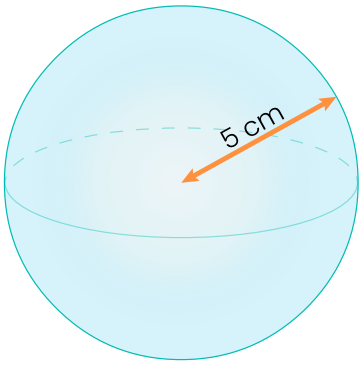		
4) 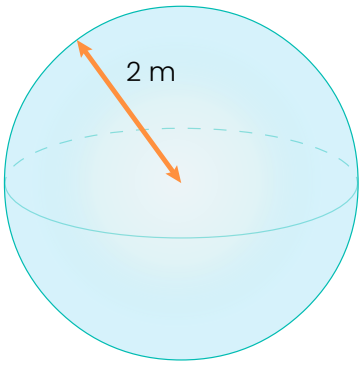		
5) 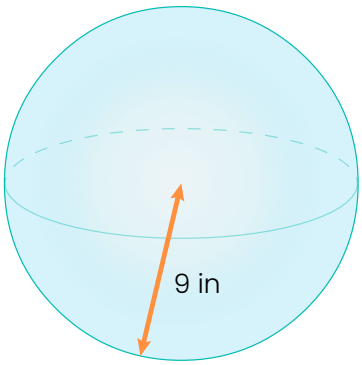		

kami