NUMBER LINE ADDITION

Finish the number sentences. Use the number lines to help you.

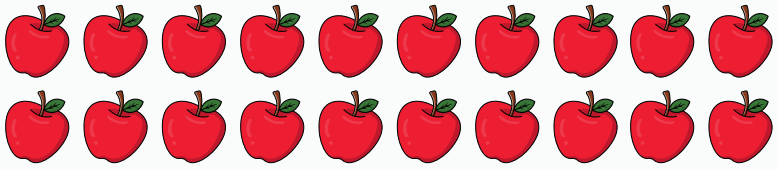

+ 8 = ☐

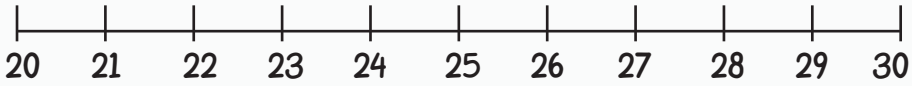

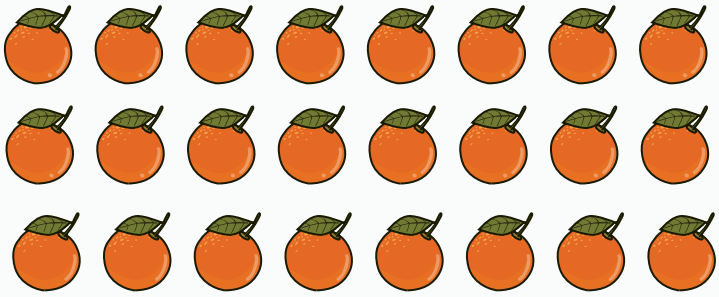

+ 6 = ☐

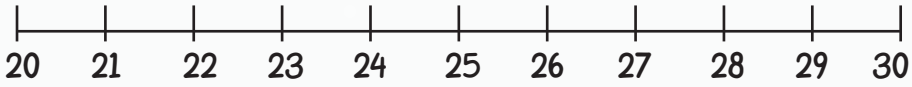

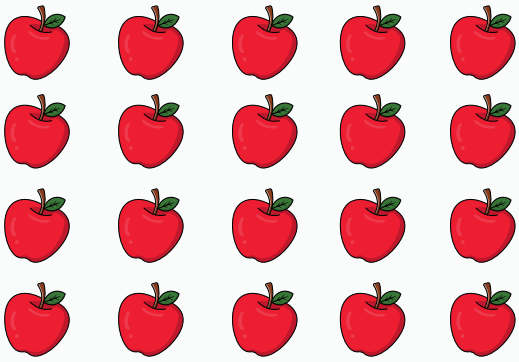

+ 5 = ☐

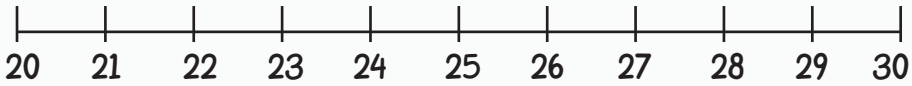

kami