Bílý na tahu (LP,0235)

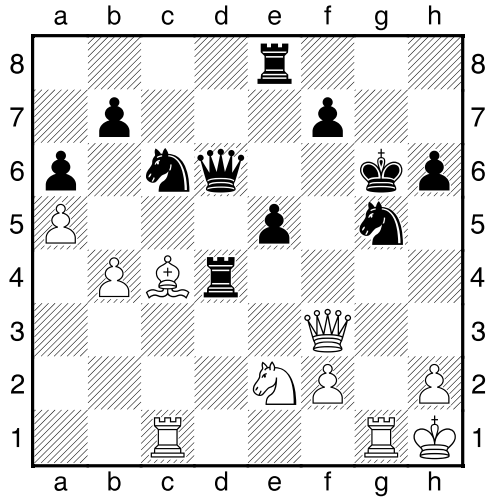

Bílý na tahu (LP,0236)

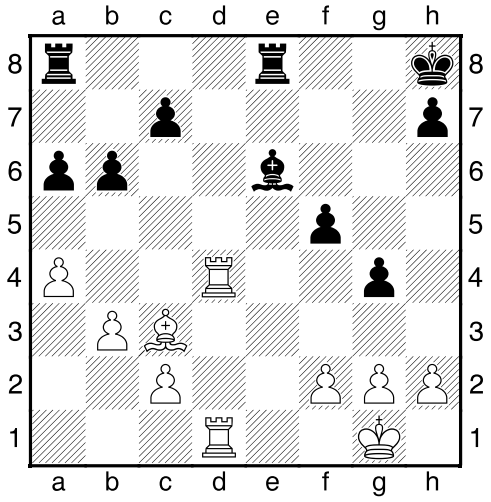

Bílý na tahu (LP,0237)

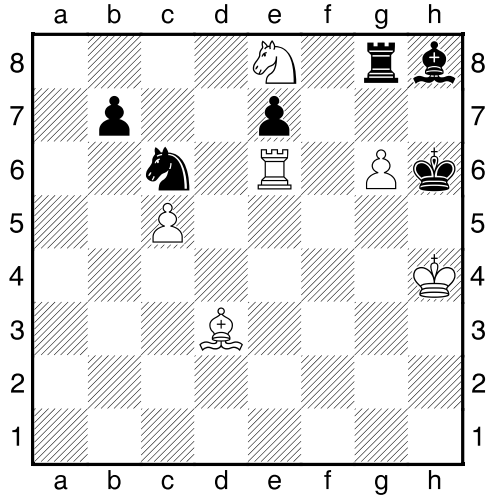

Bílý na tahu (LP,0238)

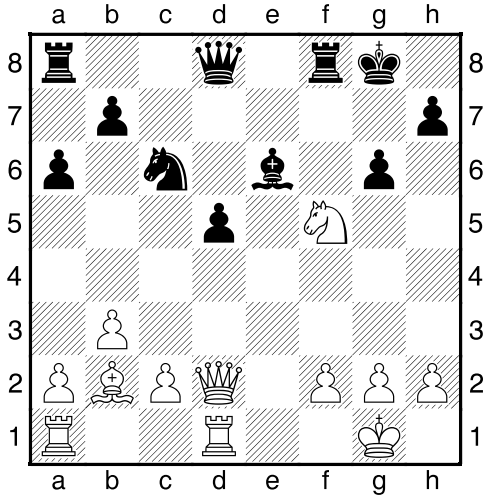

Bílý na tahu (LP,0239)

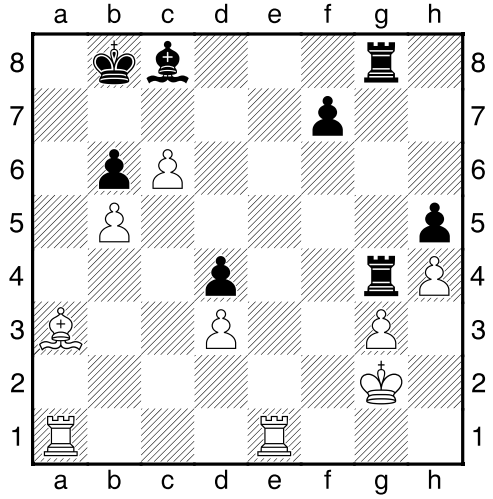

Bílý na tahu (LP,0240)

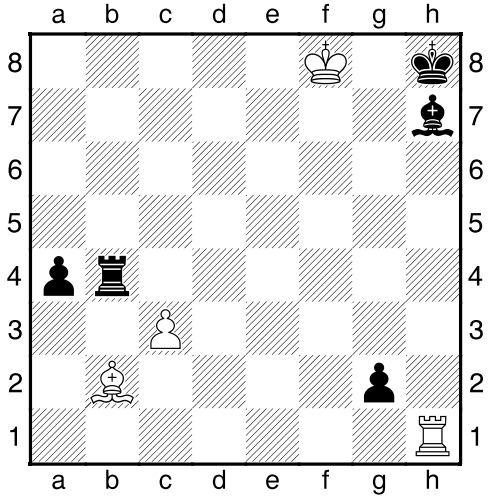

Bílý na tahu

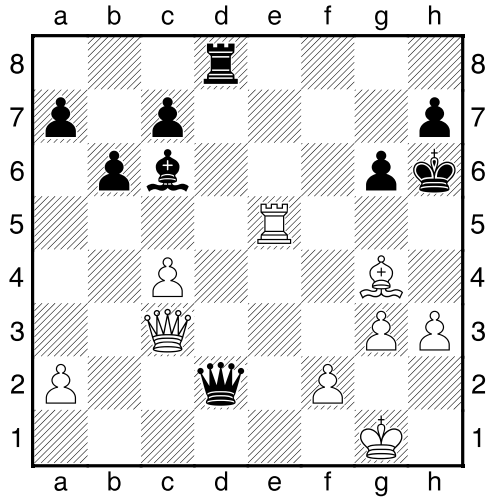

NÁPOVĚDA: 1.Vh5+

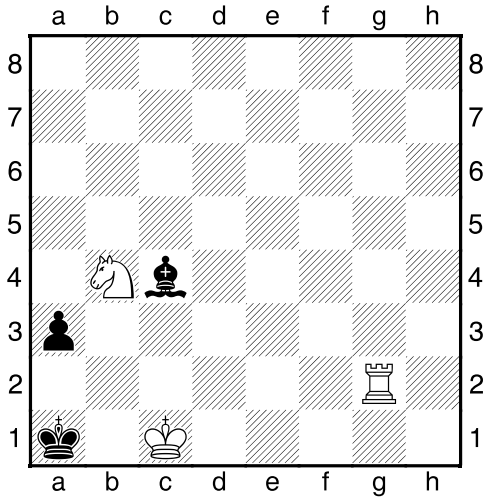

Bílý na tahu

NÁPOVĚDA: 1.Va2+

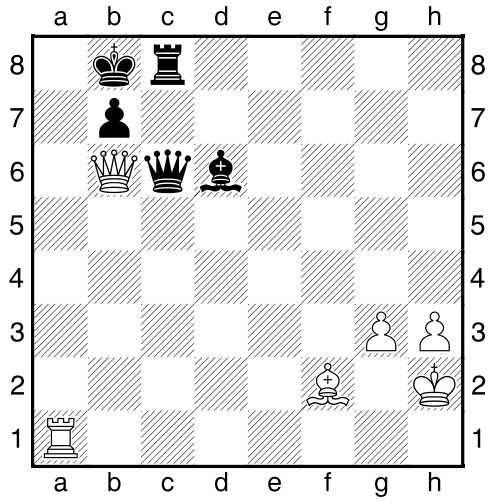

Bílý na tahu

NÁPOVĚDA: 1.Va8+

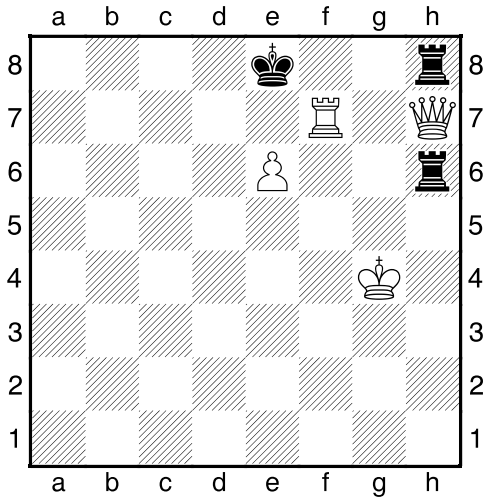

Bílý na tahu

NÁPOVĚDA: 1.Vf8+

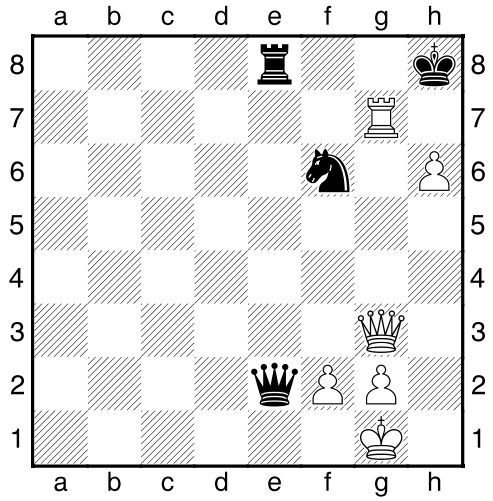

Bílý na tahu

NÁPOVĚDA: 1.Vh7+

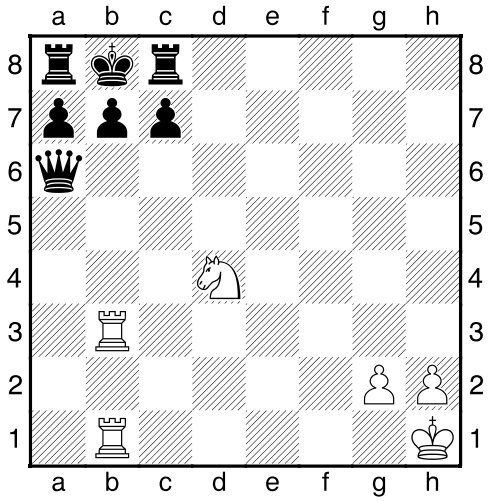

Bílý na tahu

NÁPOVĚDA: 1.Vxb7+

My-Chess 34 (Lehké), 06.05.2024
Mezní pole
(ŠK Biolek 007,x)

!!! Vyznačte nebo napište mezní pole pěšců podle zadání pod diagramy !!!

* * * ♙ * * *

* * * ♟ * * *

1.

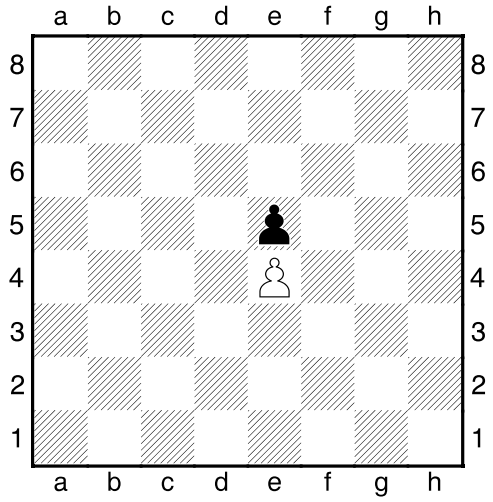

příklad Cvičná pozice

Jaká jsou mezní pole pěšce e5?

2.

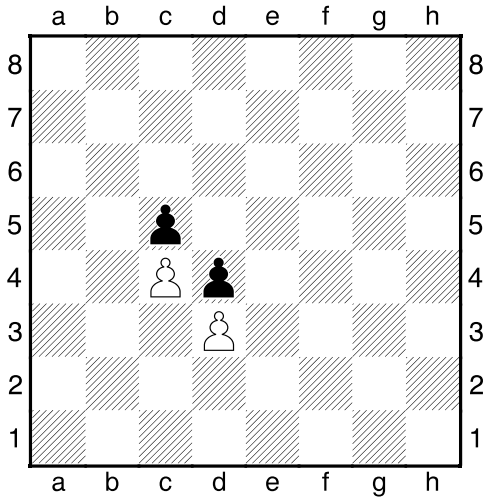

příklad Cvičná pozice

Jaká jsou mezní pole pěšce d3?

3.

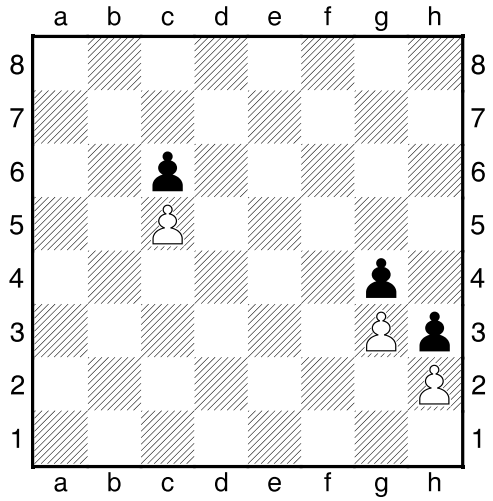

příklad Cvičná pozice

Jaká jsou mezní pole pěšců c6 a g4?

4.

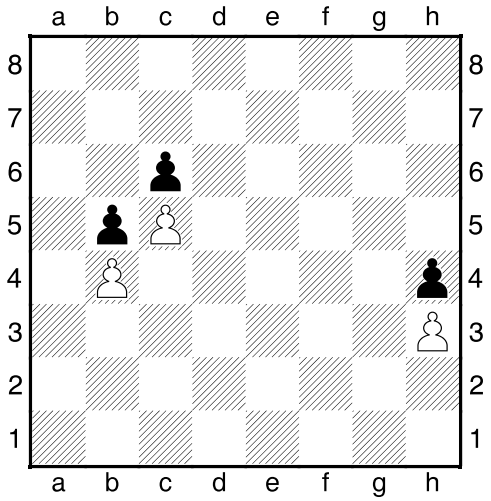

příklad Cvičná pozice

Jaká jsou mezní pole pěšců b4 a h3?