Černý na tahu

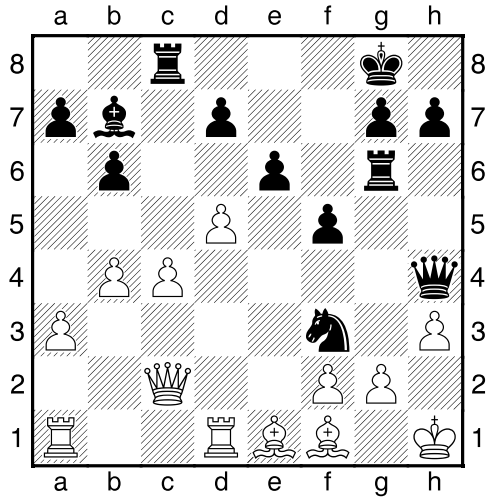

Černý na tahu

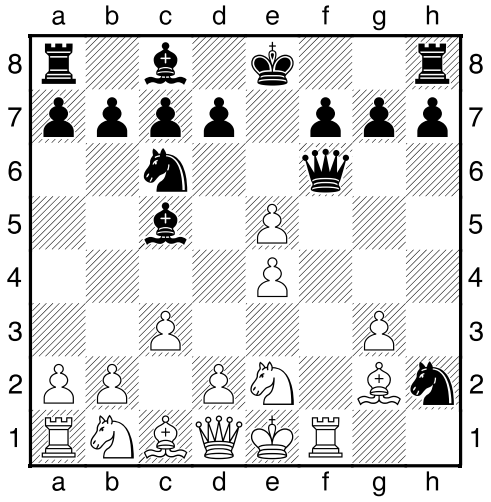

Černý na tahu

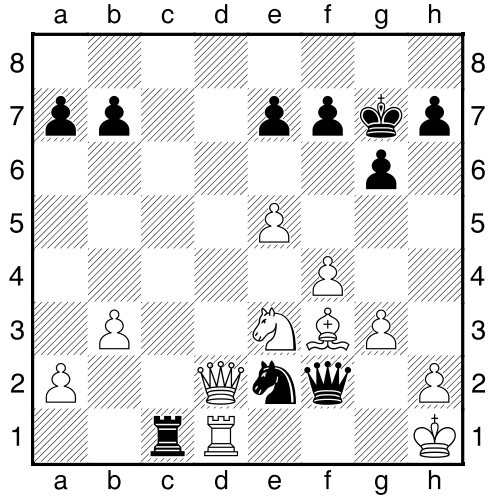

Černý na tahu

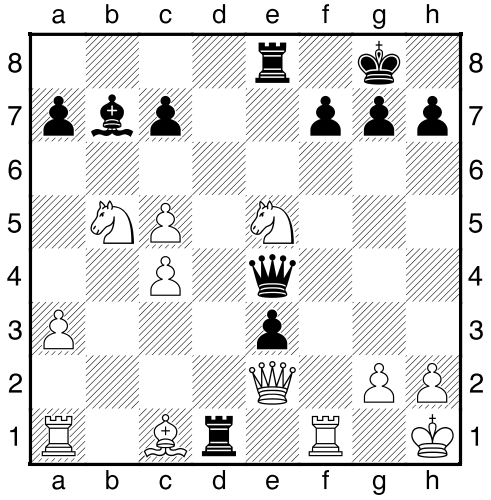

Černý na tahu

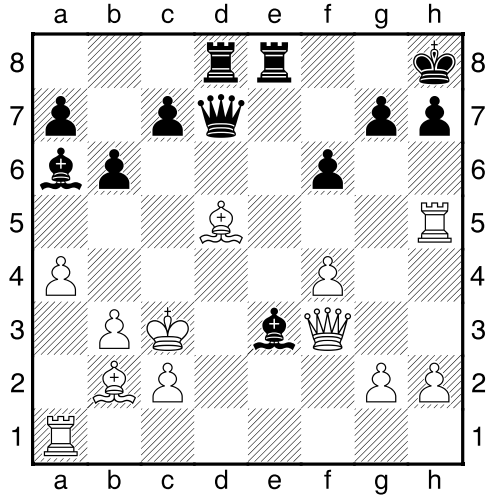

Černý na tahu

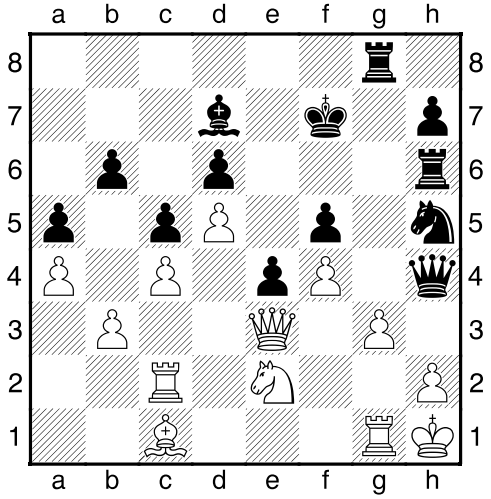

Černý na tahu

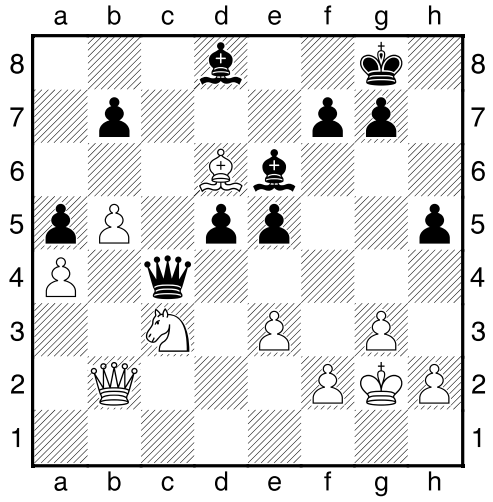

Černý na tahu

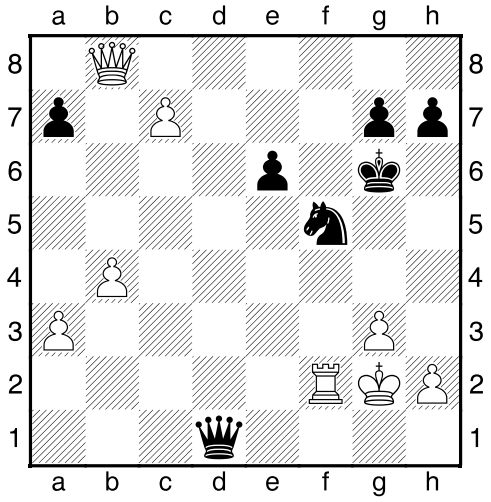

Černý na tahu

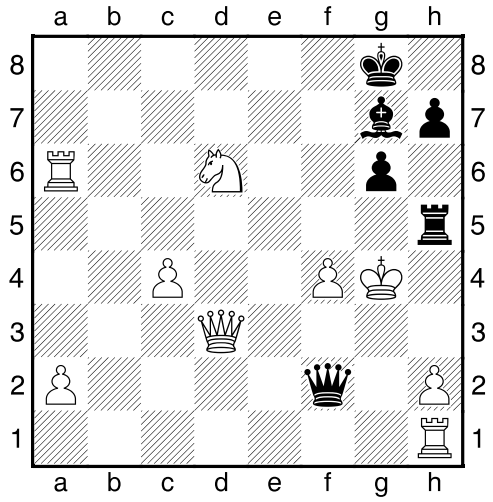

Černý na tahu

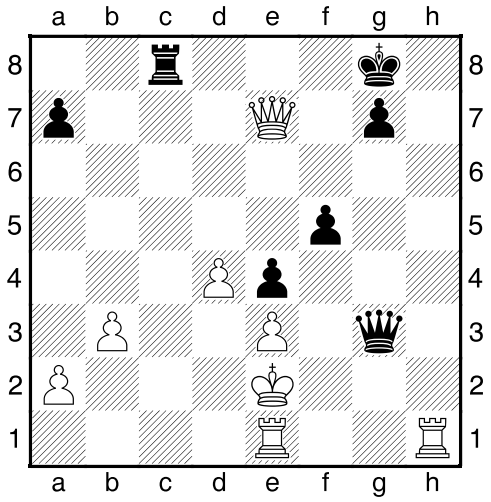

Černý na tahu

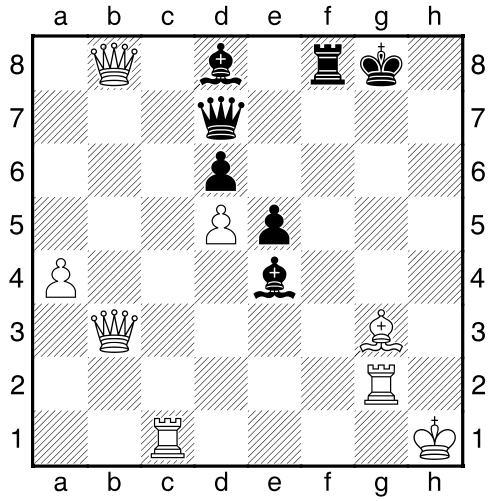

Černý na tahu

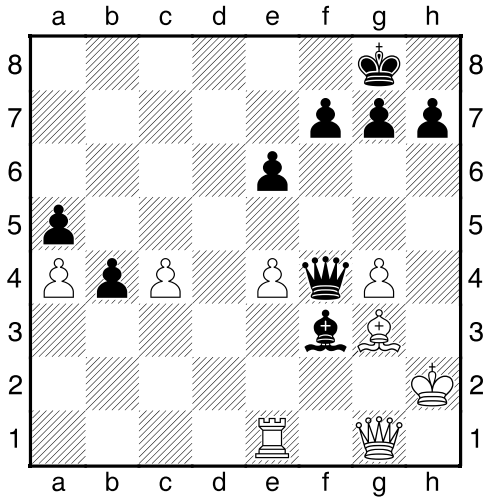

My-Chess 11 (Střední), 13.11.2023
Mezní pole
(ŠK Biolek 007,x)

!!! Pod každý diagram napište první tah a jak partie dopadne !!!

* * * ♙ * * *

* * * ♟ * * *

1.

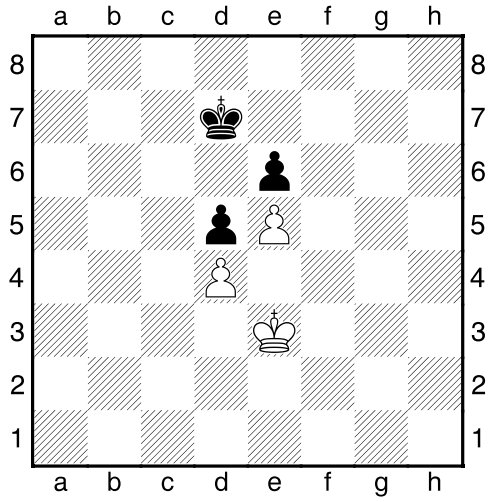

příklad Bílý na tahu

2.

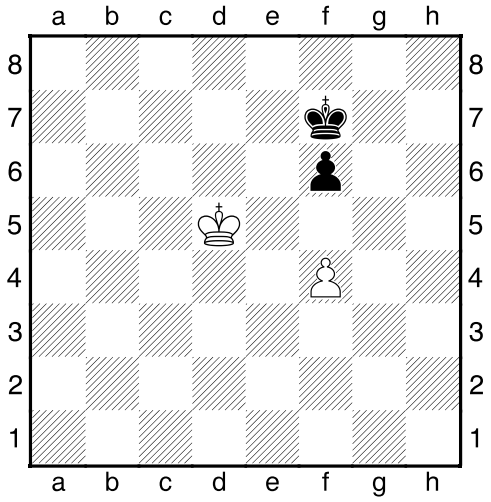

příklad Černý na tahu

3.

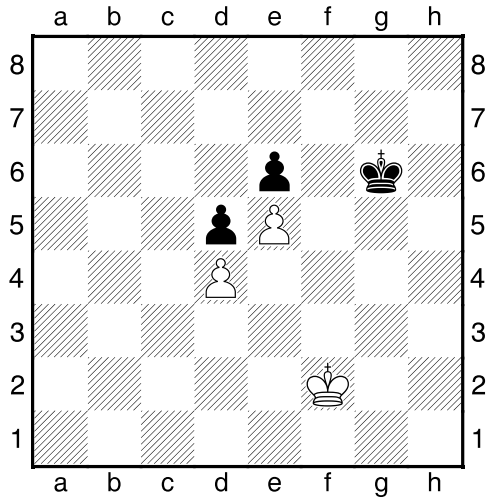

příklad Bílý na tahu

4.

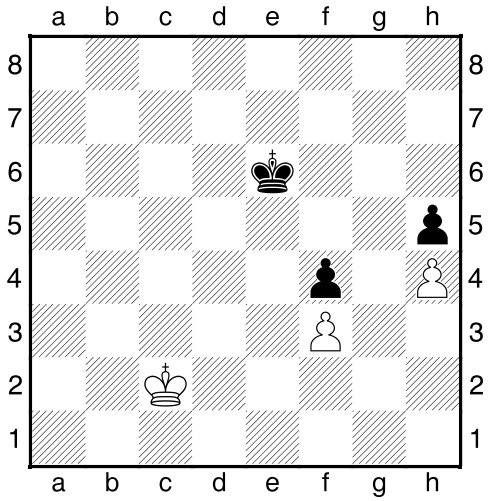

příklad Černý na tahu