Guía de ejercicios Matemática

Practicando hasta el número 6

Nombre:_____ **Curso:**_____ **Fecha:**_____

1. Une con el dígito que corresponda.

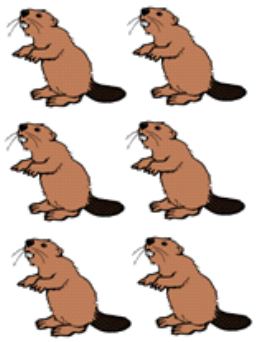	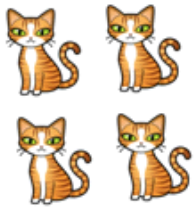	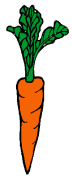	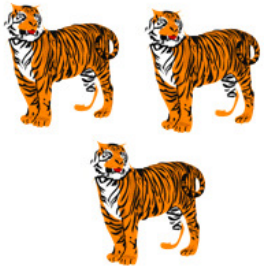	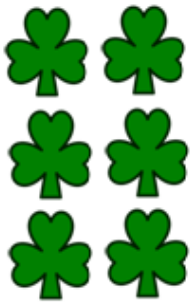	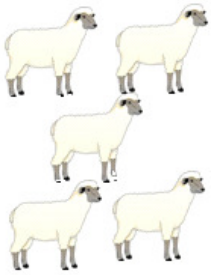
5	2	1	4	3	6

2.

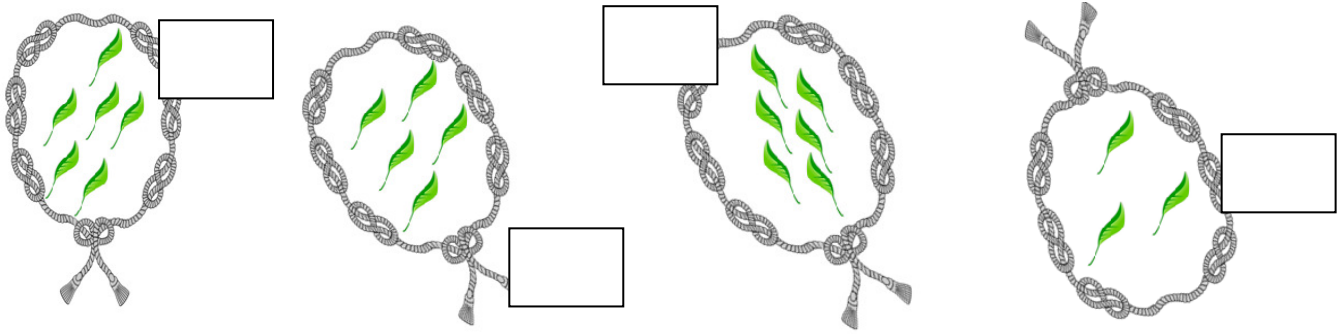

Escribe el dígito que corresponda.

3. Completa con el dígito que corresponde.

	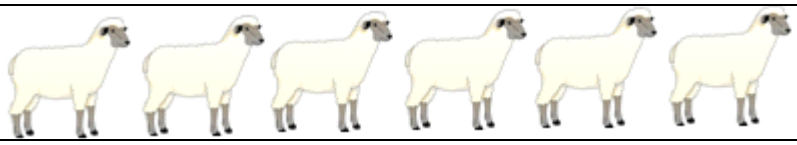
	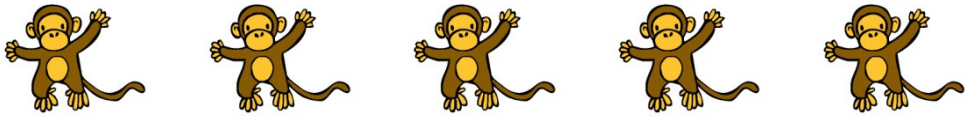
	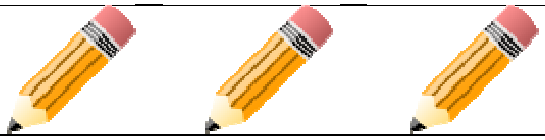