Suimiú

Úsáid an uimhirlíne le cuidiú leat.

4 + 3 =

0 1 2 3 4 5 6 7 8 9 10

8 + 2 =

0 1 2 3 4 5 6 7 8 9 10

6 + 3 =

0 1 2 3 4 5 6 7 8 9 10

4 + 4 =

0 1 2 3 4 5 6 7 8 9 10

5 + 5 =

0 1 2 3 4 5 6 7 8 9 10

3 + 4 =

0 1 2 3 4 5 6 7 8 9 10

4 + 6 =

0 1 2 3 4 5 6 7 8 9 10

2 + 7 =

0 1 2 3 4 5 6 7 8 9 10

3 + 3 =

0 1 2 3 4 5 6 7 8 9 10

© Copyright 2017, www.sparklebox.co.uk