Name : _____ Score : _____

Counting Cubes

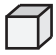 = 1 cm^3

Count the cubes and find the volume of each shape.

1)

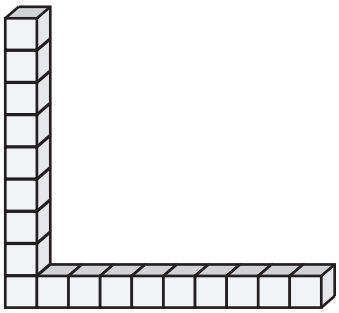

Volume = _____

2)

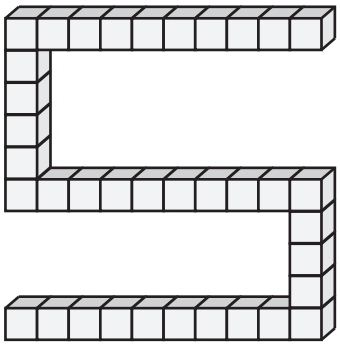

Volume = _____

3)

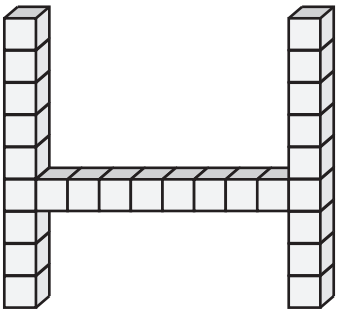

Volume = _____

4)

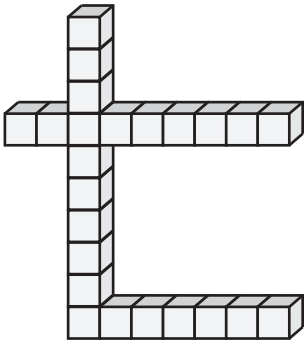

Volume = _____

5)

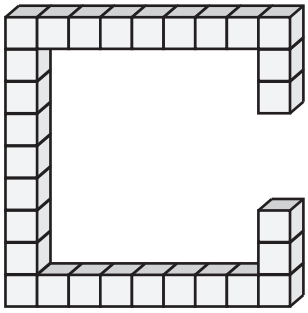

Volume = _____

6)

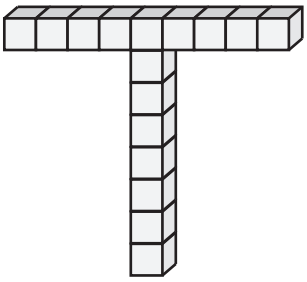

Volume = _____

7)

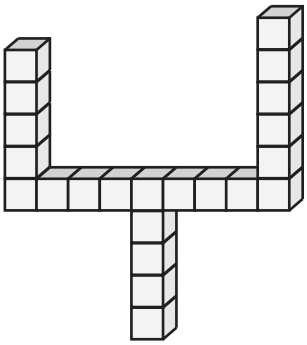

Volume = _____

8)

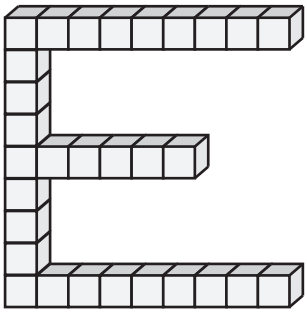

Volume = _____

9)

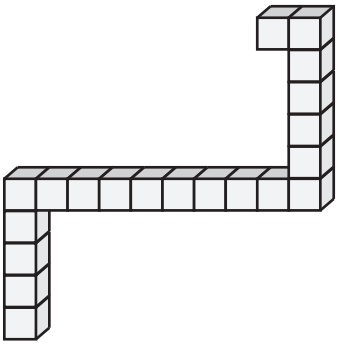

Volume = _____

Name : _____ Score : _____

Answer Key

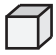 = 1 cm^3

Count the cubes and find the volume of each shape.

1)

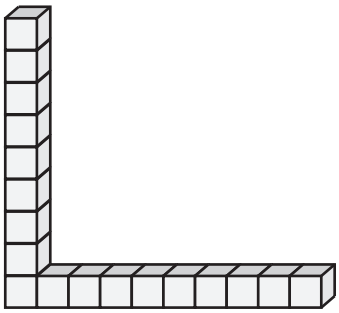

Volume = **18 cm^3**

2)

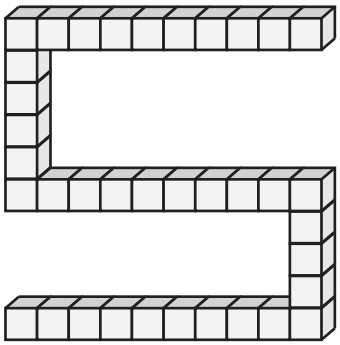

Volume = **37 cm^3**

3)

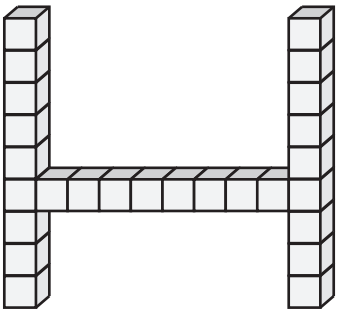

Volume = **26 cm^3**

4)

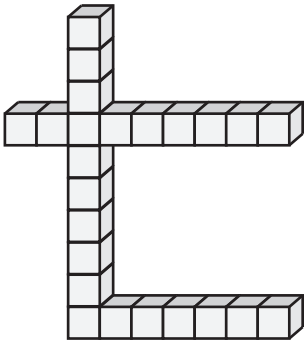

Volume = **24 cm^3**

5)

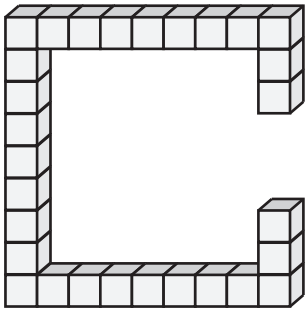

Volume = **29 cm^3**

6)

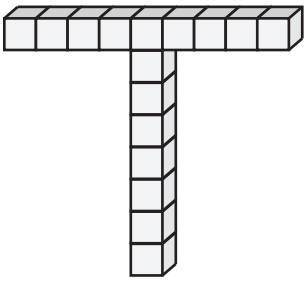

Volume = **16 cm^3**

7)

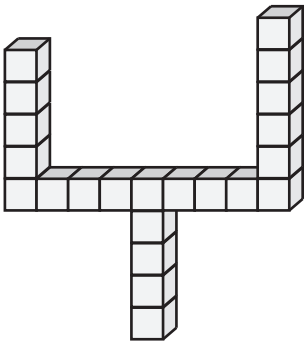

Volume = **22 cm^3**

8)

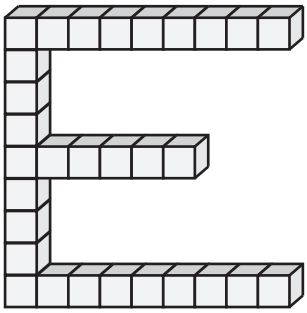

Volume = **30 cm^3**

9)

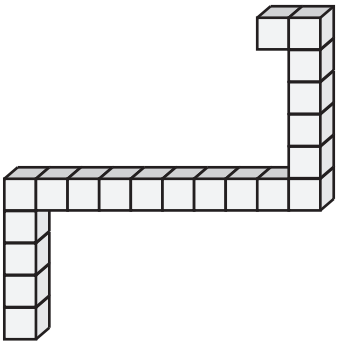

Volume = **20 cm^3**