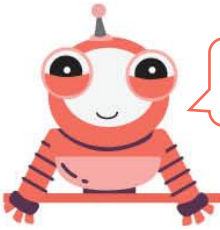

As recommended by gov.uk

Home Learning Pack

Year 1

Week 6

01/06/2020

Take a picture while you work through this booklet and tweet us **@ClassroomSecLtd** using the hashtags **#CSKids** and **#HomeLearningHero** to be in with a chance of winning a month's subscription to **classroomsecrets.co.uk**.

Monday – Measure Mass

1.

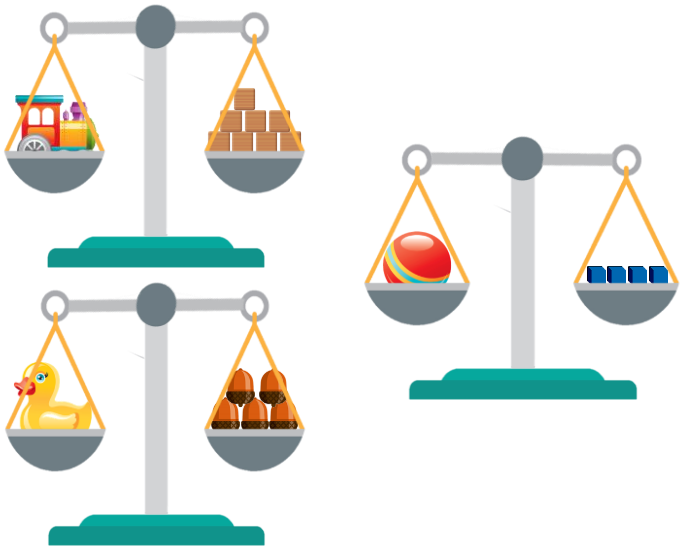

Complete the sentences to match the scales.

The train weighs ☐ blocks.

The duck weighs ☐ acorns.

The ball weighs ☐ cubes.

2.

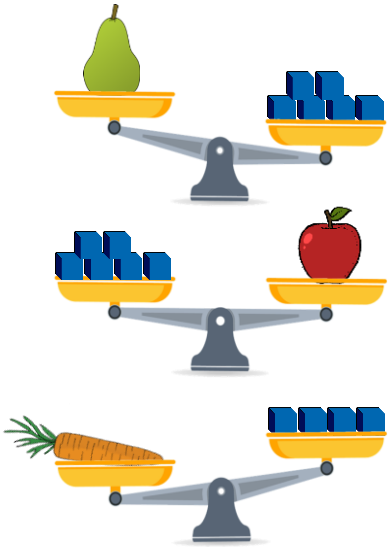

Put an 'X' next to the correct sentence.

A. The apple weighs 7 cubes. ☐

B. The carrot is lighter than 4 cubes. ☐

C. The pear weighs less than 6 cubes. ☐

3.

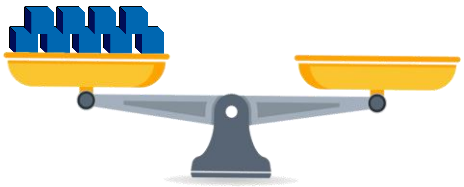

Which two items would balance the scales?

3 cubes	4 cubes	5 cubes	6 cubes	7 cubes
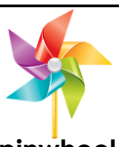 pinwheel	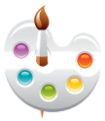 paint	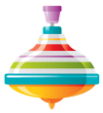 spinning top	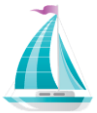 boat	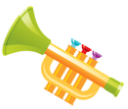 trumpet

Find two possibilities.

© Classroom Secrets Limited 2020

Monday – Writing Challenge

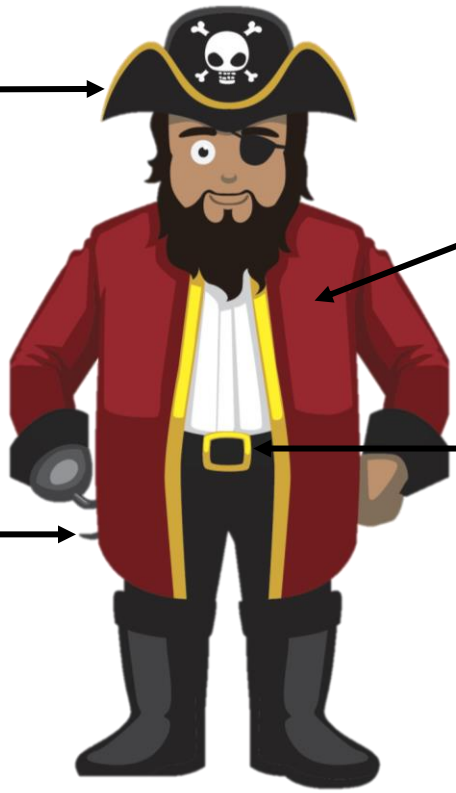

Complete the words about this pirate. Use the sound buttons to help you.

h ___ ___

c ___ ___

b ___ ___ ___

h ___ ___

Write a sentence or more about the pirate. Use your completed words to help you.

_____

_____

_____

_____

© Classroom Secrets Limited 2020

Tuesday – Introduce Capacity

1.

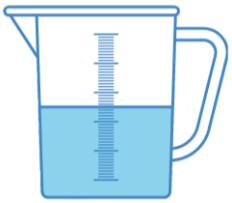

Circle the correct statement below.

nearly empty | nearly full | half full

2. Zara needs a cup that is full.

A. 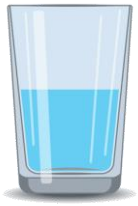

B. 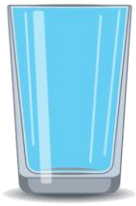

Which cup should she choose?

3. Put an 'X' next to the correct statement.

A. 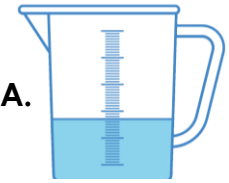

B. 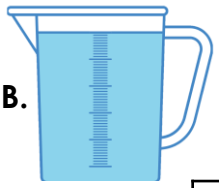

1. B has a greater volume than A. ☐

2. The jugs have an equal volume. ☐

4. Choose the correct word card to complete the statement.

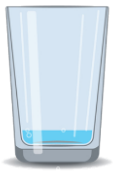

is _____

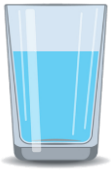

greater than | less than

5.

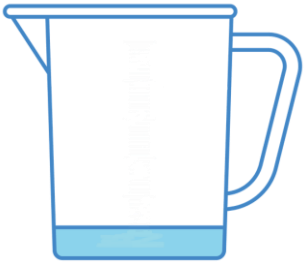

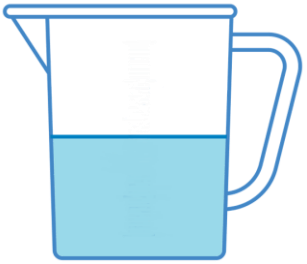

Match each jug to the correct label.

half full | nearly empty

6. Jack says,

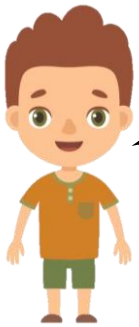

The jug is nearly full.

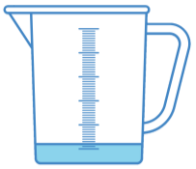

Is he correct? Explain your answer.

7.

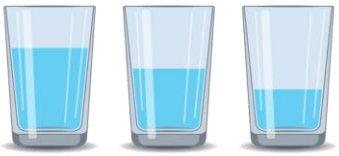

Complete the sentences below.

A. B. C.

1. Cup ☐ has the greatest volume.

2. B has a greater volume than ☐.

3. Cup ☐ is half full.

© Classroom Secrets Limited 2020

Visit kids.classroomsecrets.co.uk for online games to support learning.

Join our Group: Coronavirus Home Learning Support for Teachers and Parents

Tuesday – Commands with Exclamations

1. Tick the commands below.

A. Do you like it? ☐

B. Be careful! ☐

C. Stand up! ☐

2. Sort the sentences below.

Command	Not a command

A. He is asleep.

B. Sit still!

3.

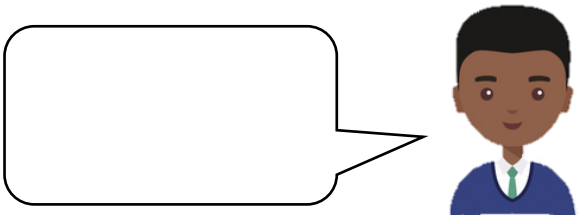

Use the word bank to write a command with an exclamation mark.

on Sit ! chair your

4. Change the sentence below into a command with an exclamation mark.

Please get me a drink.

_____

5.

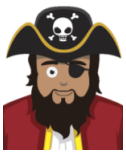

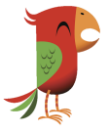

The pirate captain has a list of jobs for his crew to do. Write a command for each job. Use an exclamation mark (!) at the end of each command.

feed

_____

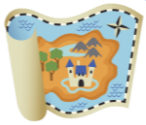

draw

_____

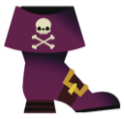

clean

_____

Classroom secrets KIDS
© Classroom Secrets Limited 2020
Visit kids.classroomsecrets.co.uk for online games to support learning.
Join our Group: Coronavirus Home Learning Support for Teachers and Parents

Wednesday – Measure Capacity

1.

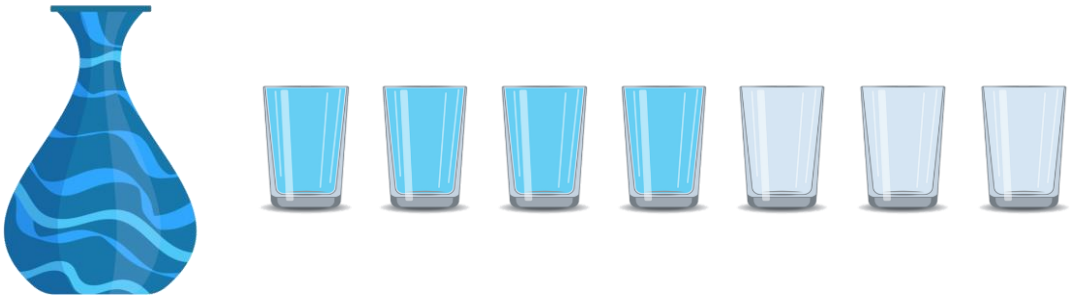

Sally emptied the water from the vase into the glasses. The vase was full.

Complete the sentence.

The capacity of the vase is ☐ glasses.

2.

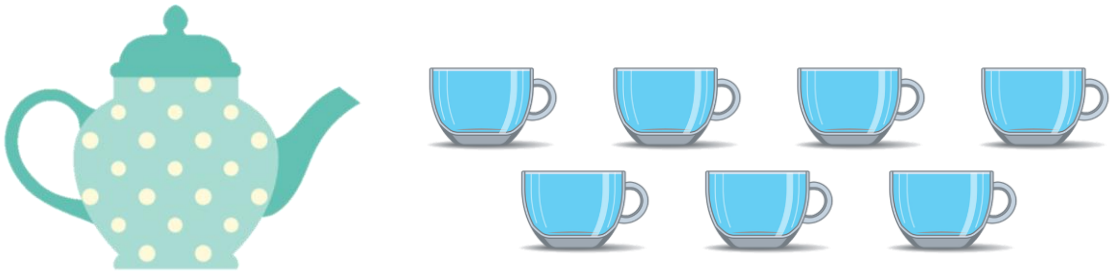

Sam emptied a full teapot into these cups.

Circle the correct capacity of the teapot.

A. The capacity of the teapot is 8 cups.	**B. The capacity of the teapot is 7 cups.**	**C. The capacity of the teapot is 5 cups.**

3. One bucket holds two jugs of water.

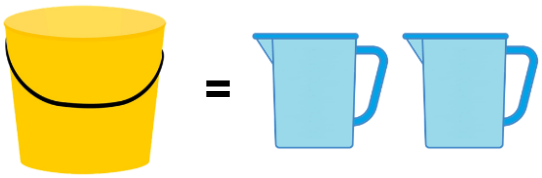

What is the capacity of five buckets?

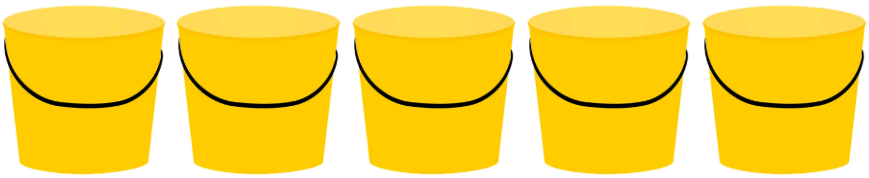

= ☐

© Classroom Secrets Limited 2020

Wednesday – Recognising ‘-ing’, ‘-ed’, ‘-er’

1. Underline the words with the suffix ‘ing’, ‘ed’ or ‘er’.

shout	helper
look	shouted
looking	help

3. Choose the correct words to complete the sentence.

The pirate was _____ as he _____ the deck of the ship.

singing	cleaned
cleaning	singer

2. Circle the words with a suffix in the sentence below.

They looked at the map and then walked across the sand.

4. Pirate Sam has been adding suffixes to words. Is he correct?

reader
reading
readed

Explain how you know.

5. Write a sentence to tell the captain what job each pirate has done.

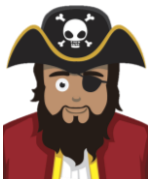

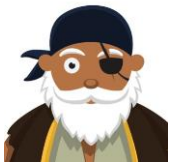

cleaned _____

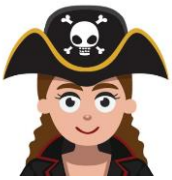

cooked _____

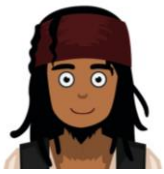

helped _____

© Classroom Secrets Limited 2020

Thursday – Weight and Mass Problem Solving

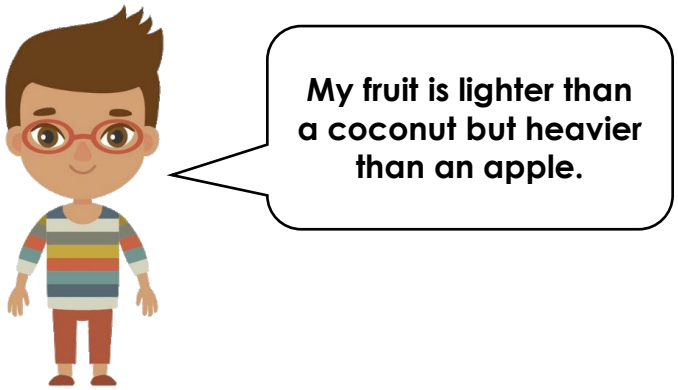

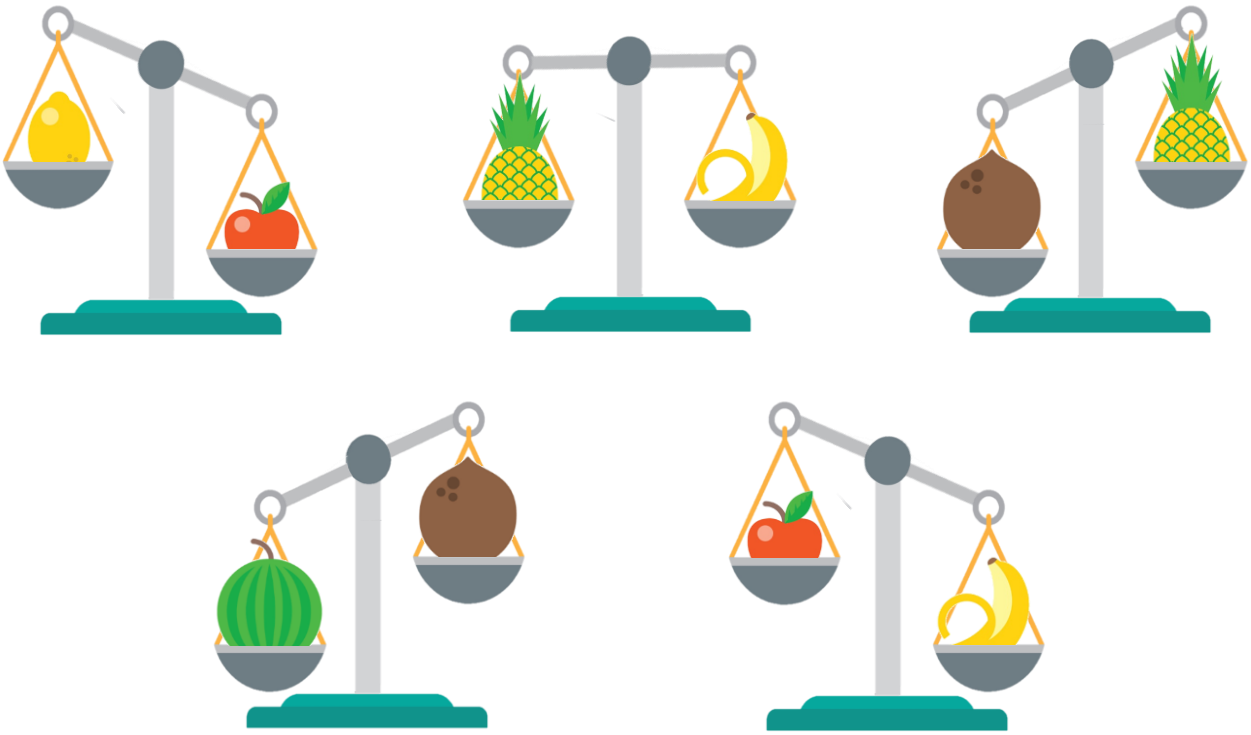

Joseph is using scales to weigh fruit. He describes a fruit to his friend.

Use the scales to explore which fruit Joseph could be describing. Find 2 possible answers.

Joseph is describing the _____ **or the** _____ **.**

Thursday – Exclamation or Full Stop?

1. Circle the sentence that needs an exclamation mark.

A. Look, a map

B. The parrot sat in a tree

3. Use the word bank to write a sentence with an exclamation mark.

can	I	see
gold	.	!

_____

2. Complete with an exclamation mark or a full stop.

A. We looked at the map ☐

B. We are lost ☐

C. Oh no ☐

4.

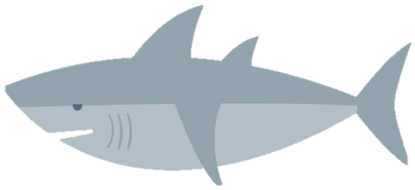

Complete the sentence below using the correct punctuation.

Look _____

5. The children can see a pirate ship. Write a sentence using an exclamation mark (!) for each child.

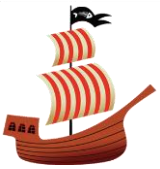

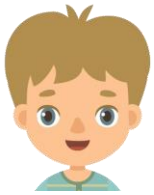

_____

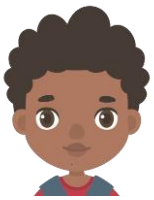

_____

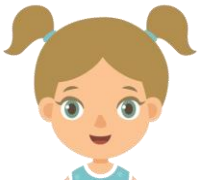

_____

© Classroom Secrets Limited 2020

Friday – Using '-ly'

1. Circle the words which could become adverbs when adding –ly.

sad run

cup quick

2. Tick the sentence which uses an adverb correctly.

The kind slowly girl helped me. ☐

The snail moved slowly. ☐

3. Which word is not an adverb?

badly sadly

strongly

bookly quietly

4. Choose an adjective that you can turn into an adverb by adding –ly.

green quick big

_____

5.

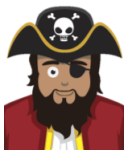

The captain is writing pirate rules for his crew. Tell the crew how to do each action by adding adverbs ending in –ly. The first one is done for you.

1. Growl at other sailors loudly.
2. Fight other pirates _____.
3. Fire the canon _____.
4. Drop the anchor _____.

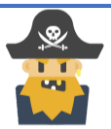

growl loud

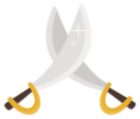

fight brave

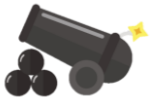

fire quick

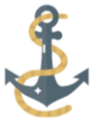

drop quiet

© Classroom Secrets Limited 2020