Thank you for choosing to download this teaching resource from Clickteaching. We hope you will find it useful in supporting your classroom teaching

We use standard fonts for our resources to make sure that they are viewable on all devices and easier to edit and adapt. If you would like an editable version of this activity then please contact our support team so that we can assist further.

You can use this teaching resource for your own private study and work in the classroom.

You cannot use this teaching resource for commercial purposes. We request that it is not shared with others by uploading to a network or website without seeking our written permission. Please do not share this teaching resource with others by email or any other means.

If you have questions about this teaching resource or the copyright terms please contact us by email to support@clickteaching.com

Downloaded from www.clickteaching.com © Copyright to Clickteaching

Name _____ **Date** _____

What Times S

I can show times to quarter past and to on a clock face

quarter past five 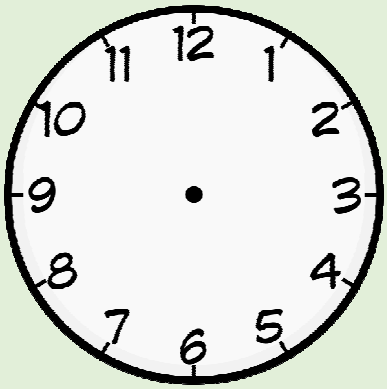	quarter to four 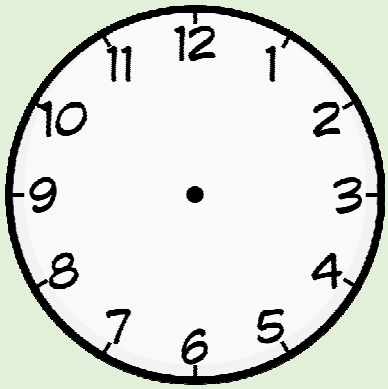	quarter past eleven 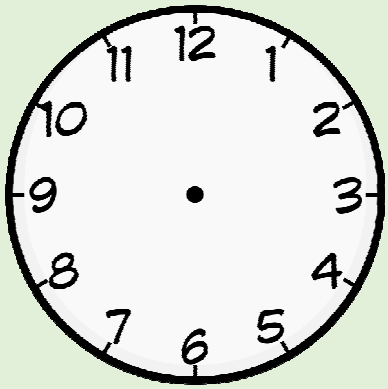
quarter to six 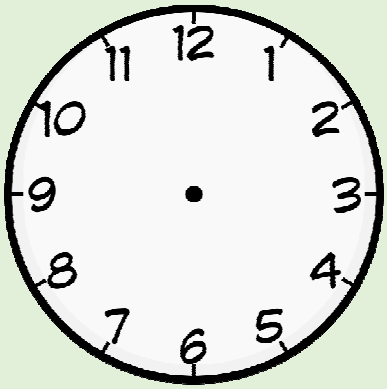	quarter past seven 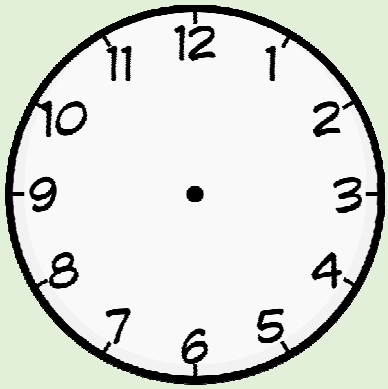	quarter to twelve 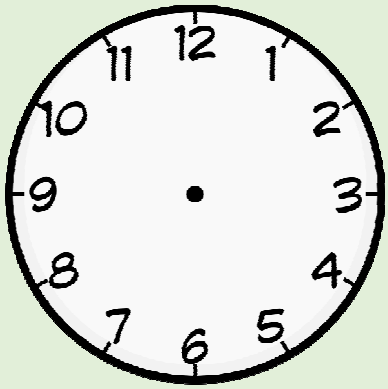
quarter past one 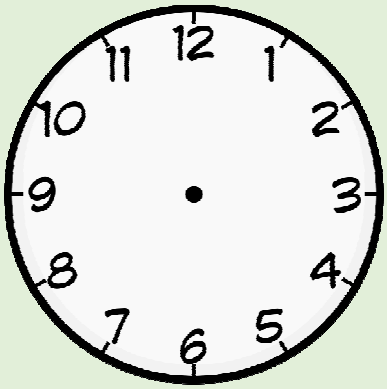	quarter to two 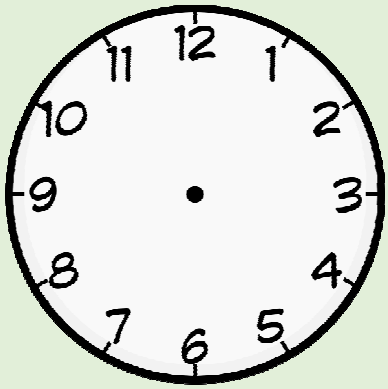	quarter past eight 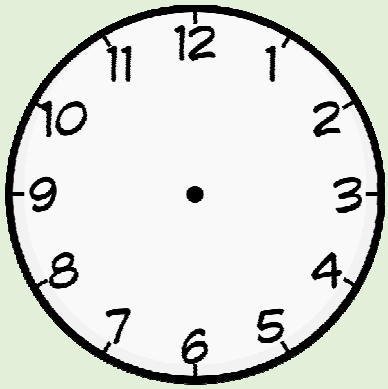

Downloaded from www.clickteaching.com © Copyright to Clickteaching