Lines of Symmetry

Name: _____ Date: _____

Draw as many lines of symmetry as you can.

1.

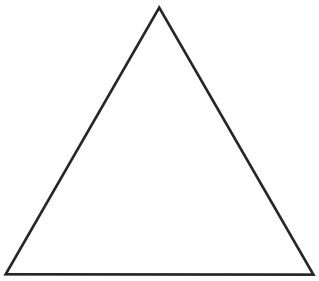

How many lines of symmetry?

_____

2.

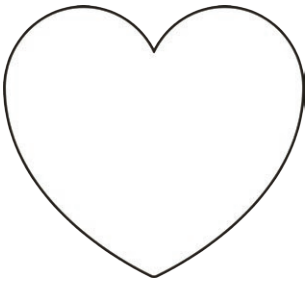

How many lines of symmetry?

_____

3.

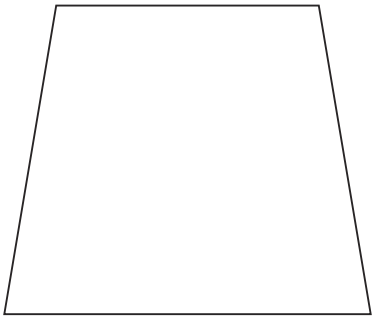

How many lines of symmetry?

_____

4.

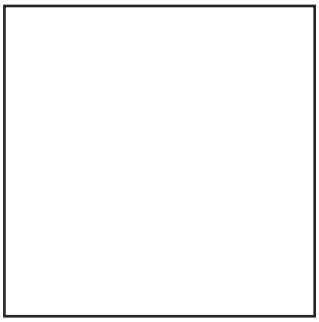

How many lines of symmetry?

_____

5.

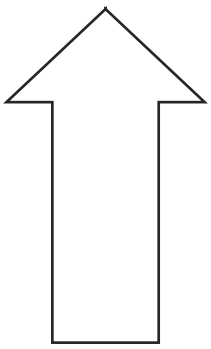

How many lines of symmetry?

_____

visit twinkl.com

Lines of Symmetry

Answers

1. 3 lines of symmetry
2. 1 line of symmetry
3. 1 line of symmetry
4. 4 lines of symmetry
5. 1 line of symmetry

visit twinkl.com

Lines of Symmetry

Name: _____ Date: _____

Draw as many lines of symmetry as you can.

1.

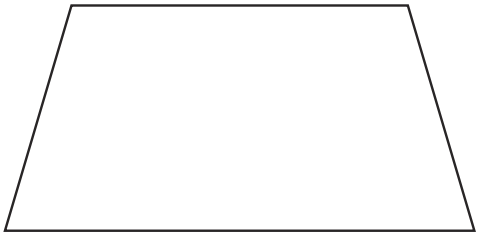

How many lines of symmetry?

_____

2.

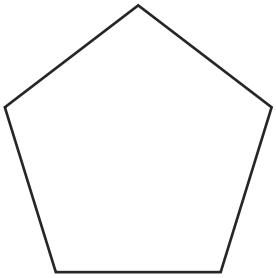

How many lines of symmetry?

_____

3.

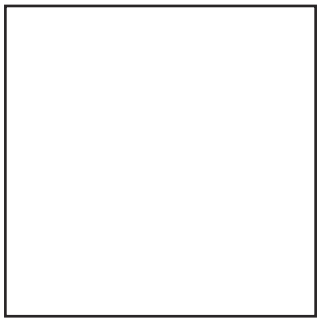

How many lines of symmetry?

_____

4.

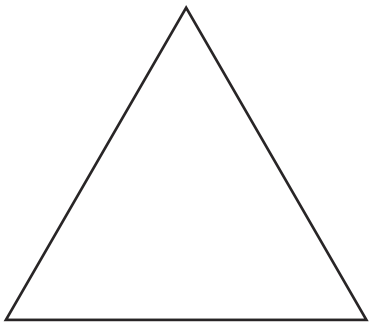

How many lines of symmetry?

_____

5.

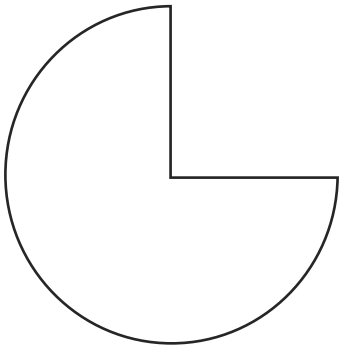

How many lines of symmetry?

_____

6.

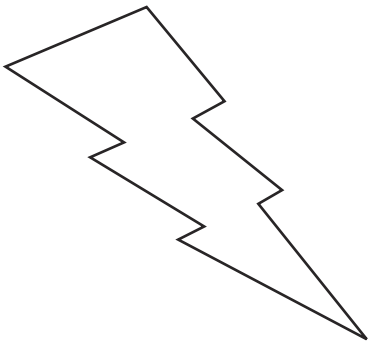

How many lines of symmetry?

_____

visit twinkl.com

Lines of Symmetry

Answers

1. 1 line of symmetry
2. 5 lines of symmetry
3. 4 lines of symmetry
4. 3 lines of symmetry
5. 1 line of symmetry
6. 0 lines of symmetry

visit twinkl.com

Lines of Symmetry

Name: _____ Date: _____

Draw as many lines of symmetry as you can.

1.

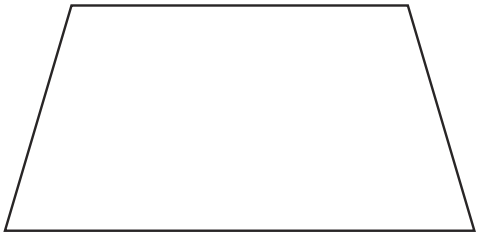

How many lines of symmetry?

_____

2.

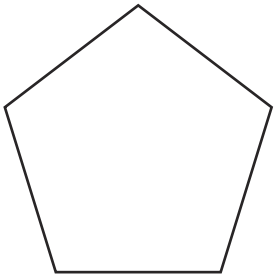

How many lines of symmetry?

_____

3.

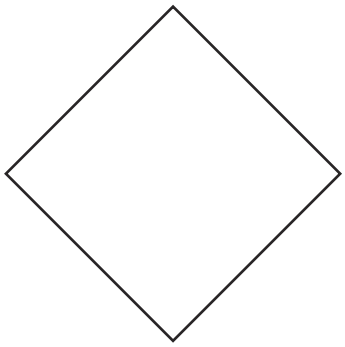

How many lines of symmetry?

_____

4.

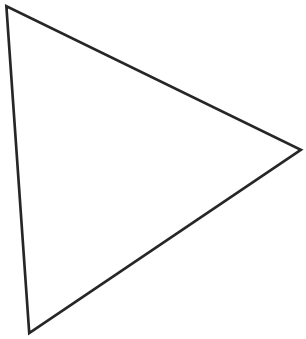

How many lines of symmetry?

_____

5.

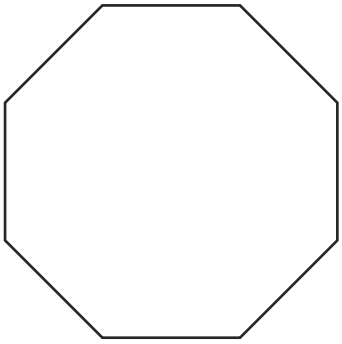

How many lines of symmetry?

_____

6.

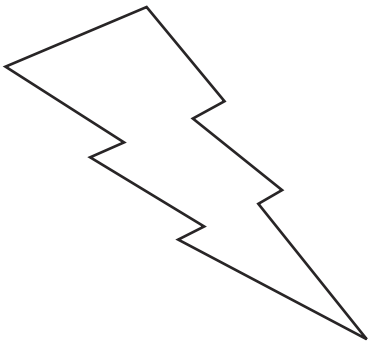

How many lines of symmetry?

_____

visit twinkl.com

Lines of Symmetry

Answers

1. 1 line of symmetry
2. 5 lines of symmetry
3. 4 lines of symmetry
4. 3 lines of symmetry
5. 8 lines of symmetry
6. 0 lines of symmetry

visit twinkl.com