

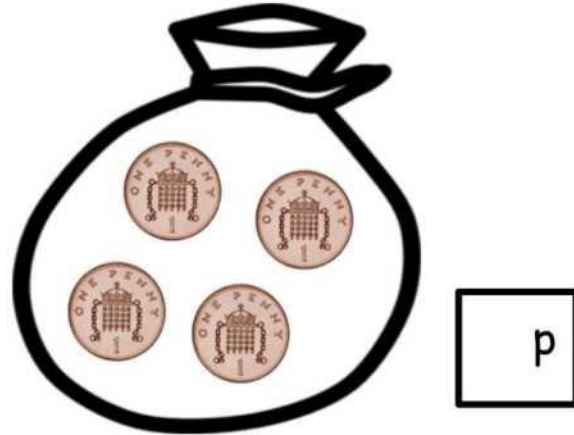





WALT: count the number of 1p coins in each bag

### Counting Pennies

Count how much money there is in each bag.



WALT: count the number of 1p coins in each bag

