Tell the Time: Writing the Time

Write the time that is **1 hour before** the time on each clock.

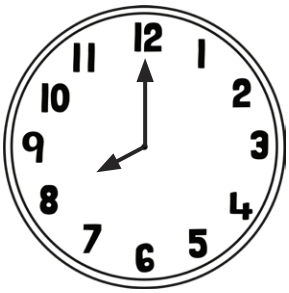

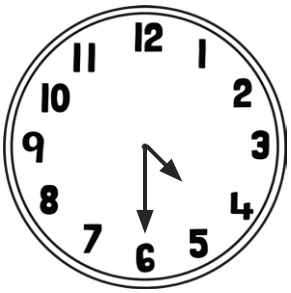

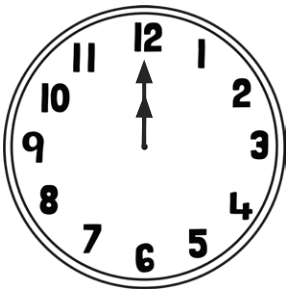

Write the time that is **1 hour after** the time on each clock.

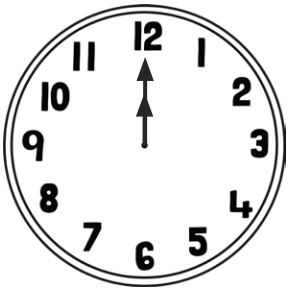

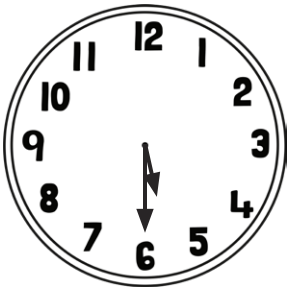

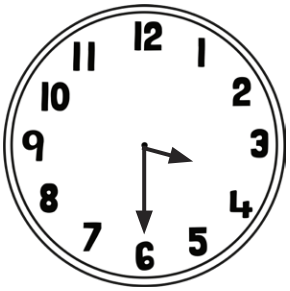

Write the time that is **2 hours before** the time on each clock.

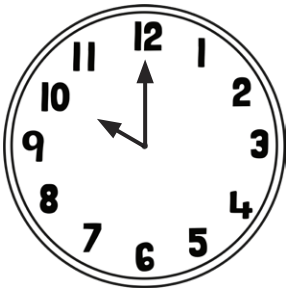

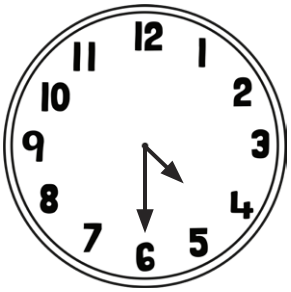

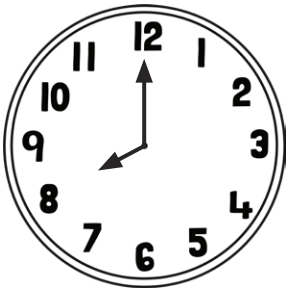

Write the time that is **2 hours after** the time on each clock.

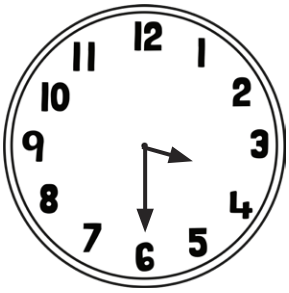

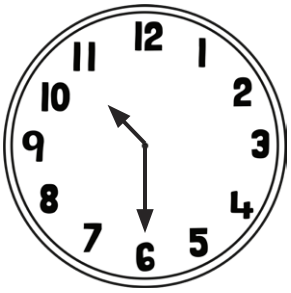

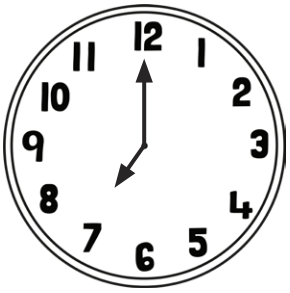

visit twinkl.com

Tell the Time: Drawing the Time

Draw the time on each clock that is **1 hour before** the given time.

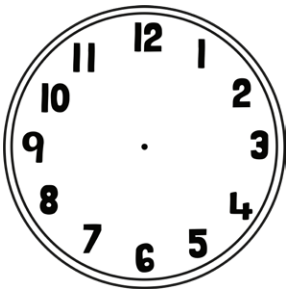

4 o'clock

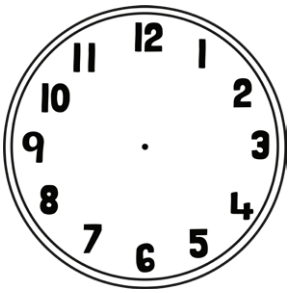

half past 1

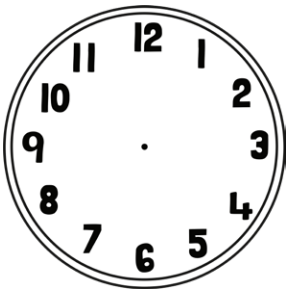

10 o'clock

Draw the time on each clock that is **1 hour after** the given time.

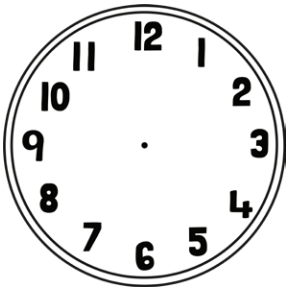

9 o'clock

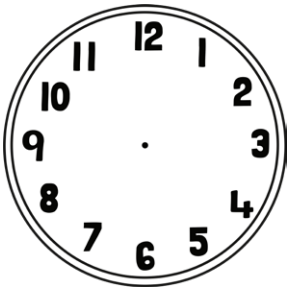

half past 2

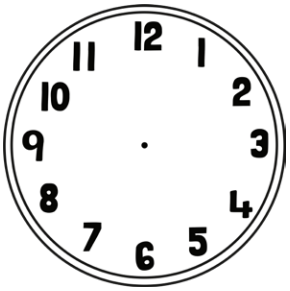

half past 11

Draw the time on each clock that is **2 hours before** the given time.

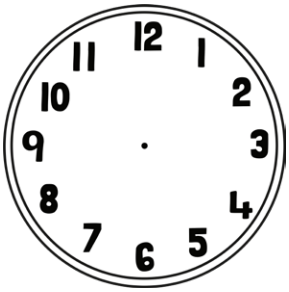

3 o'clock

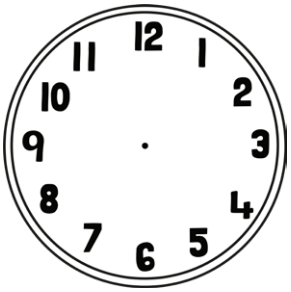

half past 12

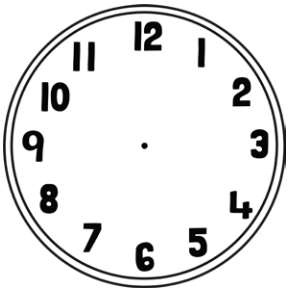

6 o'clock

Draw the time on each clock that is **2 hours after** the given time.

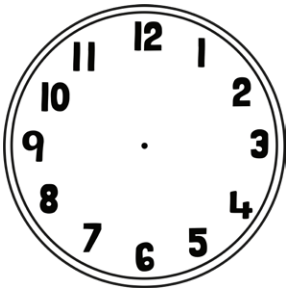

half past 7

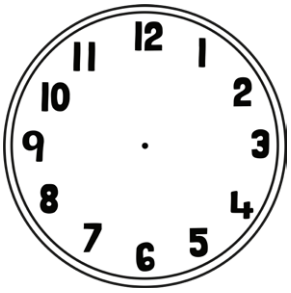

half past 5

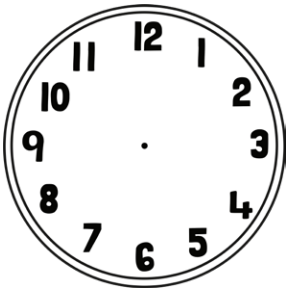

8 o'clock

visit twinkl.com

Writing the Time **Answers**

Write the time that is **1 hour before** the time on each clock.

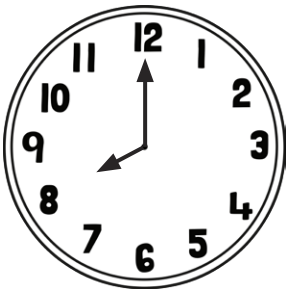

7 o'clock

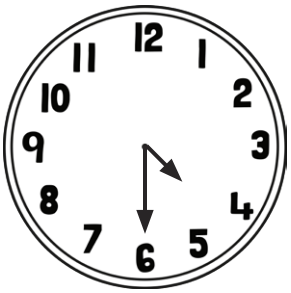

half past 3

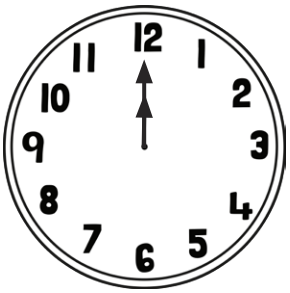

11 o'clock

Write the time that is **1 hour after** the time on each clock.

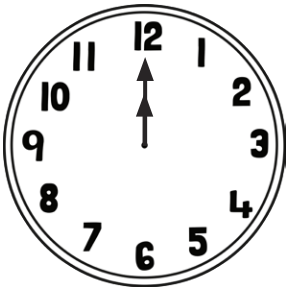

1 o'clock

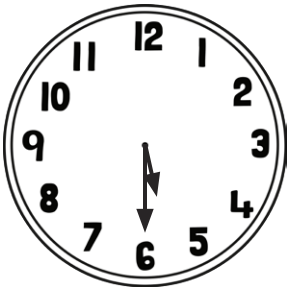

half past 6

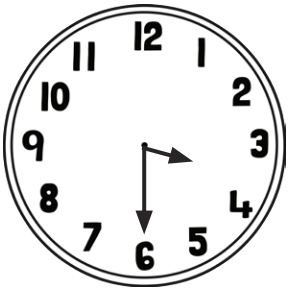

half past 4

Write the time that is **2 hours before** the time on each clock.

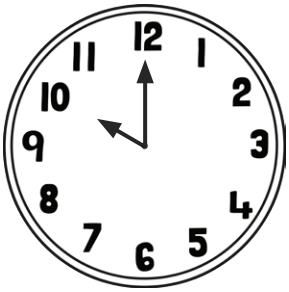

8 o'clock

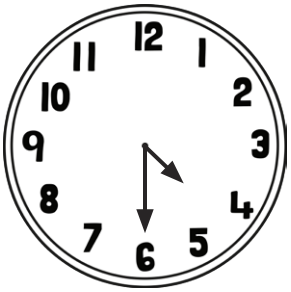

half past 2

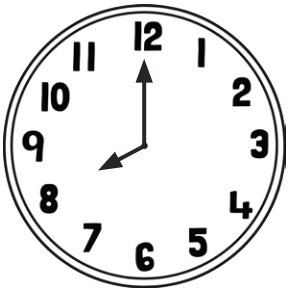

6 o'clock

Write the time that is **2 hours after** the time on each clock.

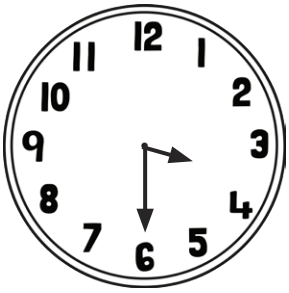

half past 5

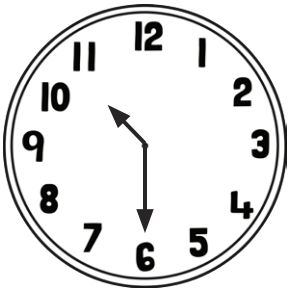

half past 12

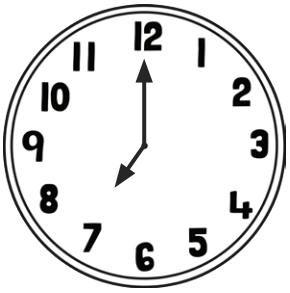

9 o'clock

Drawing the Time **Answers**

Draw the time on each clock that is **1 hour before** the given time.

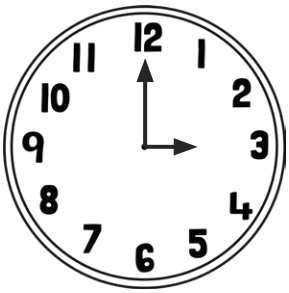

4 o'clock

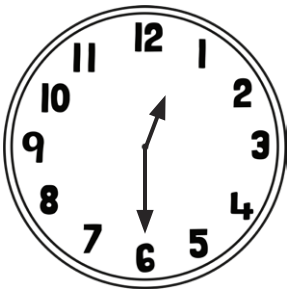

half past 1

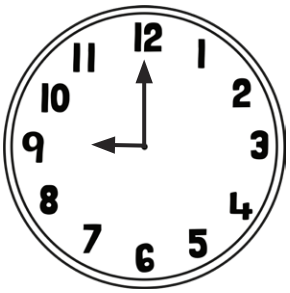

10 o'clock

Draw the time on each clock that is **1 hour after** the given time.

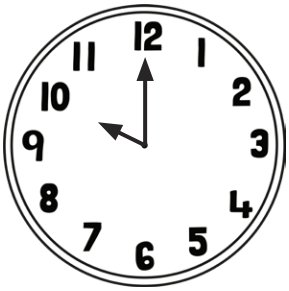

9 o'clock

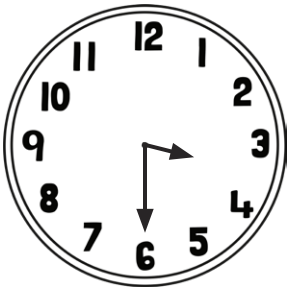

half past 2

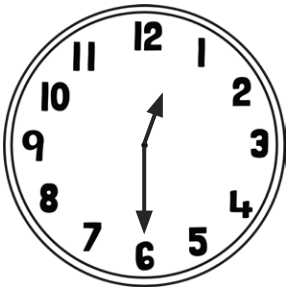

half past 11

Draw the time on each clock that is **2 hours before** the given time.

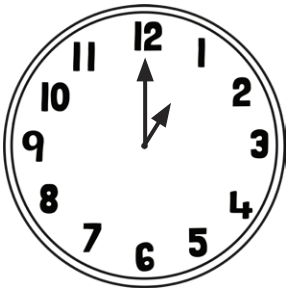

3 o'clock

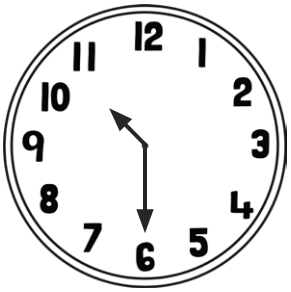

half past 12

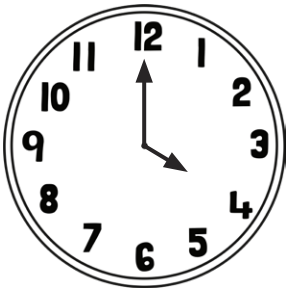

6 o'clock

Draw the time on each clock that is **2 hours after** the given time.

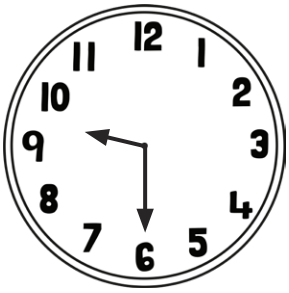

half past 7

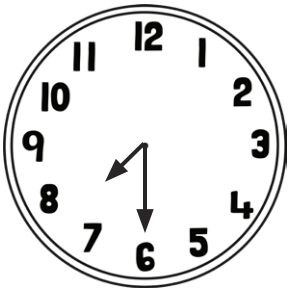

half past 5

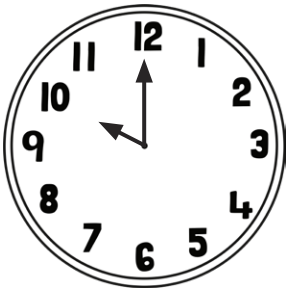

8 o'clock