Penguins and Polar Bears
Number Bonds of 10

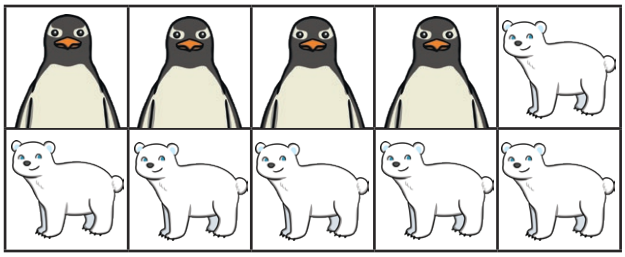

4 + ☐ = 10

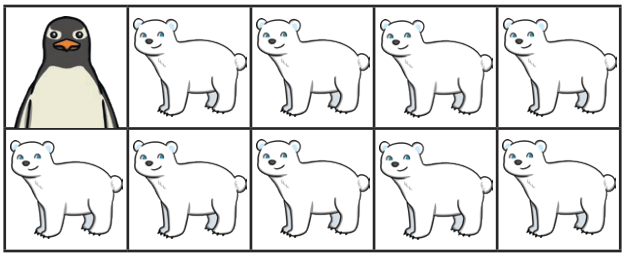

☐ + 9 = 10

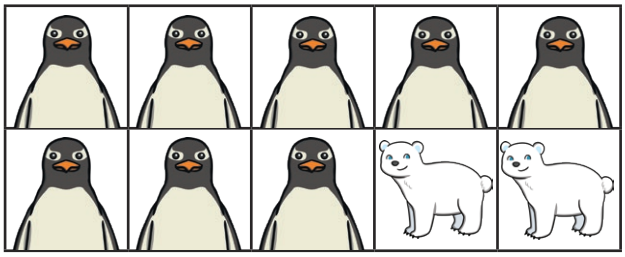

8 + ☐ = 10

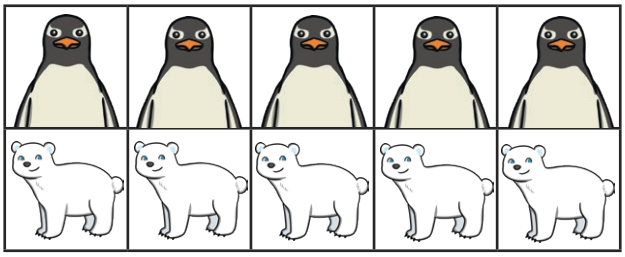

5 + ☐ = 10

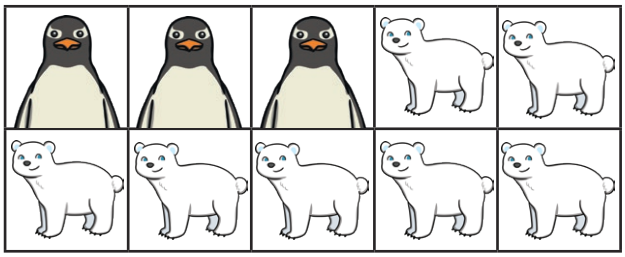

☐ + 7 = 10

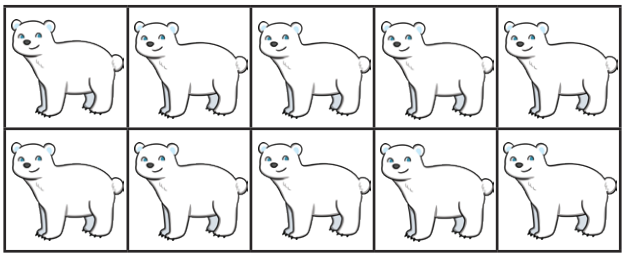

☐ + ☐ = 10

Can you create your own?

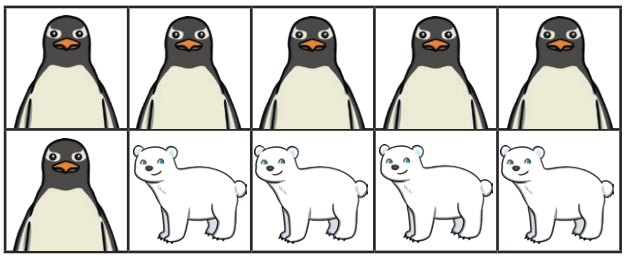

6 + ☐ = 10

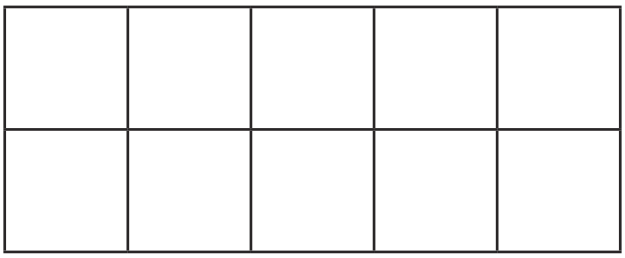

☐ + ☐ = 10

Penguins and Polar Bears
Number Bonds of 10 - **Answers**

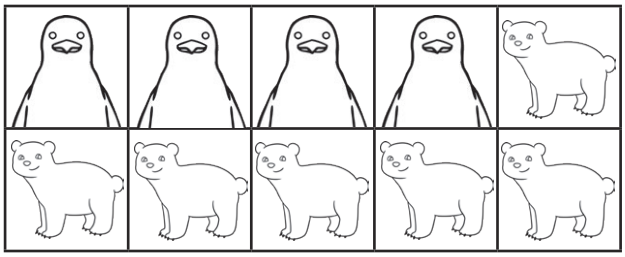

4 + **6** = 10

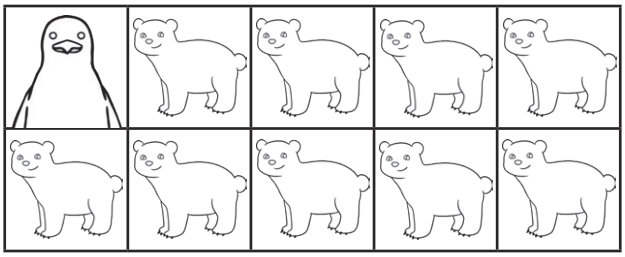

1 + 9 = 10

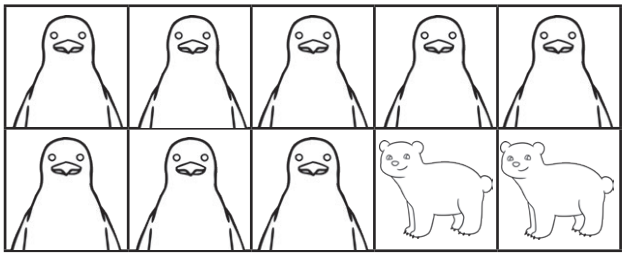

8 + **2** = 10

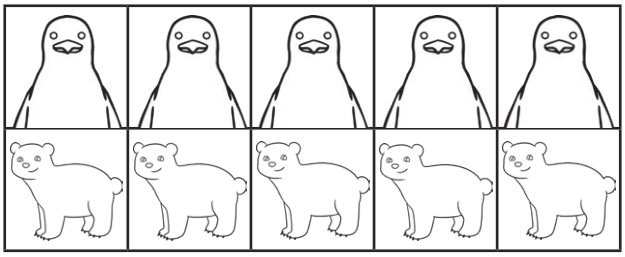

5 + **5** = 10

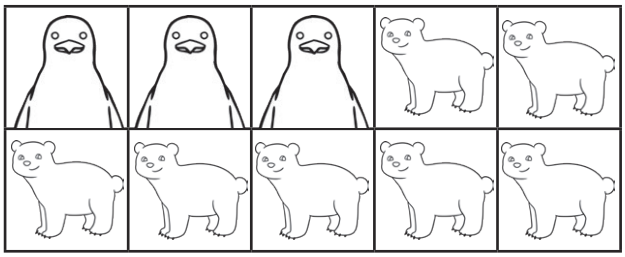

3

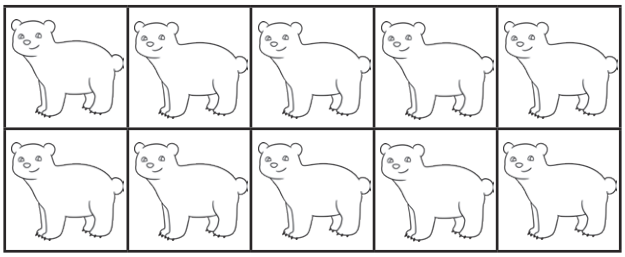

+ 7 = 10

0 + **10** = 10

Can you create your own?

Various possible answers

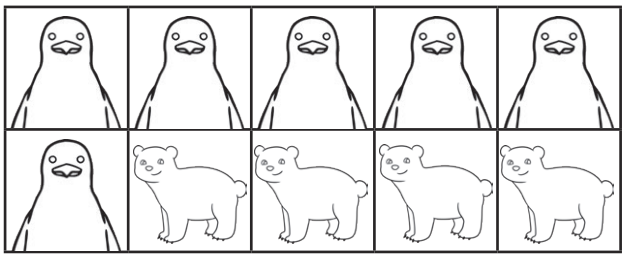

6 + **4** = 10