Sheep Subtraction!

1.

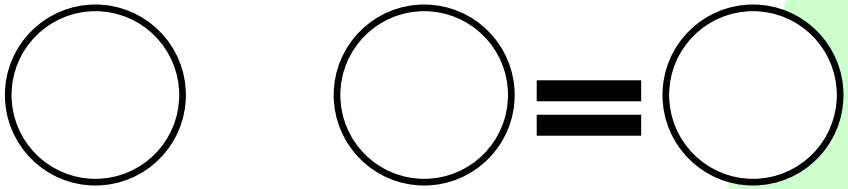

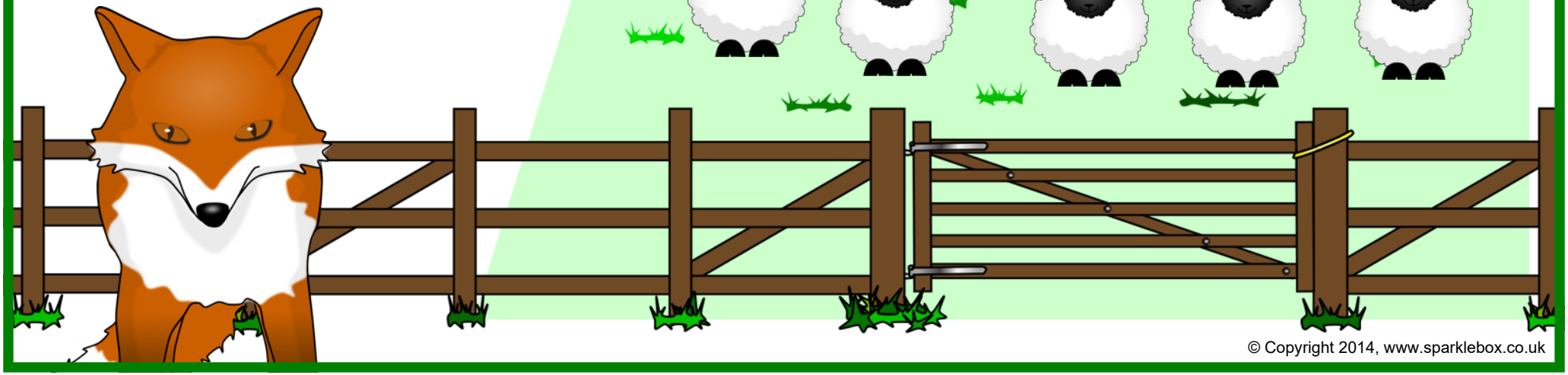

Roll a die to see how many sheep the fox chases away.

2. Put a line through the sheep the fox chases away.

3. Write the number sentence.

© Copyright 2014, www.sparklebox.co.uk

Sheep Subtraction!

1.

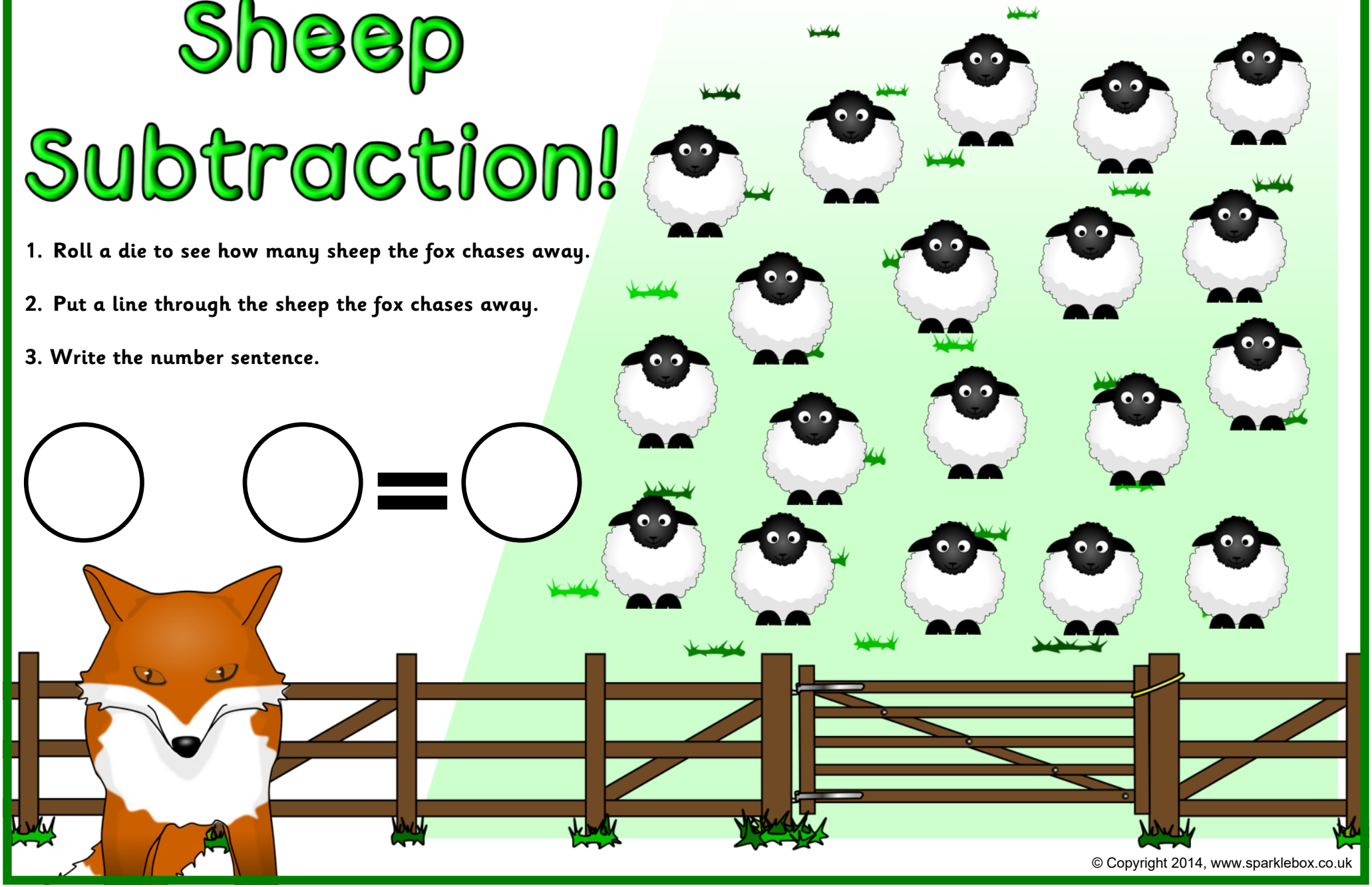

Roll a die to see how many sheep the fox chases away.

2. Put a line through the sheep the fox chases away.

3. Write the number sentence.

© Copyright 2014, www.sparklebox.co.uk

Sheep Subtraction!

1.

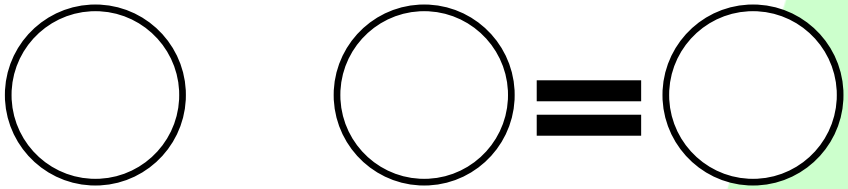

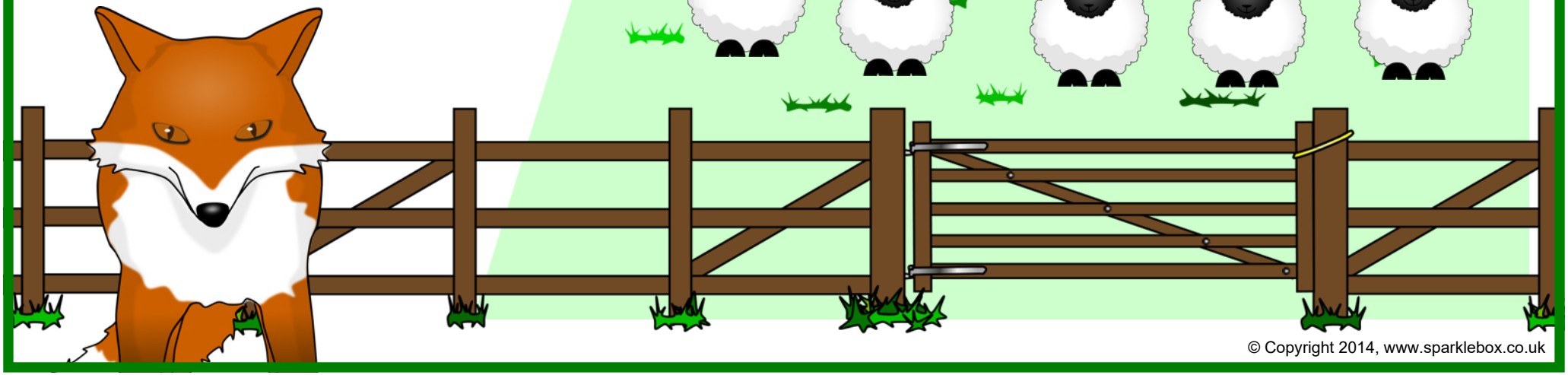

Roll a die to see how many sheep the fox chases away.

2. Put a line through the sheep the fox chases away.

3. Write the number sentence.

© Copyright 2014, www.sparklebox.co.uk

Sheep Subtraction!

1.

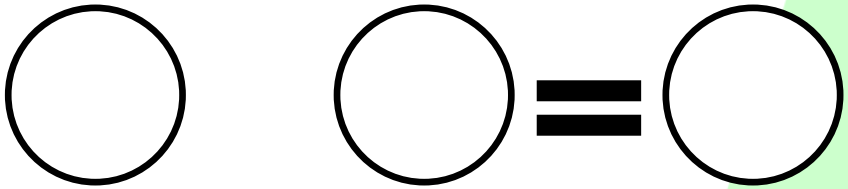

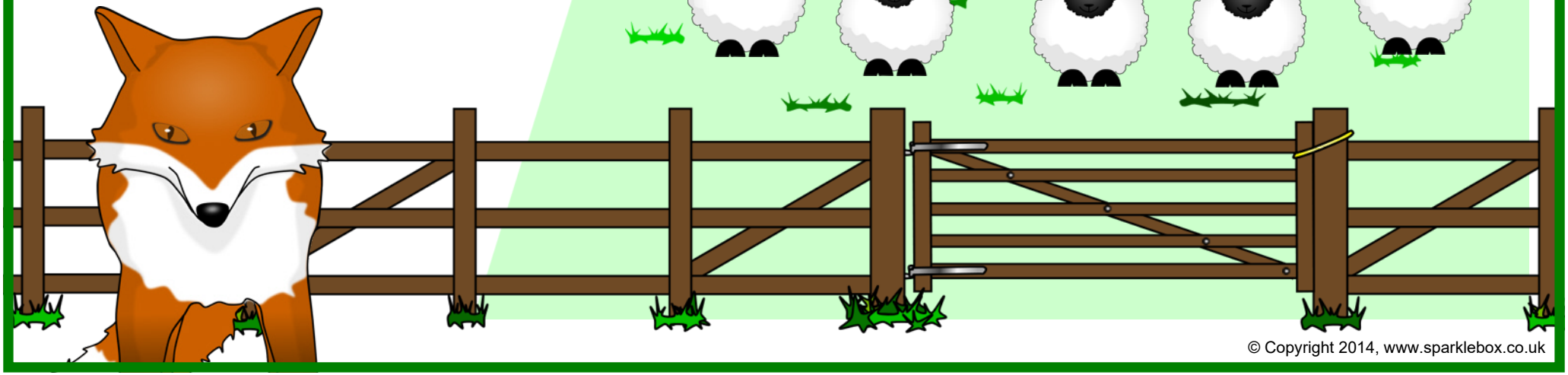

Roll a die to see how many sheep the fox chases away.
2. Put a line through the sheep the fox chases away.
3. Write the number sentence.

© Copyright 2014, www.sparklebox.co.uk

Sheep Subtraction!

1.

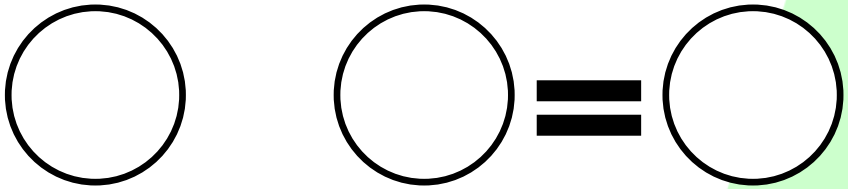

Roll a die to see how many sheep the fox chases away.
2.

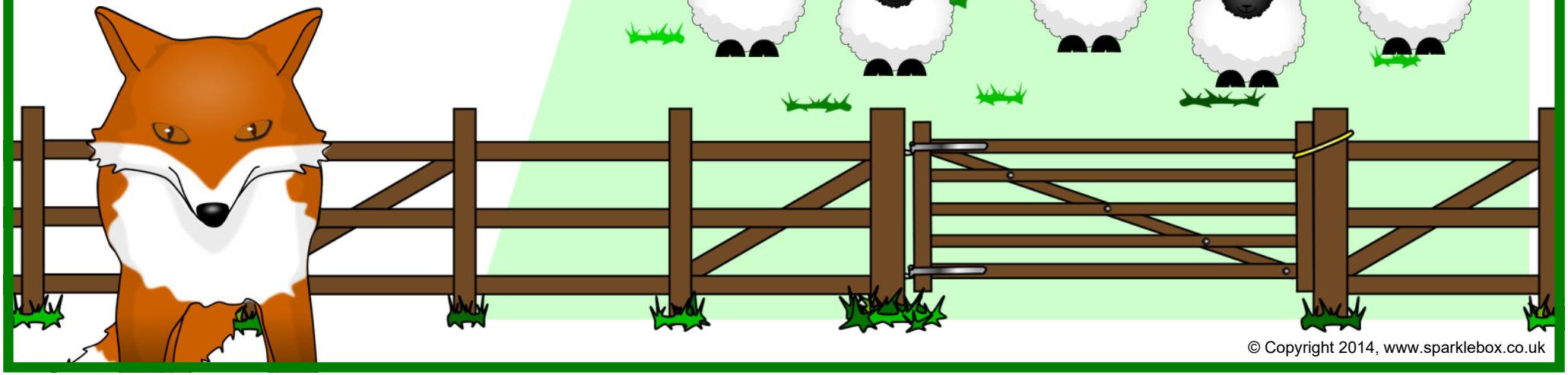

Put a line through the sheep the fox chases away.
3. Write the number sentence.

© Copyright 2014, www.sparklebox.co.uk

Sheep Subtraction!

1.

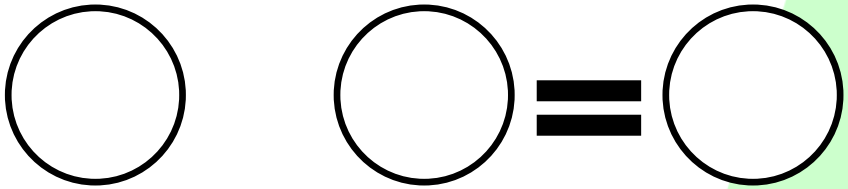

Roll a die to see how many sheep the fox chases away.
2.

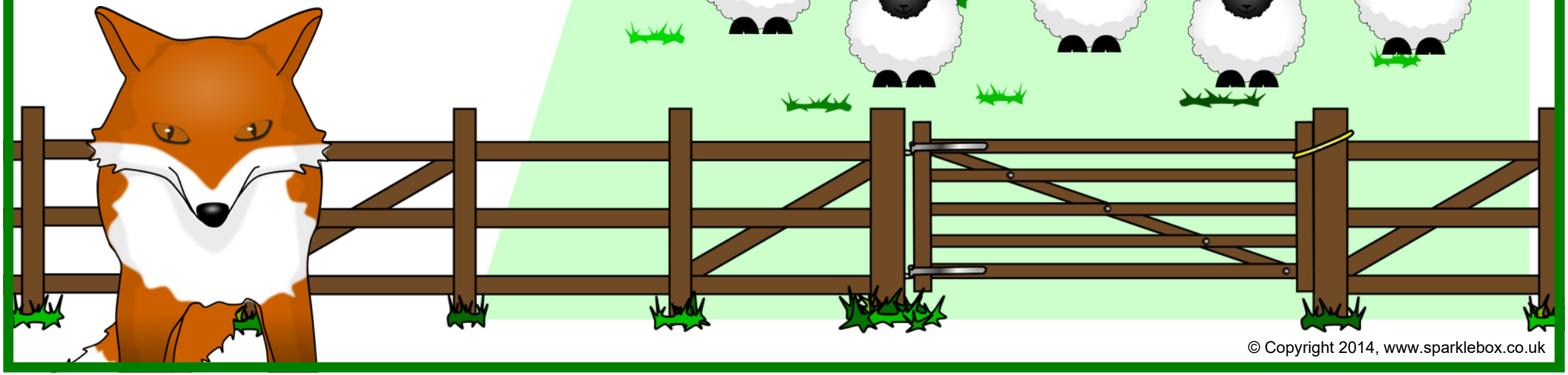

Put a line through the sheep the fox chases away.
3. Write the number sentence.

© Copyright 2014, www.sparklebox.co.uk

Sheep Subtraction!

1.

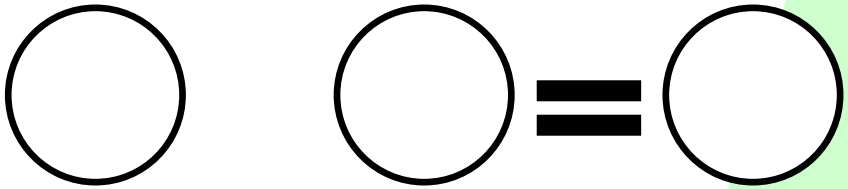

Roll a die to see how many sheep the fox chases away.
2.

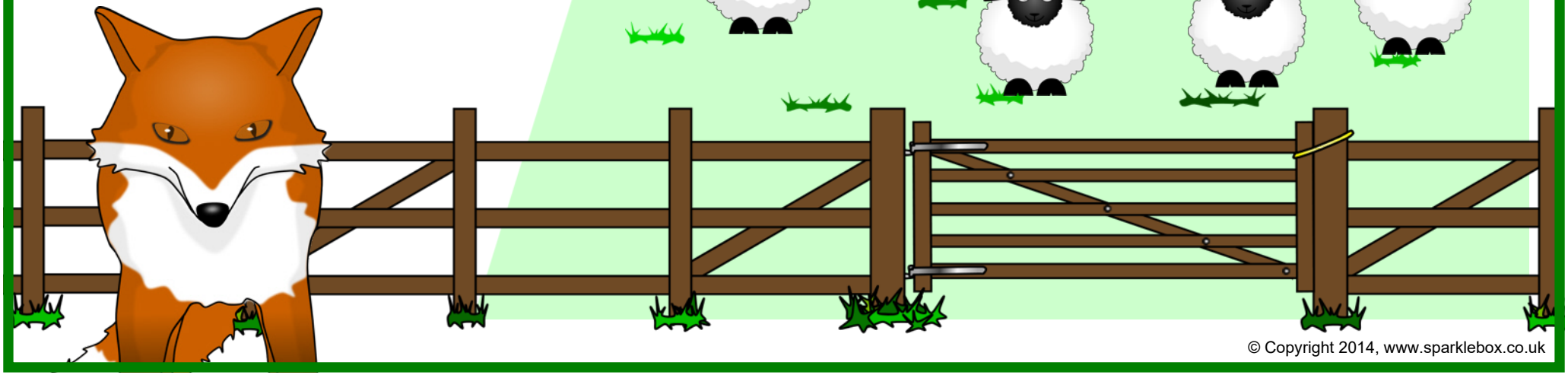

Put a line through the sheep the fox chases away.
3. Write the number sentence.

© Copyright 2014, www.sparklebox.co.uk

Sheep Subtraction!

1.

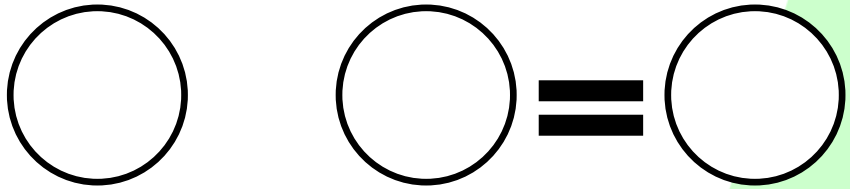

Roll a die to see how many sheep the fox chases away.
2.

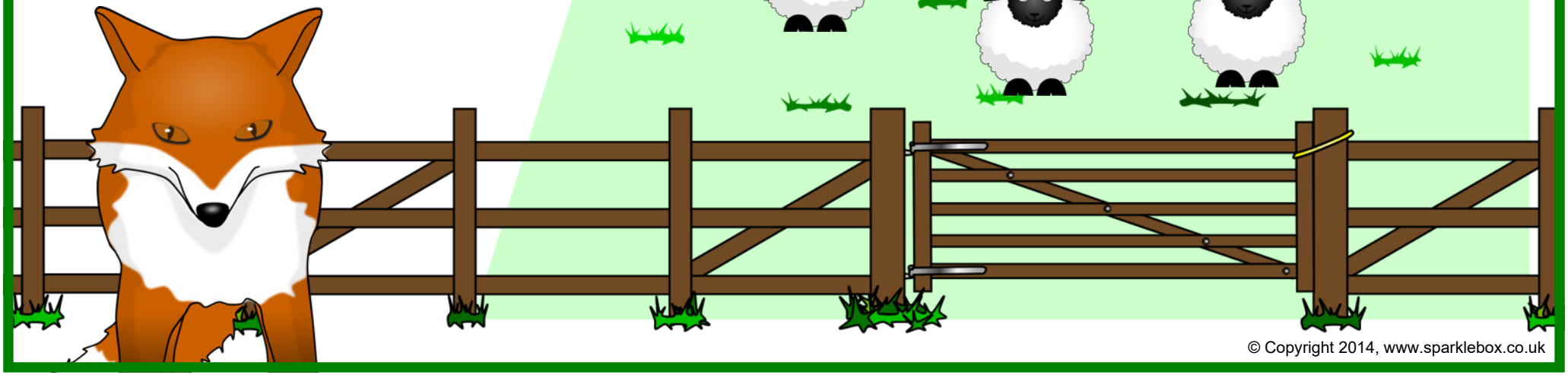

Put a line through the sheep the fox chases away.
3. Write the number sentence.

© Copyright 2014, www.sparklebox.co.uk

Sheep Subtraction!

1.

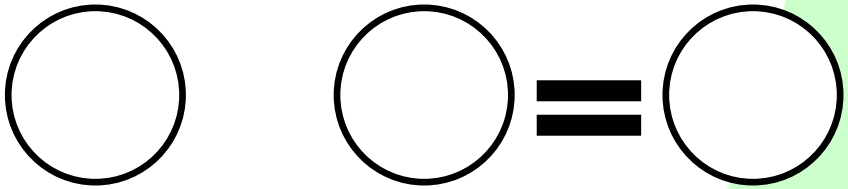

Roll a die to see how many sheep the fox chases away.
2.

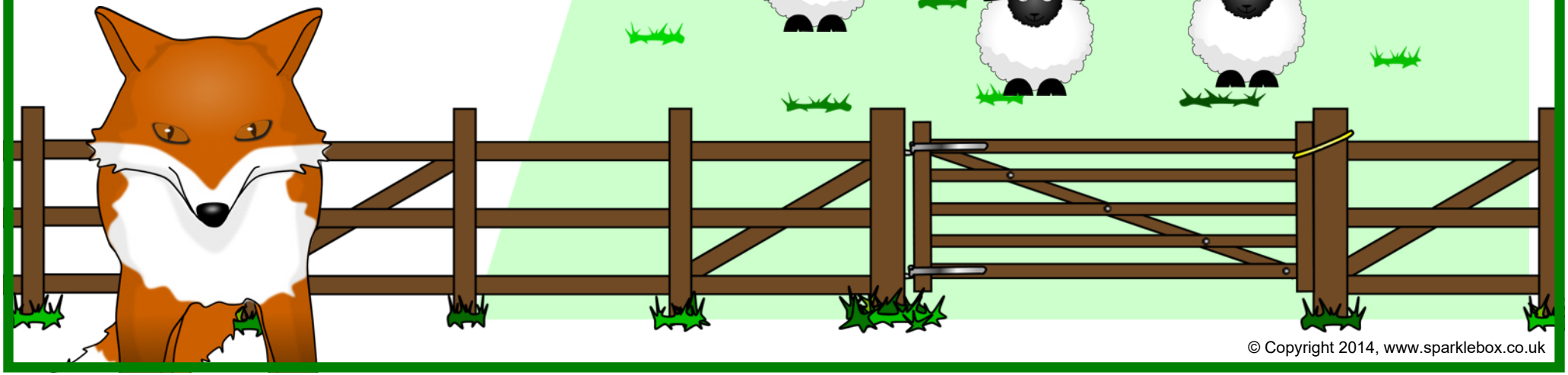

Put a line through the sheep the fox chases away.
3. Write the number sentence.

© Copyright 2014, www.sparklebox.co.uk

Sheep Subtraction!

1.

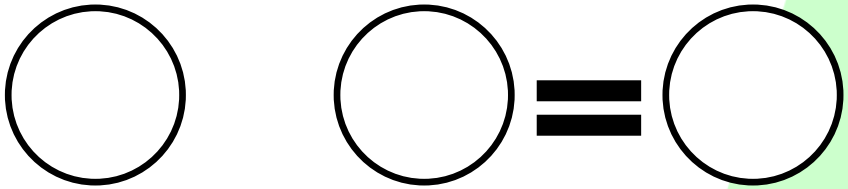

Roll a die to see how many sheep the fox chases away.
2.

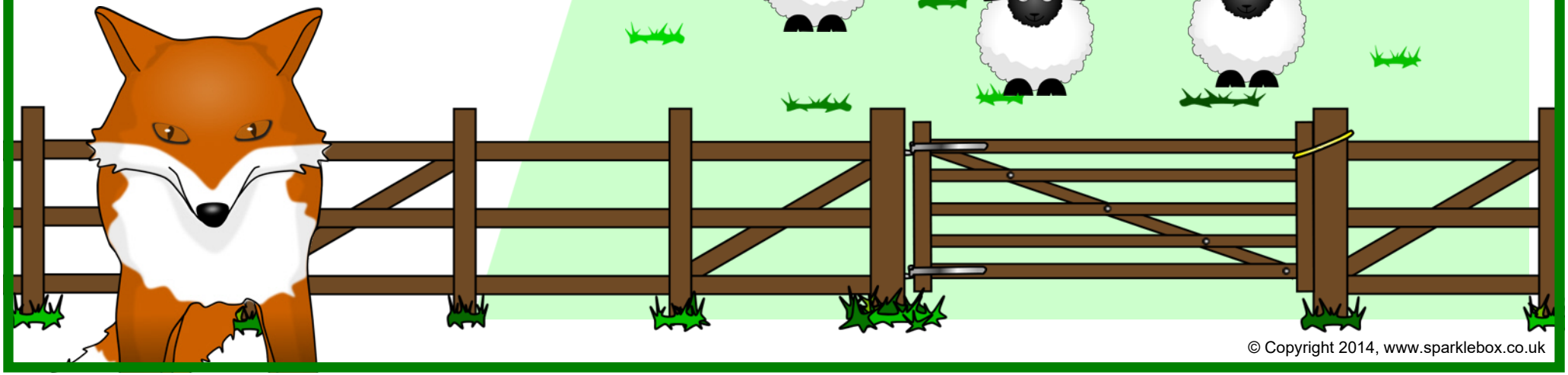

Put a line through the sheep the fox chases away.
3. Write the number sentence.

© Copyright 2014, www.sparklebox.co.uk

Sheep Subtraction!

1.

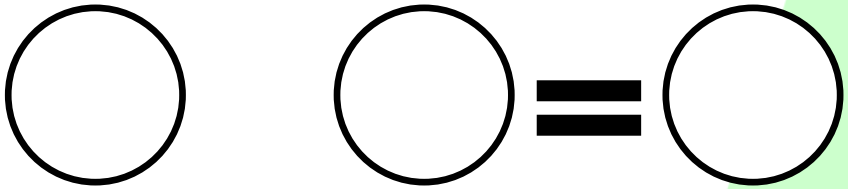

Roll a die to see how many sheep the fox chases away.

2.

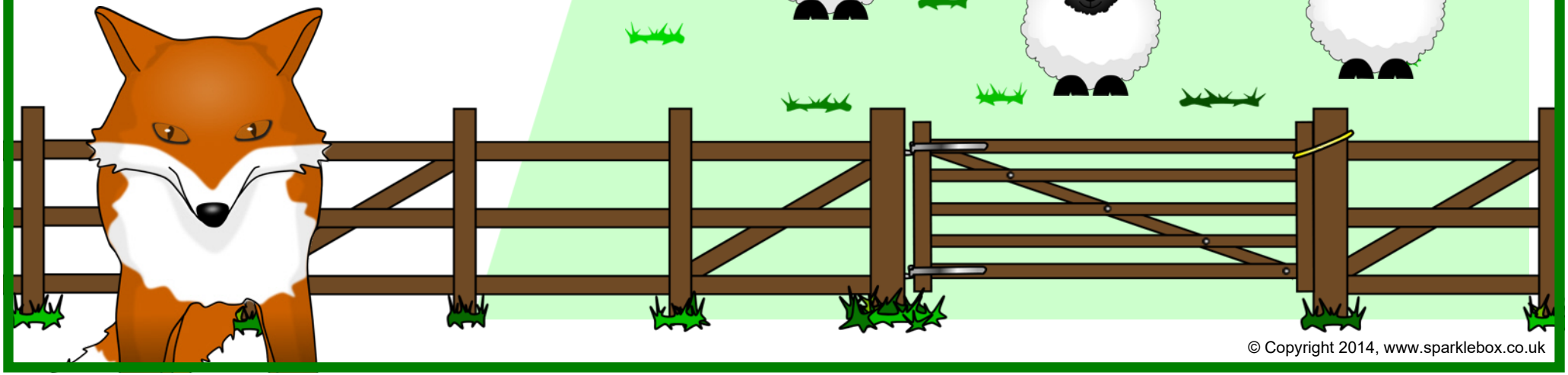

Put a line through the sheep the fox chases away.

3. Write the number sentence.

© Copyright 2014, www.sparklebox.co.uk

Sheep Subtraction!

1.

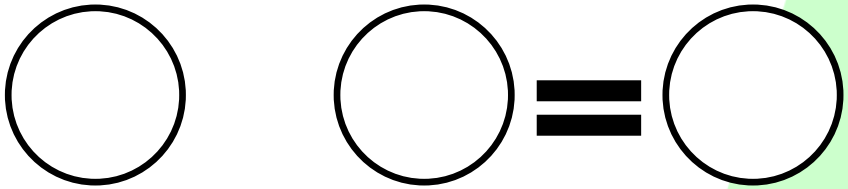

Roll a die to see how many sheep the fox chases away.
2.

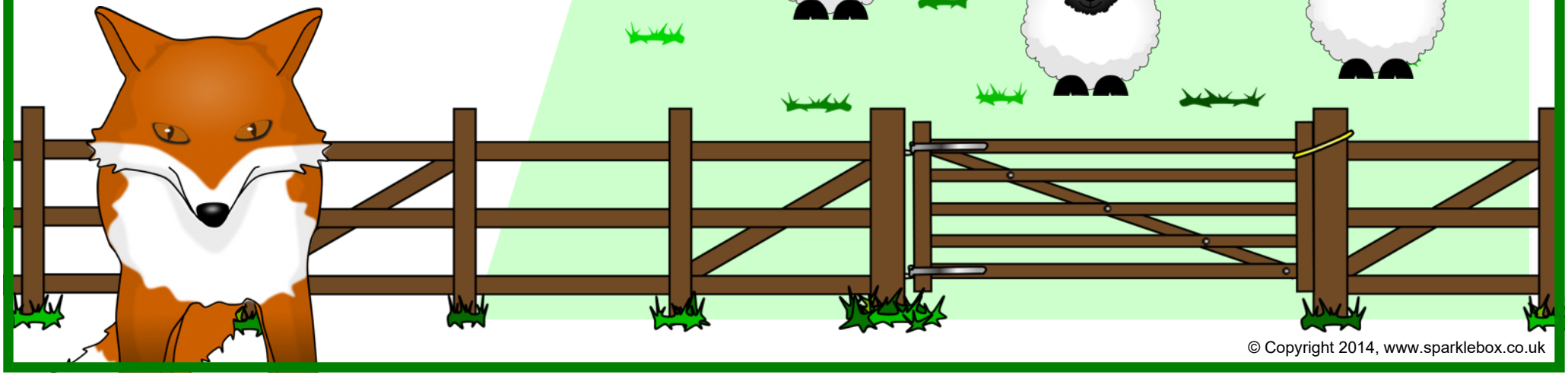

Put a line through the sheep the fox chases away.
3. Write the number sentence.

© Copyright 2014, www.sparklebox.co.uk

Sheep Subtraction!

1.

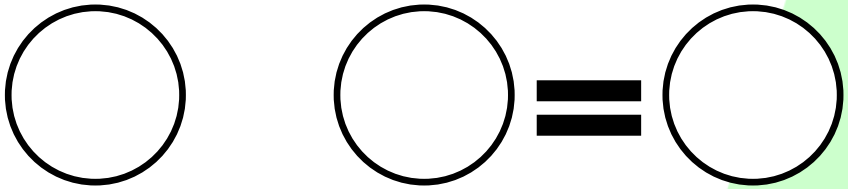

Roll a die to see how many sheep the fox chases away.
2.

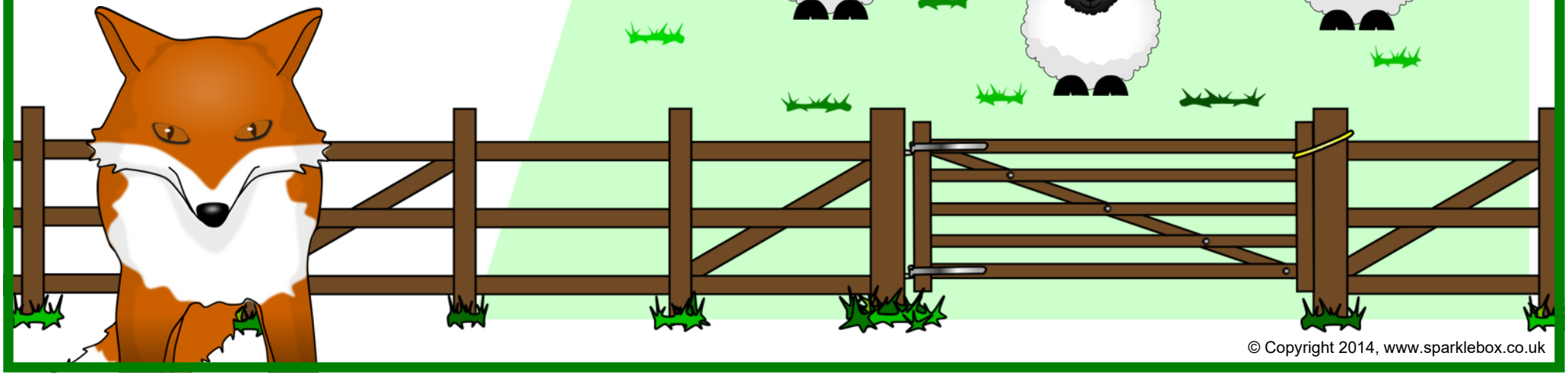

Put a line through the sheep the fox chases away.
3. Write the number sentence.

© Copyright 2014, www.sparklebox.co.uk

Sheep Subtraction!

1.

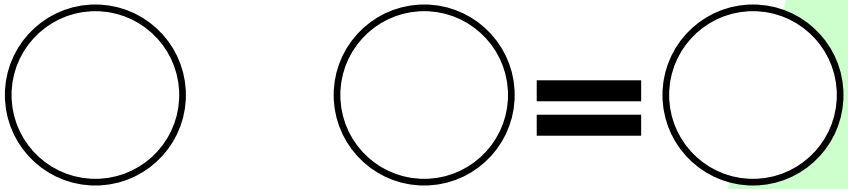

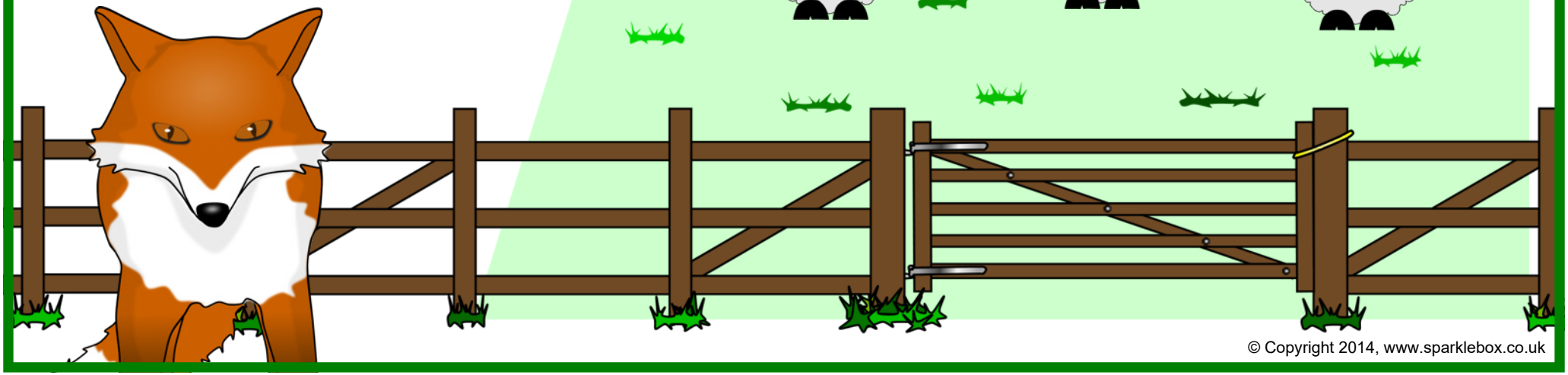

Roll a die to see how many sheep the fox chases away.
2. Put a line through the sheep the fox chases away.
3. Write the number sentence.

© Copyright 2014, www.sparklebox.co.uk

Sheep Subtraction!

1.

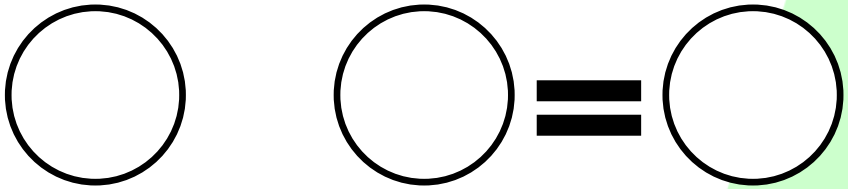

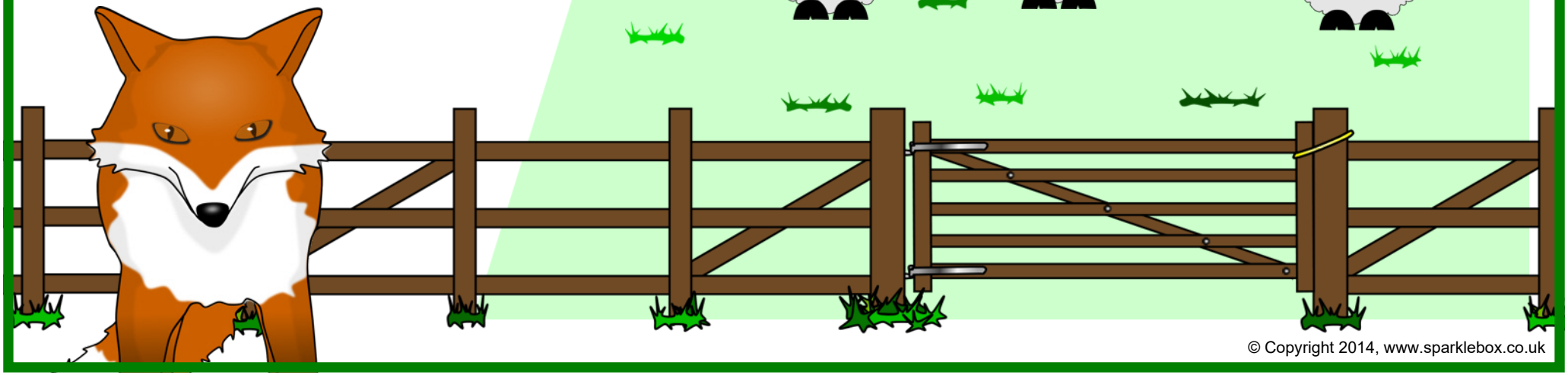

Roll a die to see how many sheep the fox chases away.
2. Put a line through the sheep the fox chases away.
3. Write the number sentence.

© Copyright 2014, www.sparklebox.co.uk