Ladybird Spot Addition

Add spots to the ladybirds to help finish the number sentences.

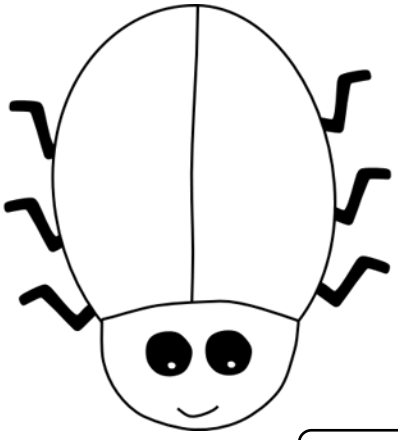

2 + 5 = ☐

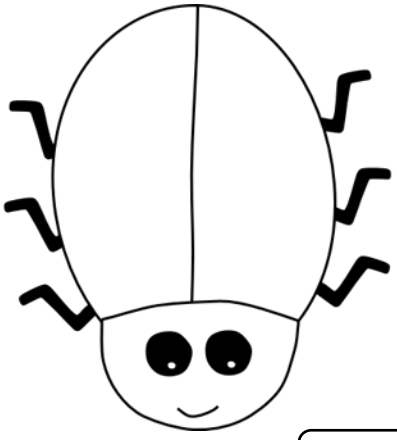

5 + 5 = ☐

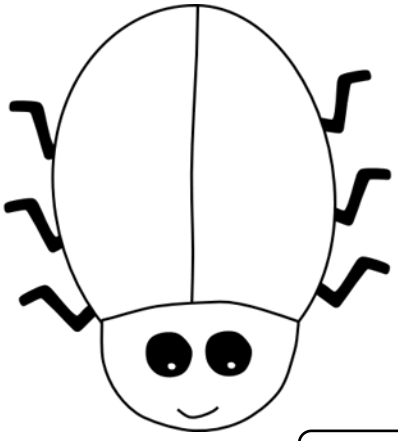

4 + 1 = ☐

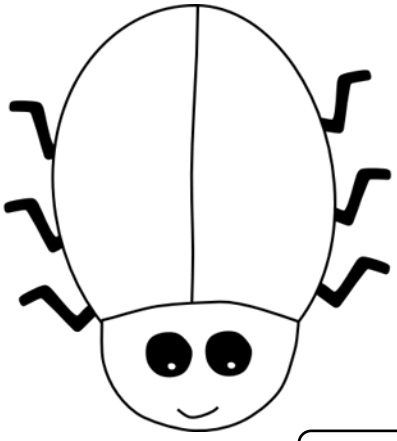

2 + 3 = ☐

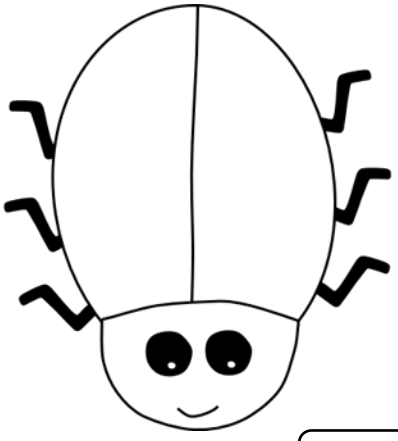

5 + 4 = ☐

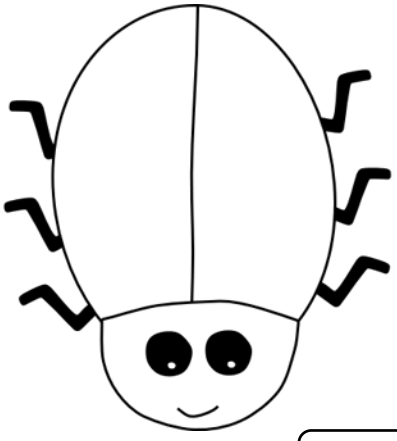

2 + 2 = ☐

© Copyright 2017, www.sparklebox.co.uk

Ladybird Spot Addition

Add spots to the ladybirds to help finish the number sentences.

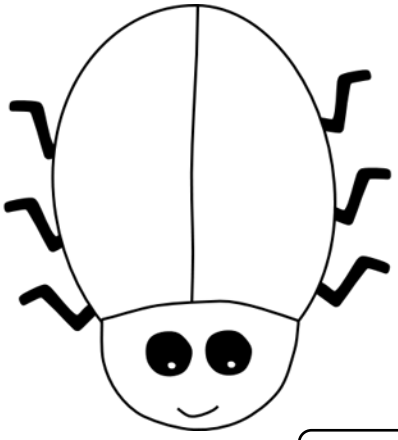

6 + 5 = ☐

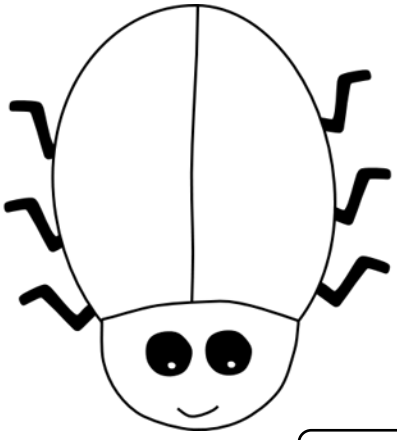

9 + 2 = ☐

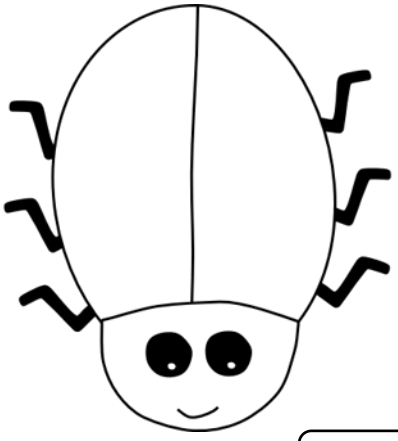

3 + 7 = ☐

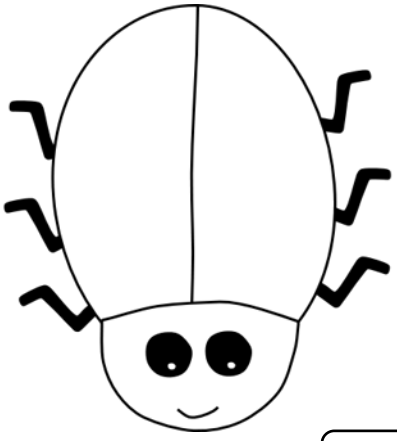

10 + 4 = ☐

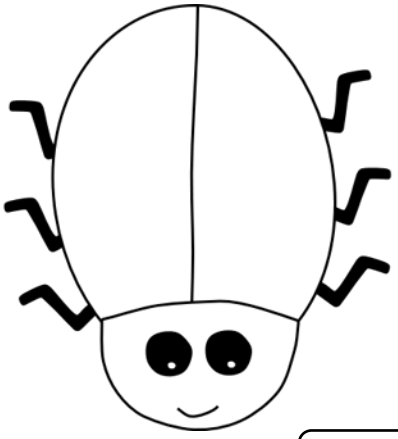

8 + 3 = ☐

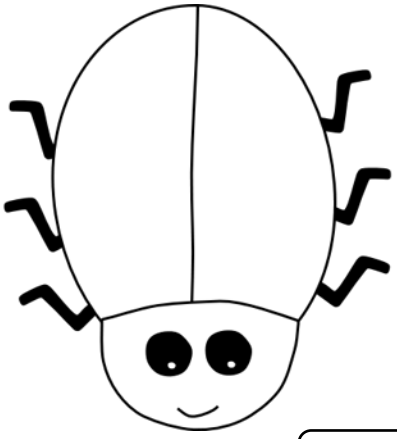

9 + 9 = ☐

© Copyright 2017, www.sparklebox.co.uk

Ladybird Spot Addition

Add spots to the ladybirds and write your own number sentences.

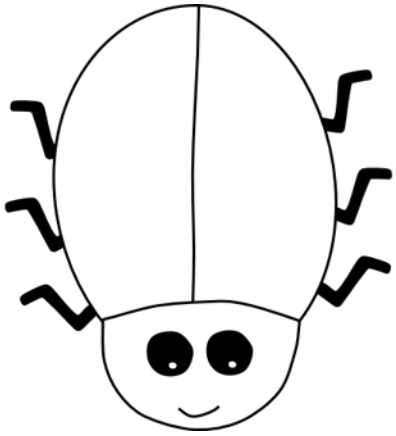

+ =

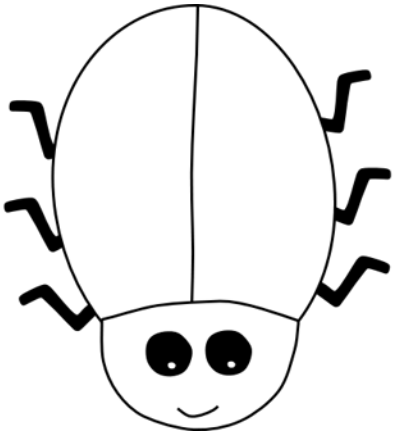

+ =

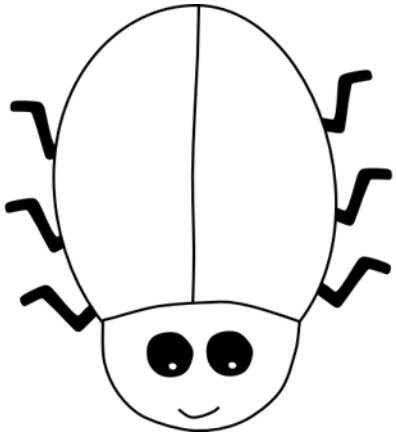

+ =

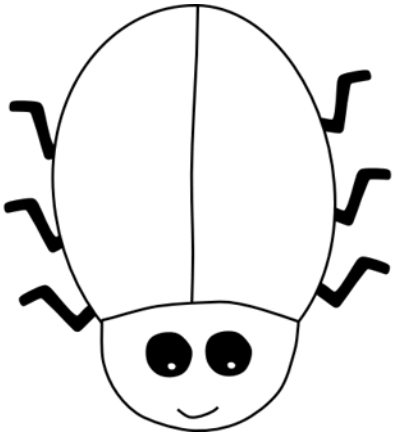

+ =

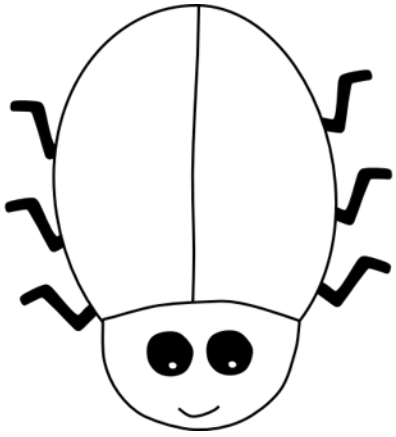

+ =

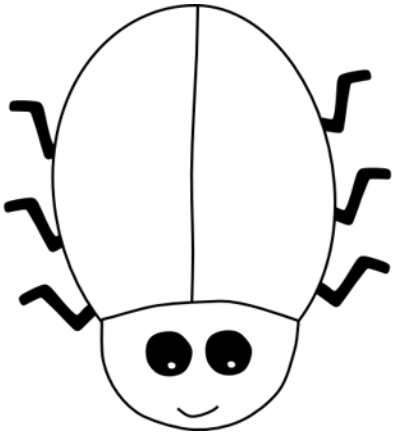

+ =

© Copyright 2017, www.sparklebox.co.uk