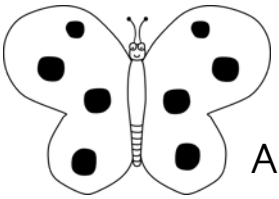

# Spotted Butterfly Addition

Add spots to the butterfly wings to help finish the number sentences.

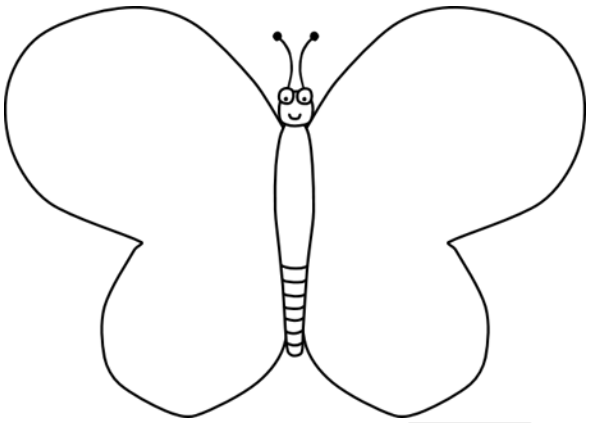

1 + 6 = ☐

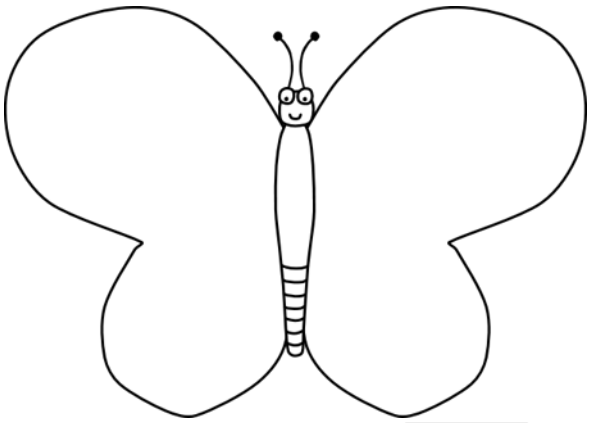

4 + 5 = ☐

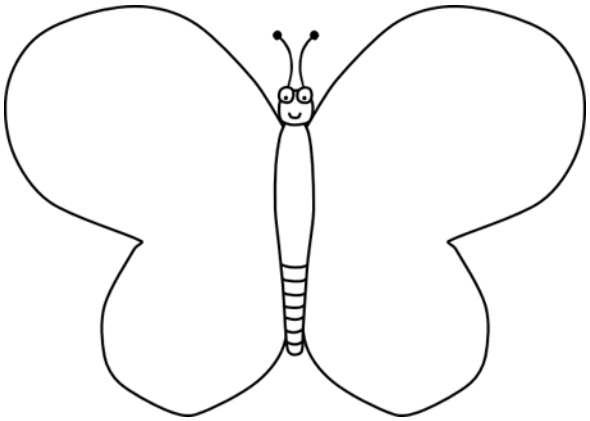

3 + 3 = ☐

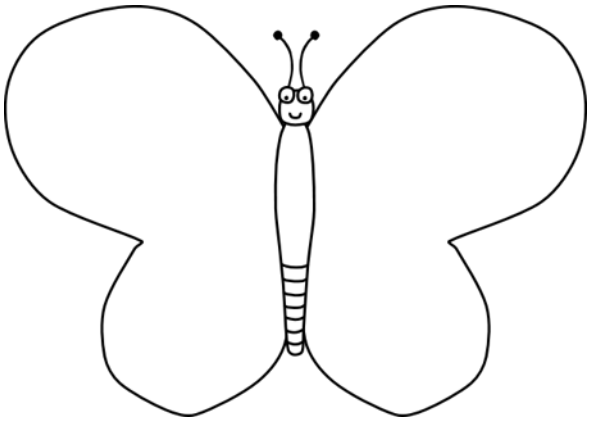

7 + 2 = ☐

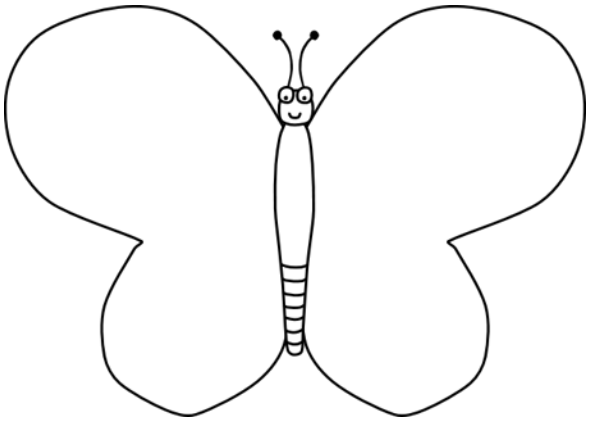

2 + 4 = ☐

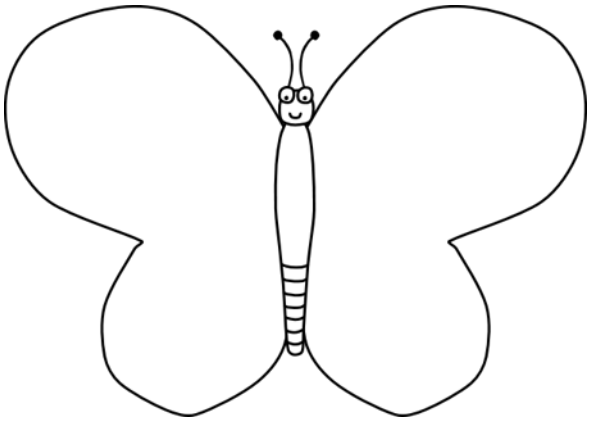

9 + 1 = ☐



© Copyright 2017, www.sparklebox.co.uk

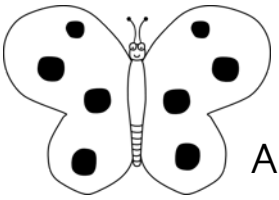

# Spotted Butterfly Addition

Add spots to the butterfly wings to help finish the number sentences.

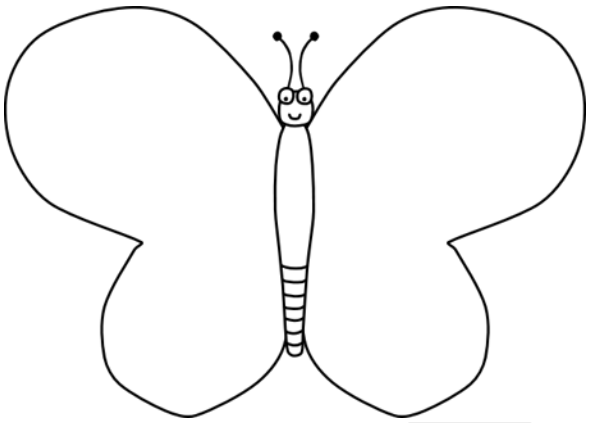

8 + 2 = ☐

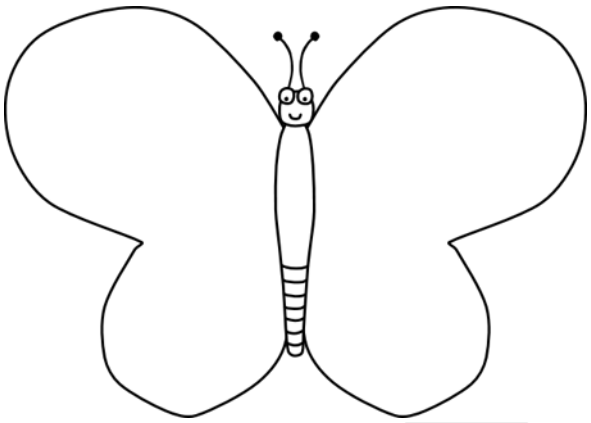

6 + 3 = ☐

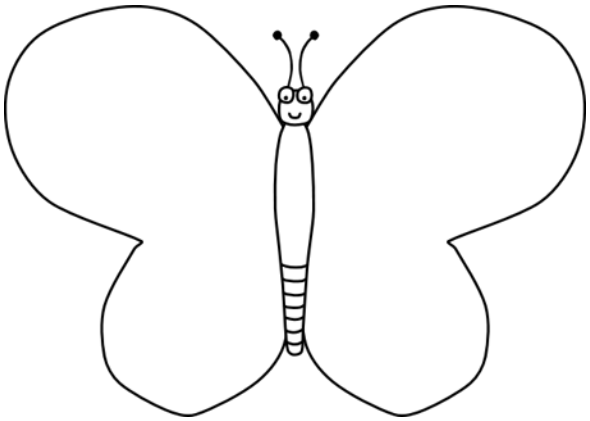

3 + 4 = ☐

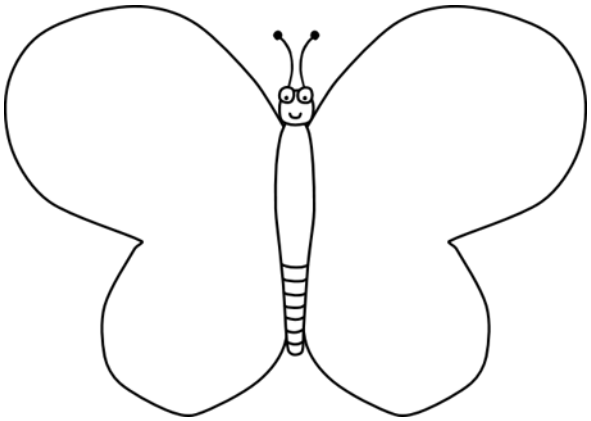

10 + 5 = ☐

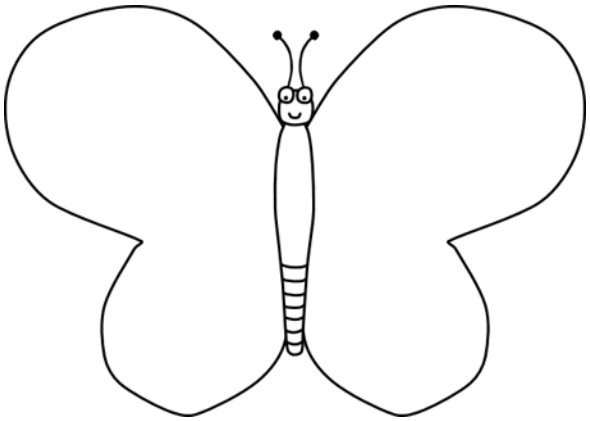

4 + 4 = ☐

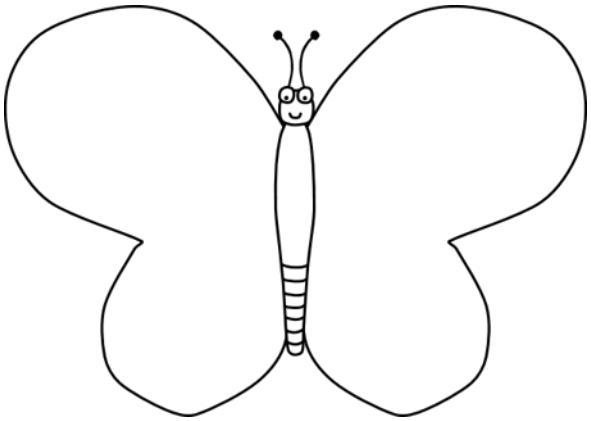

7 + 6 = ☐



© Copyright 2017, www.sparklebox.co.uk

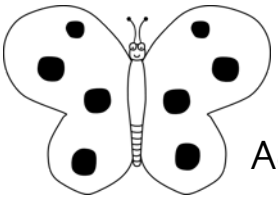

# Spotted Butterfly Addition

Add spots to the butterfly wings and write your own number sentences.

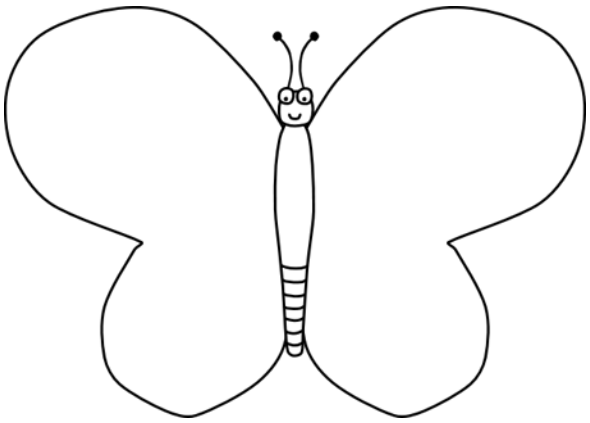

□ + □ = □

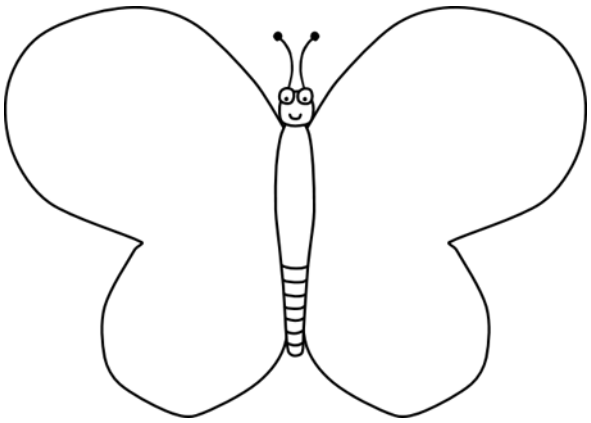

□ + □ = □

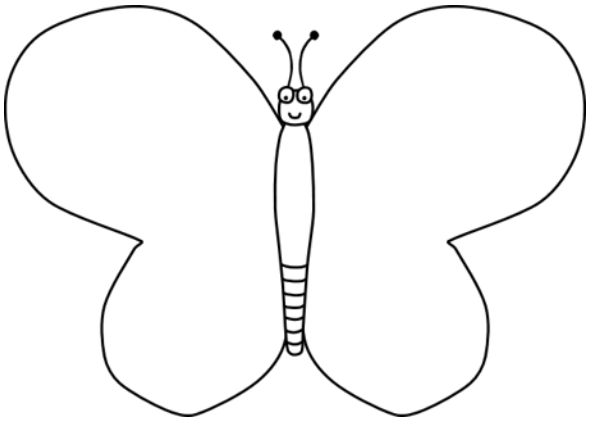

□ + □ = □

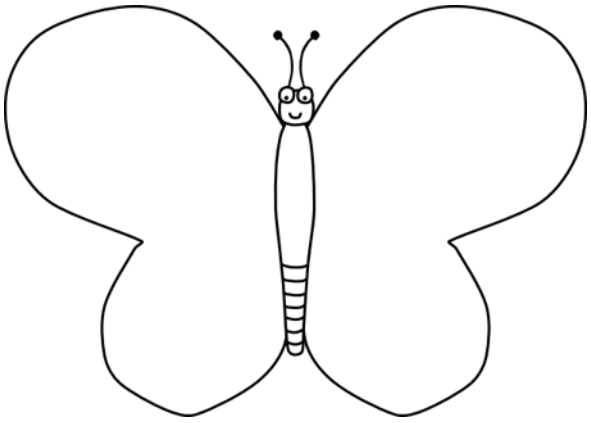

□ + □ = □

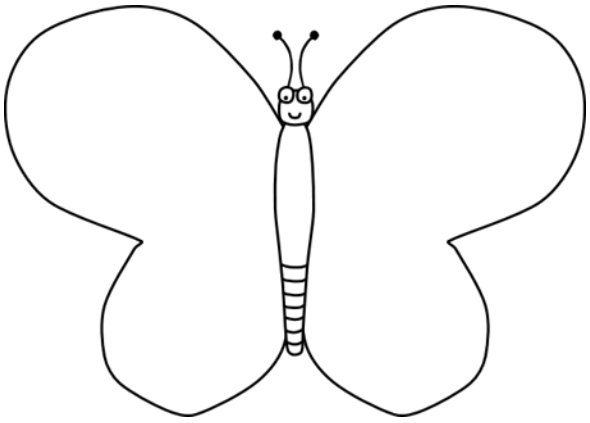

□ + □ = □

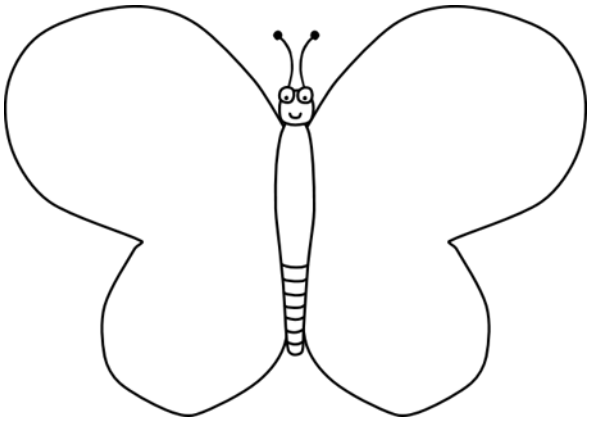

□ + □ = □



© Copyright 2017, www.sparklebox.co.uk