Numbers and Counting to 20 Loop Cards

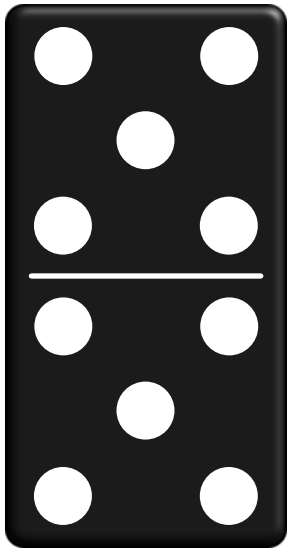

Who has 12?

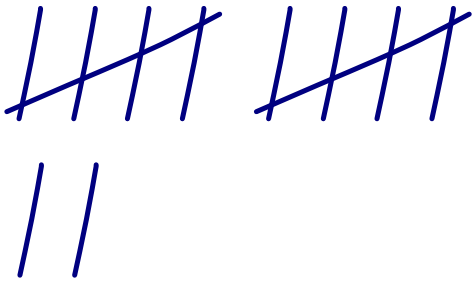

Who has 5?

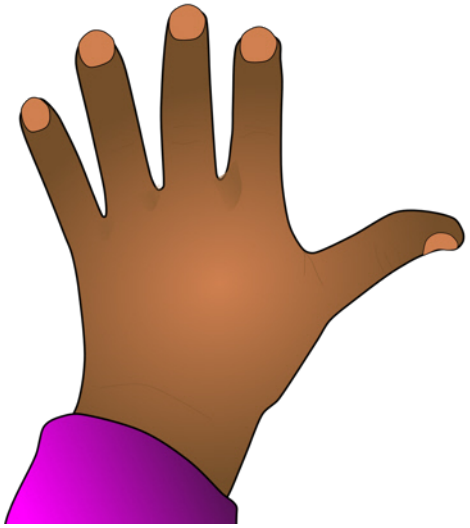

Who has 17?

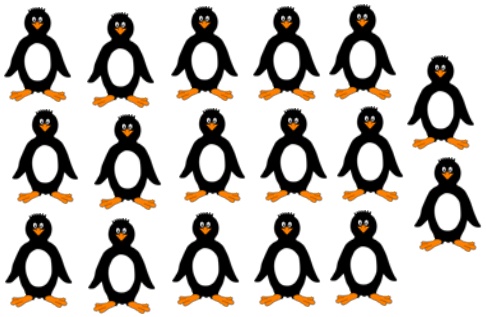

Who has 7?

© Copyright 2017, www.sparklebox.co.uk

Numbers and Counting to 20 Loop Cards

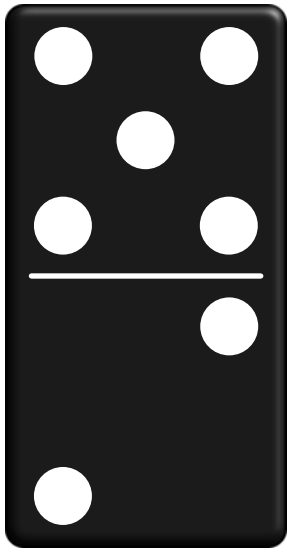

Who has 19?

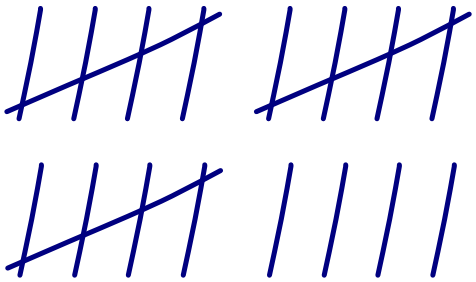

Who has 3?

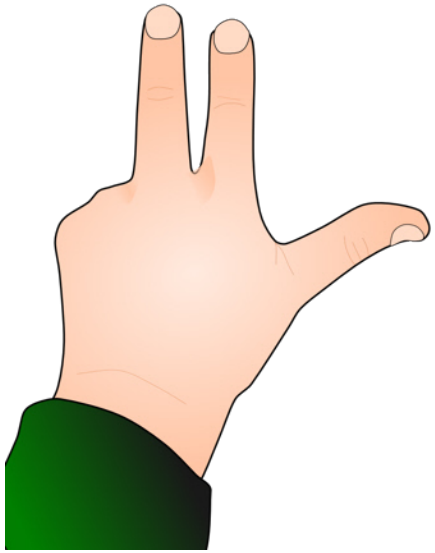

Who has 14?

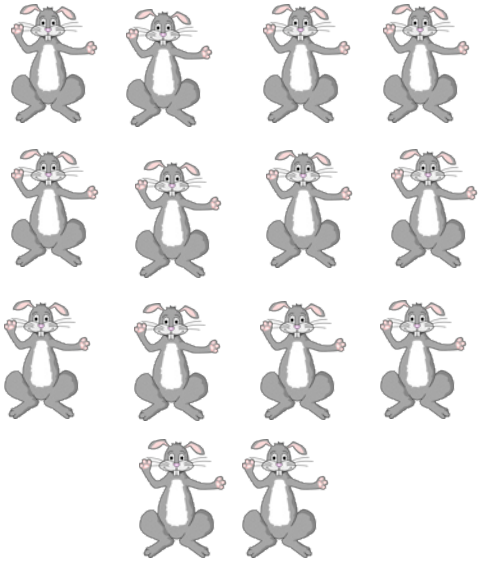

Who has 6?

© Copyright 2017, www.sparklebox.co.uk

Numbers and Counting to 20 Loop Cards

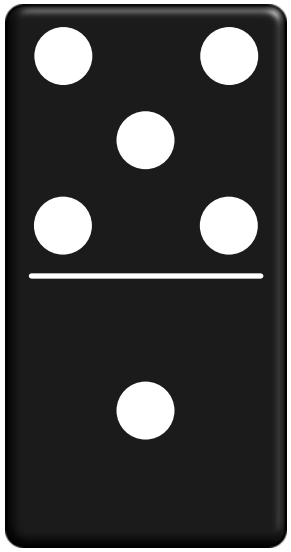

Who has 16?

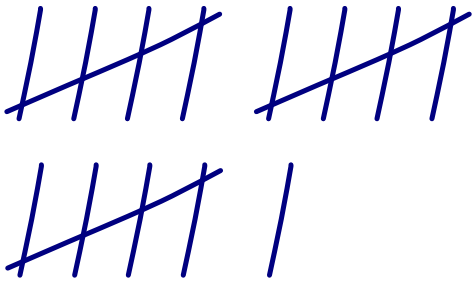

Who has 1?

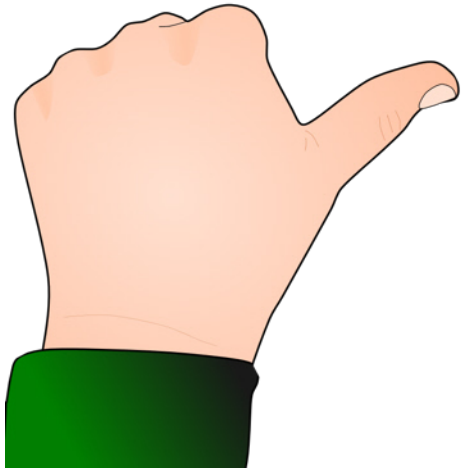

Who has 18?

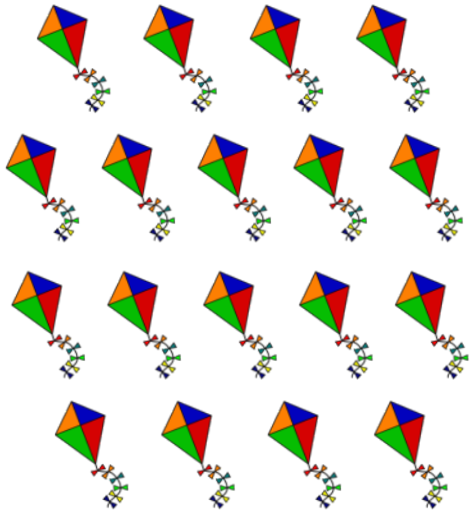

Who has 4?

© Copyright 2017, www.sparklebox.co.uk

Numbers and Counting to 20 Loop Cards

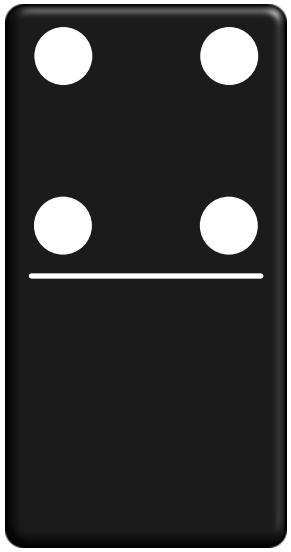

Who has 13?

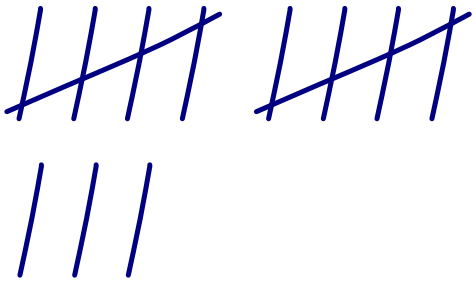

Who has 9?

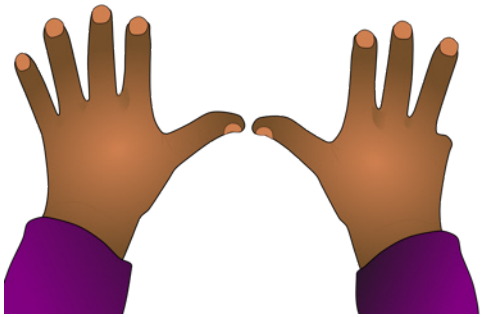

Who has 15?

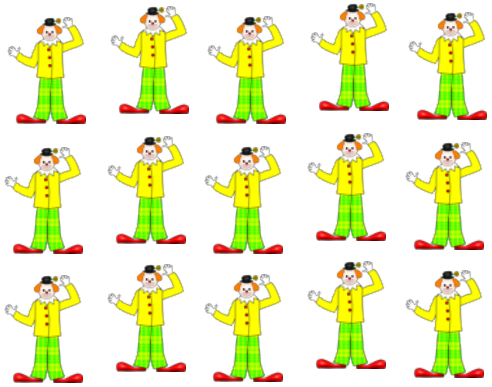

Who has 2?

© Copyright 2017, www.sparklebox.co.uk

Numbers and Counting to 20 Loop Cards

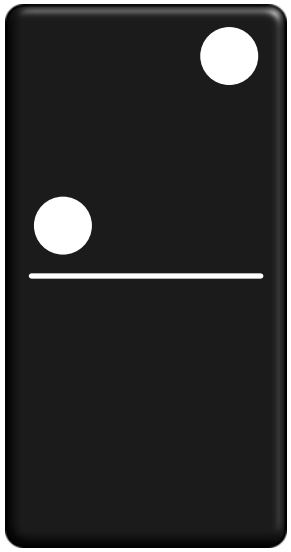

Who has 20?

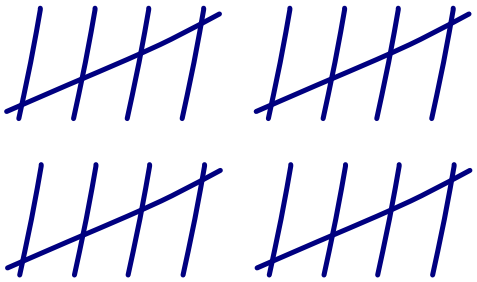

Who has 8?

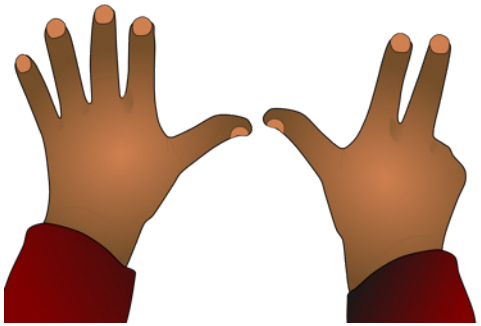

Who has 11?

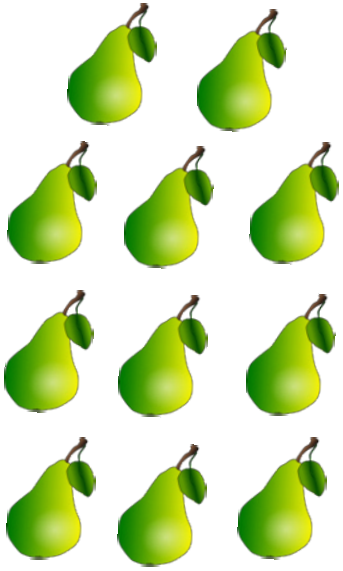

Who has 10?

© Copyright 2017, www.sparklebox.co.uk