An féidir leat na cruthanna seo a shórtáil ón cheann is lú go dtí an ceann is mó?

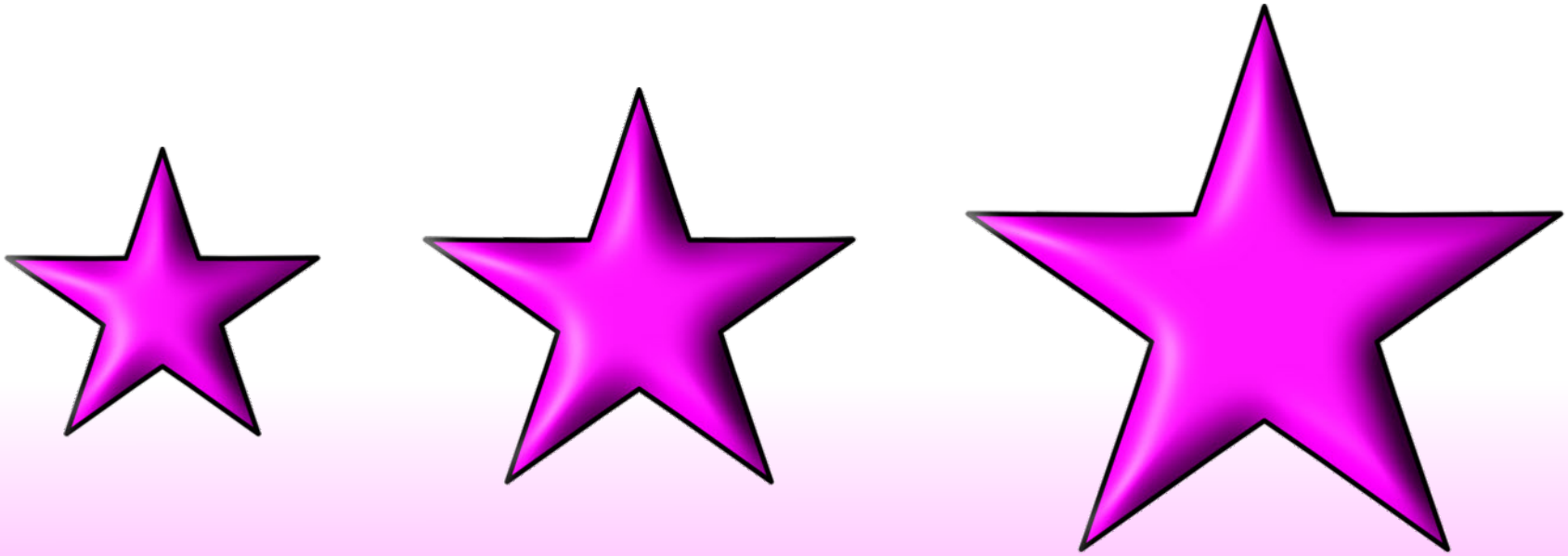

© Copyright 2011, www.sparklebox.co.uk

An féidir leat cuntas go dtí a deich?

1 2 3 4 5

6 7 8 9 10

© Copyright 2011, www.sparklebox.co.uk

An féidir leat cuntas go fiche?

1 2 3 4 5 6 7 8 9 10

11 12 13 14 15

16 17 18 19 20

© Copyright 2011, www.sparklebox.co.uk

An féidir leat téid a shórtáil?

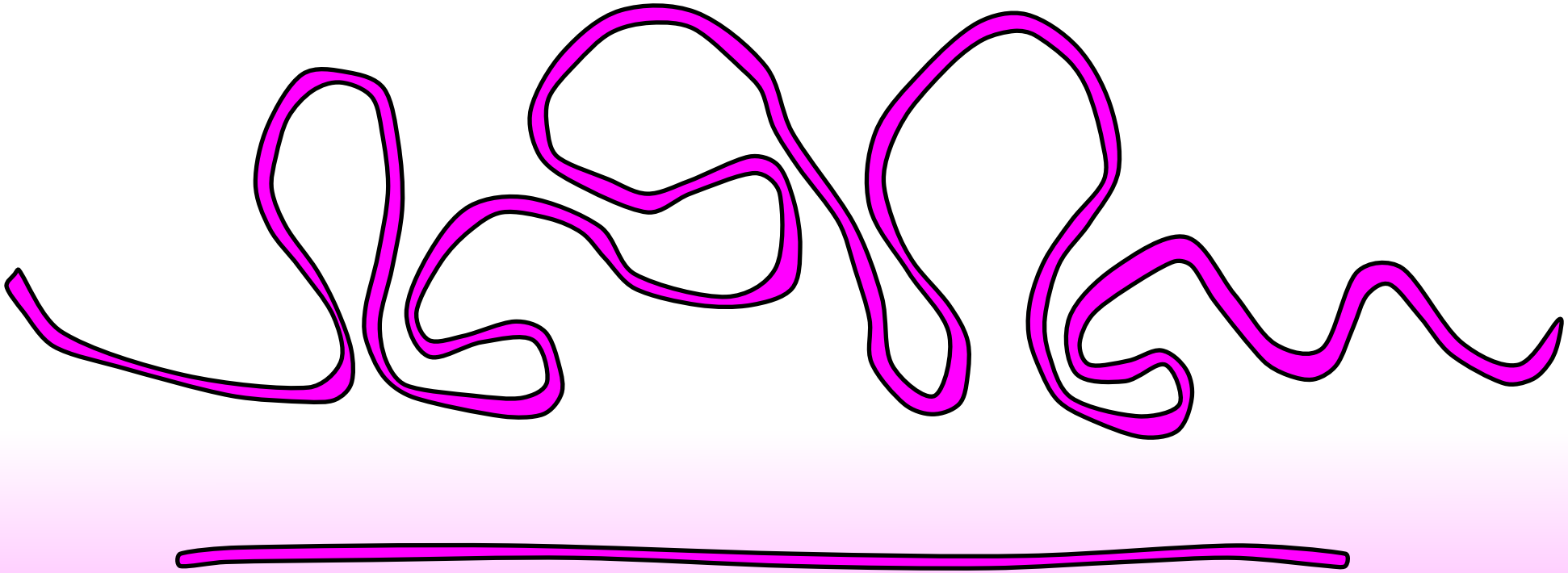

Fada nó gairid.

© Copyright 2011, www.sparklebox.co.uk

An féidir leat patrún a dhéanamh?

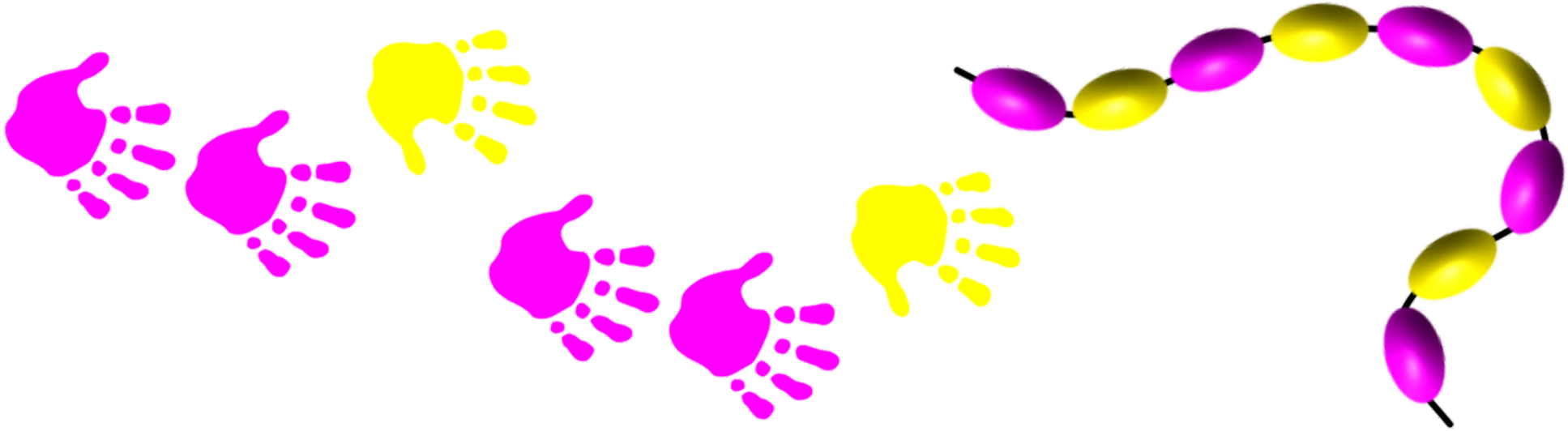

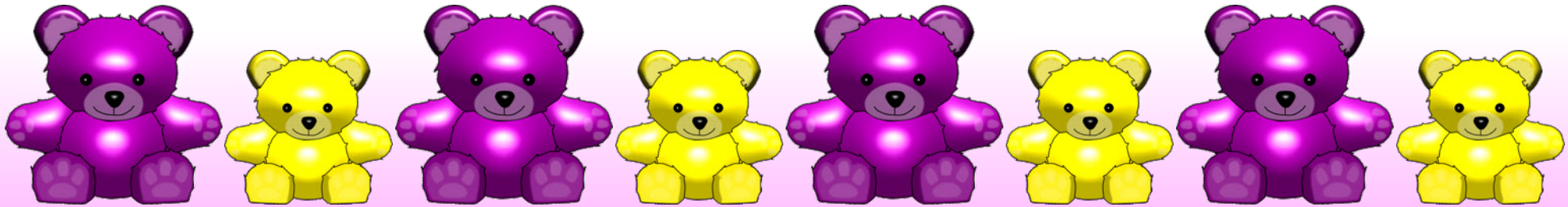

© Copyright 2011, www.sparklebox.co.uk

Faigh roinnt rudaí.

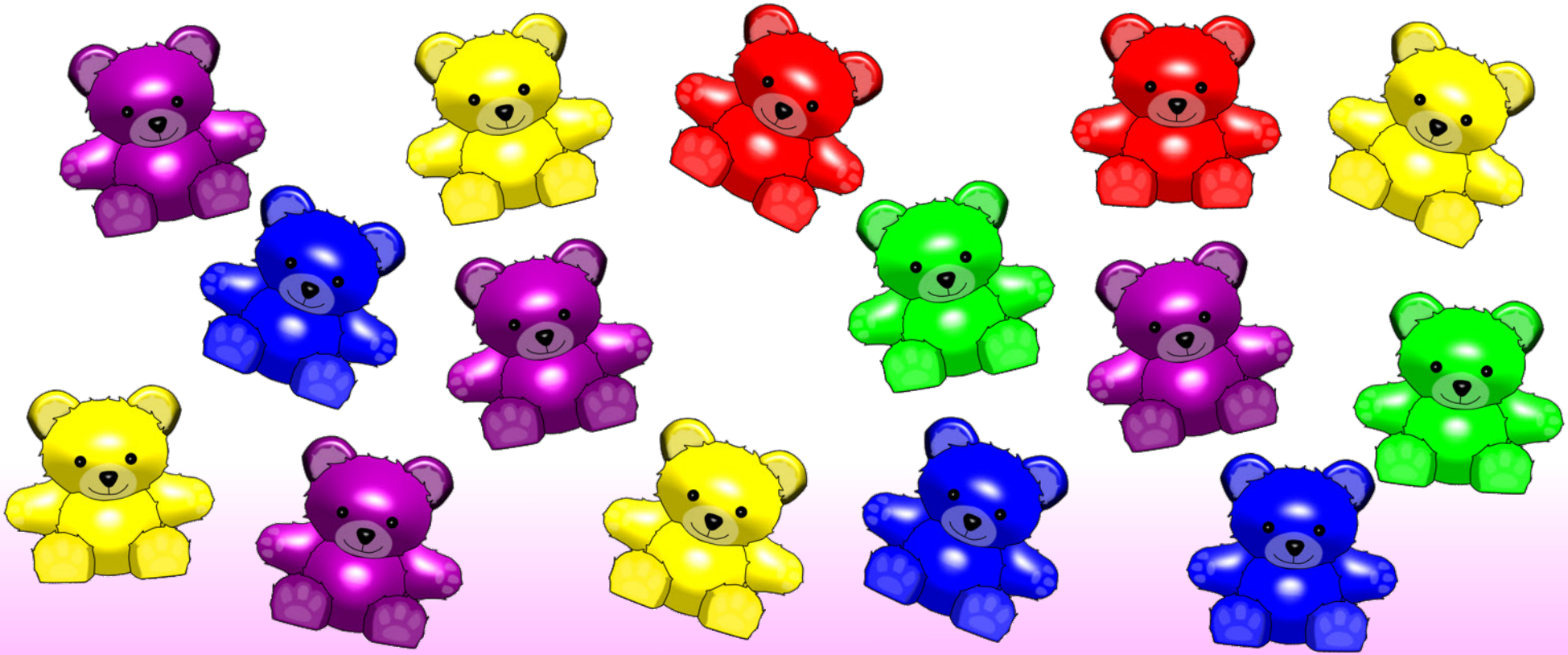

An féidir leat iad a chuntas?

© Copyright 2011, www.sparklebox.co.uk

Cad é mar is féidir leat deich a dhéanamh?

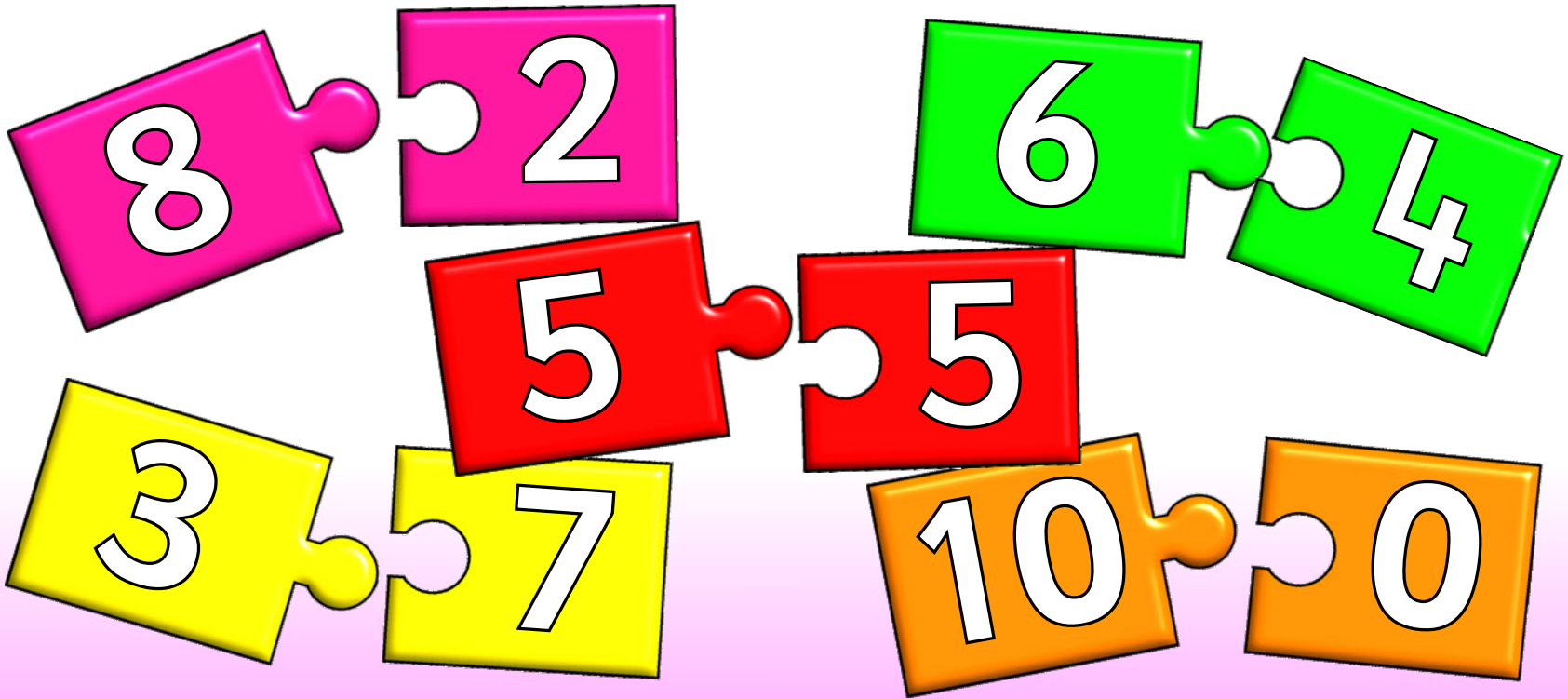

An bhfuil bealach eile?

© Copyright 2011, www.sparklebox.co.uk

Cad é mar is féidir leat fiche a dhéanamh? An bhfuil bealach eile?

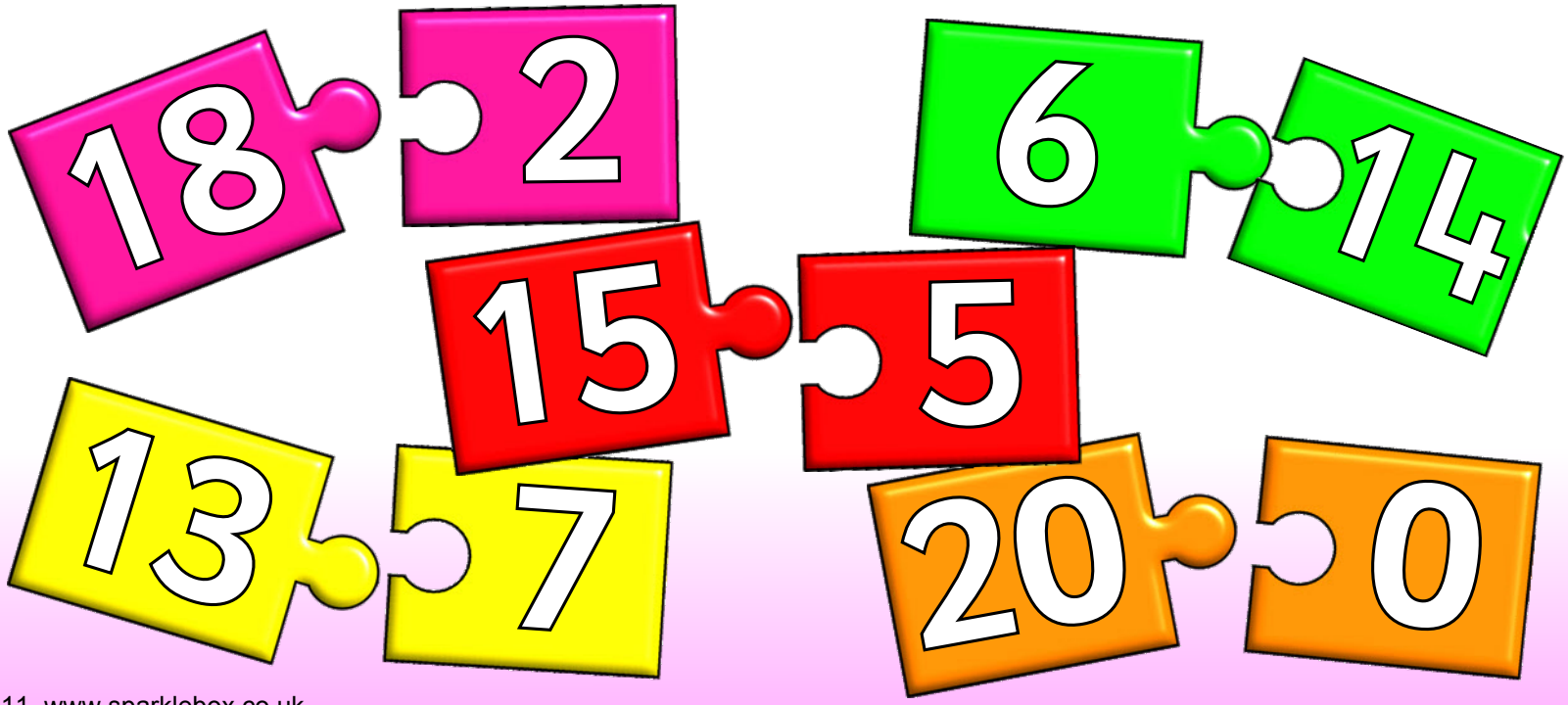

© Copyright 2011, www.sparklebox.co.uk

An féidir leat roinnt cruthanna a dhéanamh?

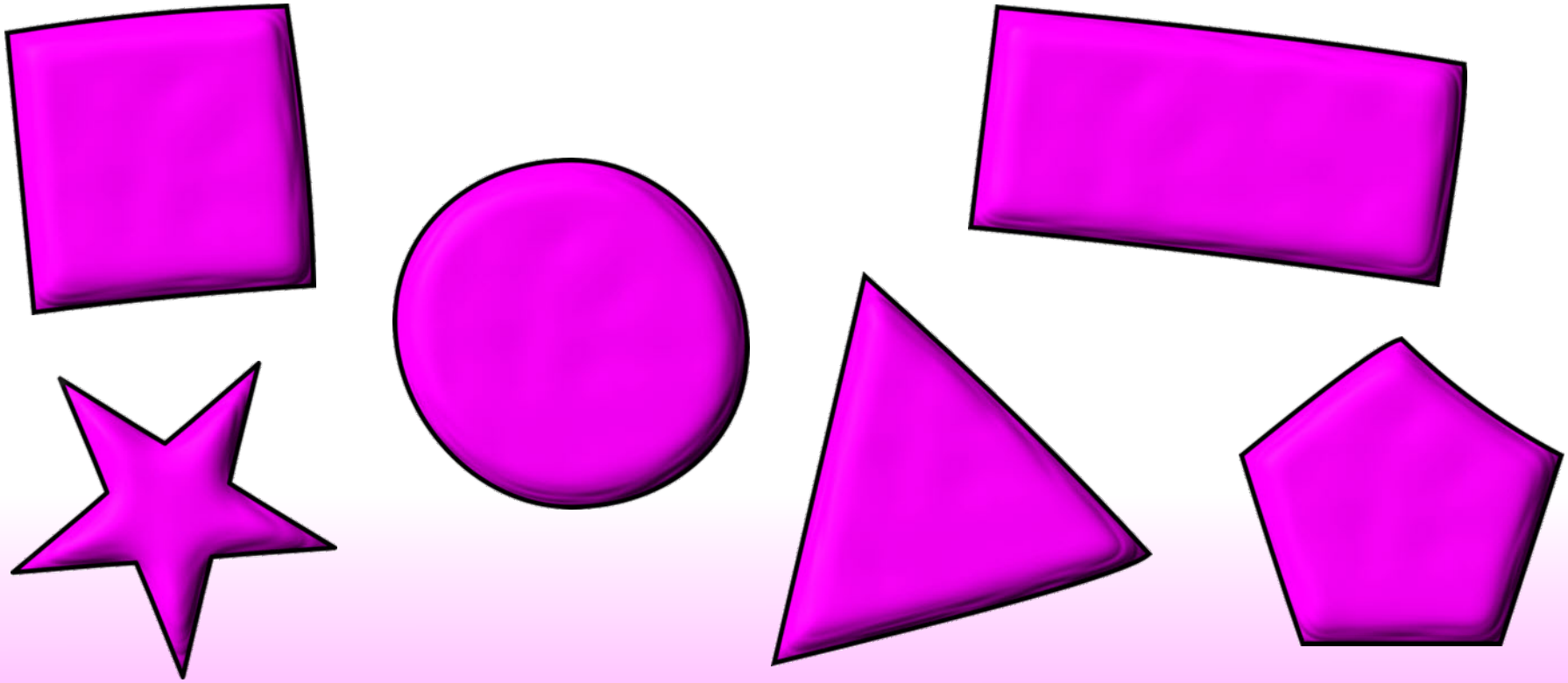

© Copyright 2011, www.sparklebox.co.uk

Taispean dom am ar an chlog.

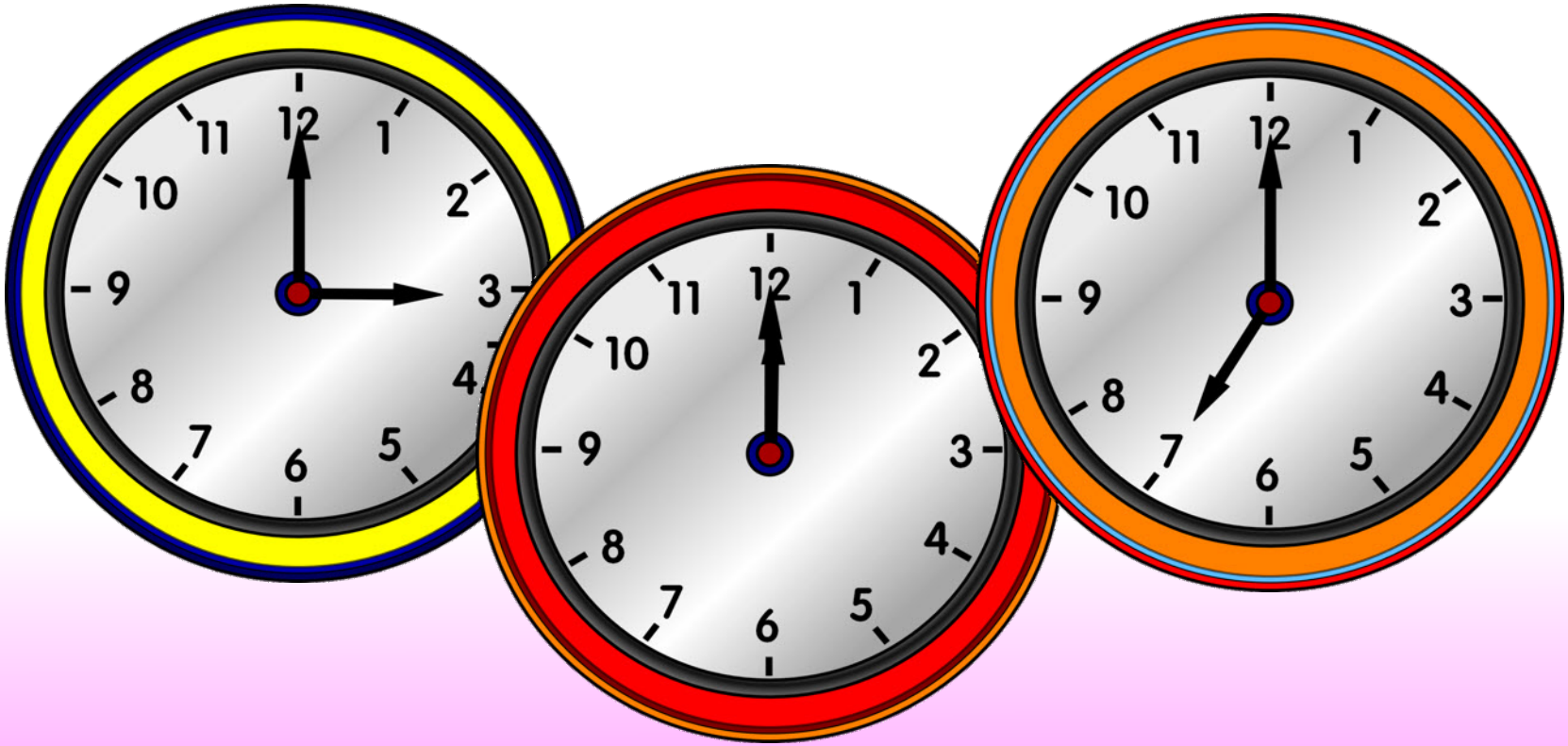

© Copyright 2011, www.sparklebox.co.uk