Cut and Stick Division Name: _____

© Copyright 2012,
www.sparklebox.co.uk

Cut out the shapes and stick them into equal groups. Then finish the number sentences.

6 ÷ 2 = ◯

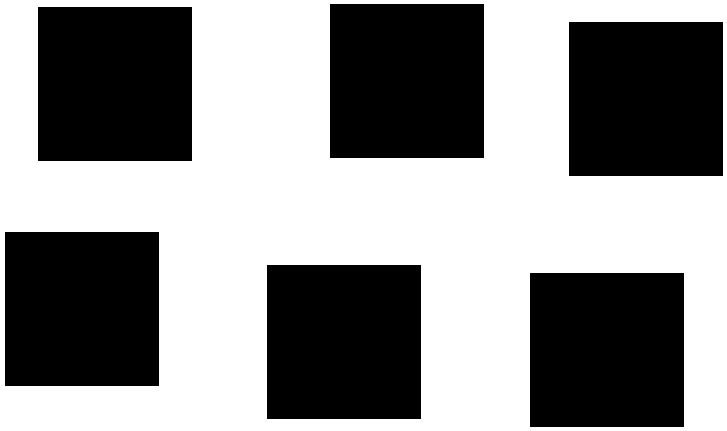

10 ÷ 2 = ◯

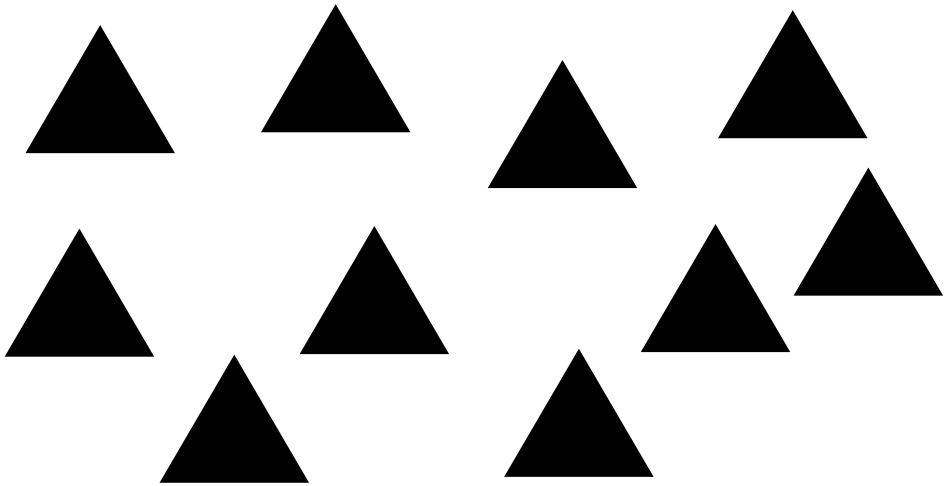

Cut and Stick Division Name: _____

© Copyright 2012,
www.sparklebox.co.uk

Cut out the shapes and stick them into equal groups. Then finish the number sentences.

4 ÷ ◯ = ◯

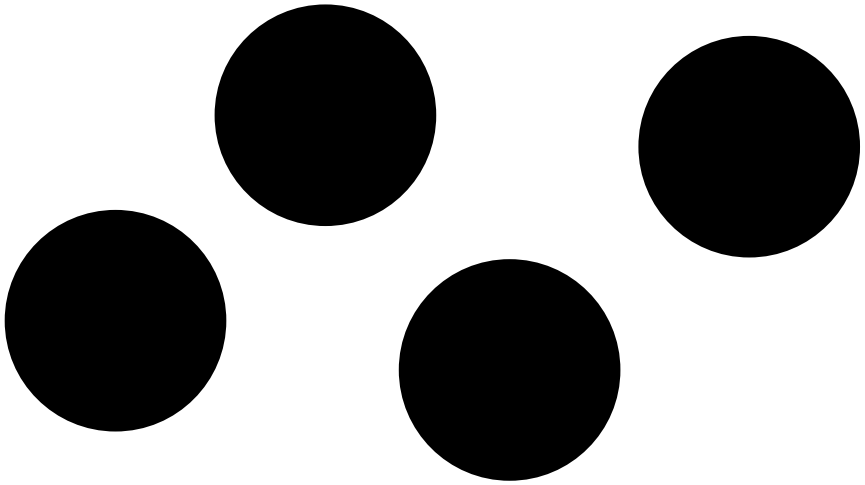

8 ÷ ◯ = ◯

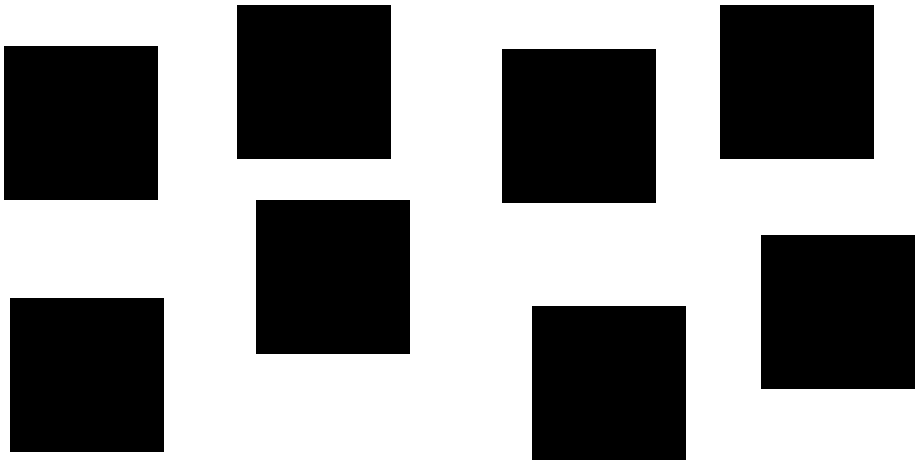

Cut and Stick Division Name: _____

© Copyright 2012,
www.sparklebox.co.uk

Cut out the shapes and stick them into equal groups. Then finish the number sentences.

◯ ÷ 2 = ◯

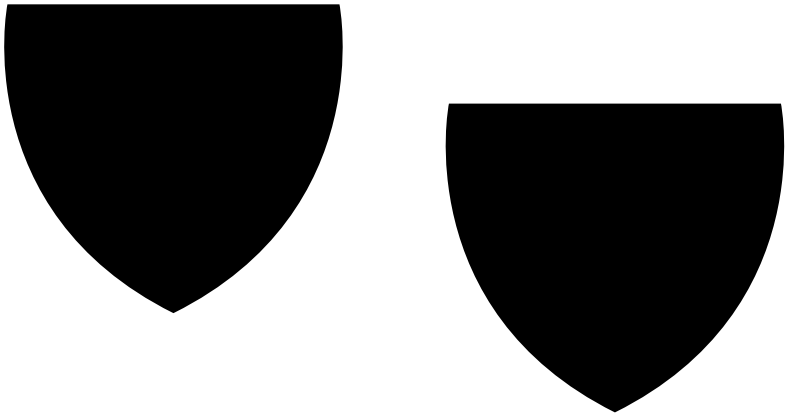

◯ ÷ 2 = ◯

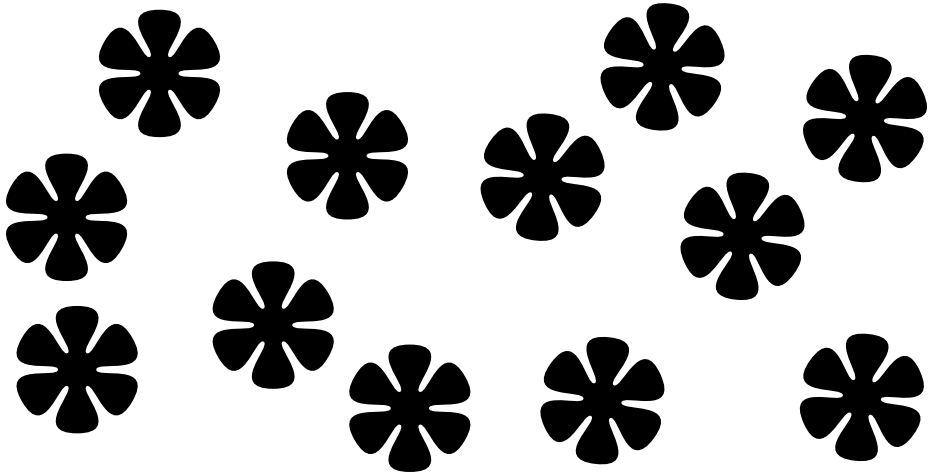

Cut and Stick Division Name: _____

© Copyright 2012,
www.sparklebox.co.uk

Cut out the shapes and stick them into equal groups. Then finish the number sentences.

◯ ÷ ◯ = 3

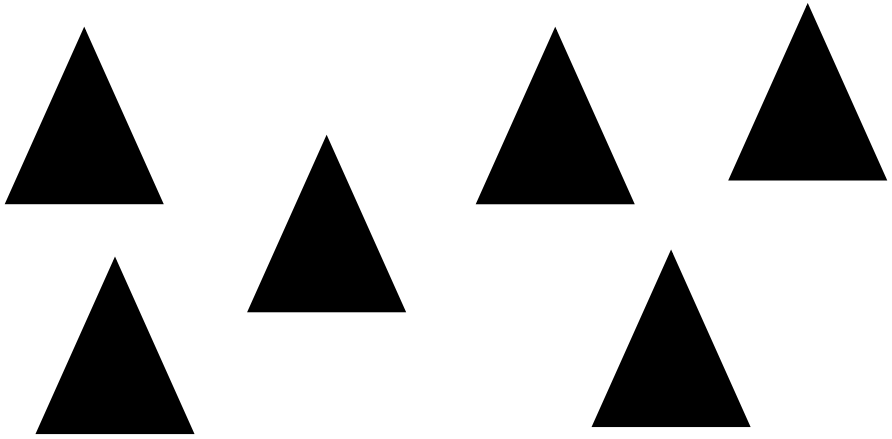

◯ ÷ ◯ = 5

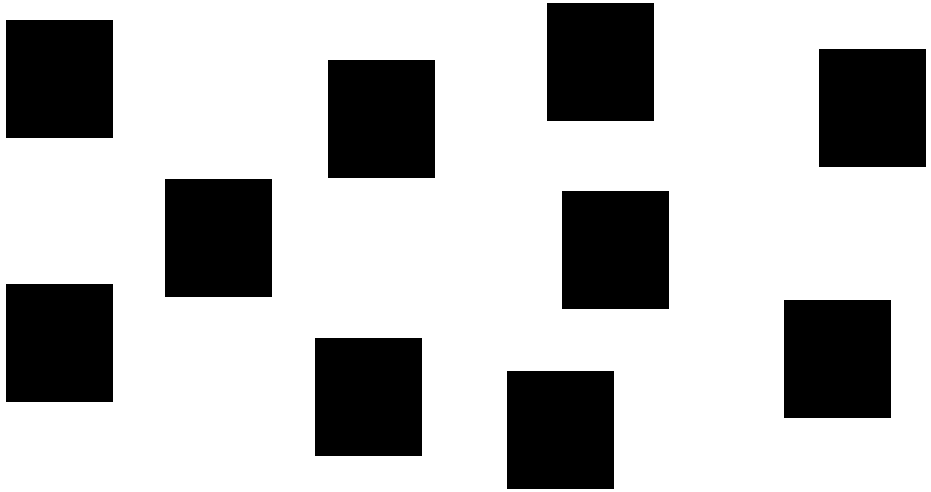

Cut and Stick Division Name: _____

© Copyright 2012,
www.sparklebox.co.uk

Cut out the shapes and stick them into equal groups. Then finish the number sentences.

○ ÷ ○ = ○

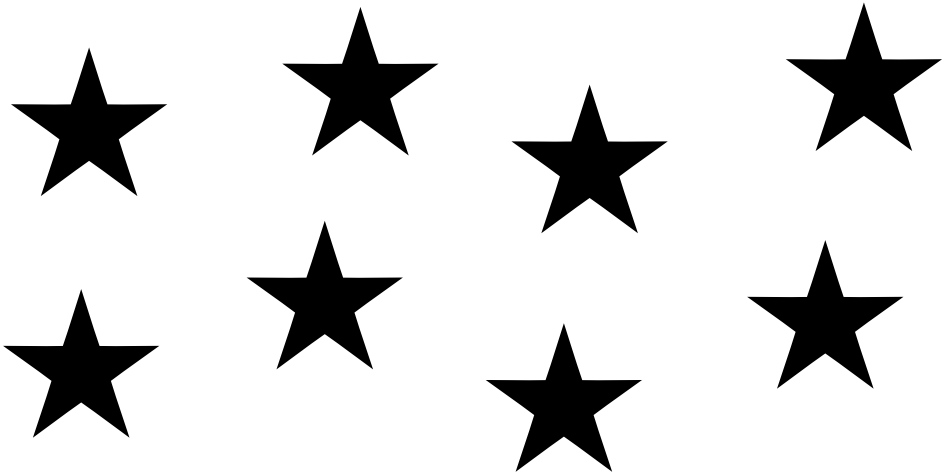

○ ÷ ○ = ○

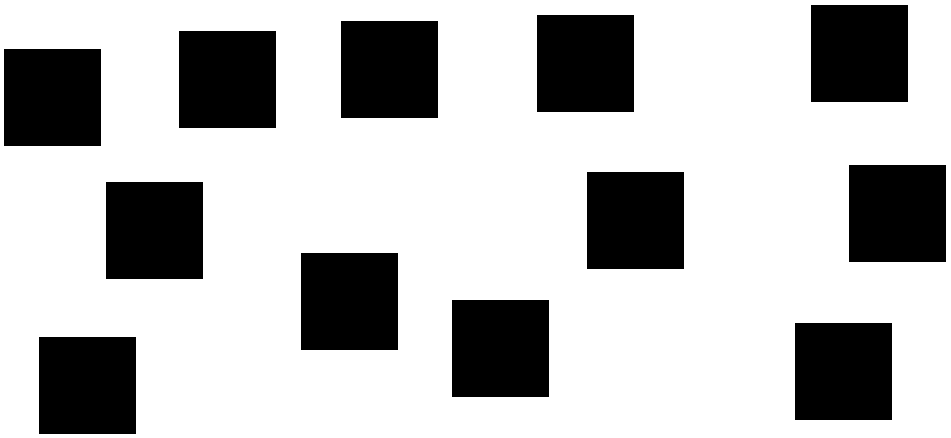

Cut and Stick Division Name: _____

© Copyright 2012,
www.sparklebox.co.uk

Cut out the shapes and stick them into equal groups. Then finish the number sentences.

○ ÷ ○ = ○

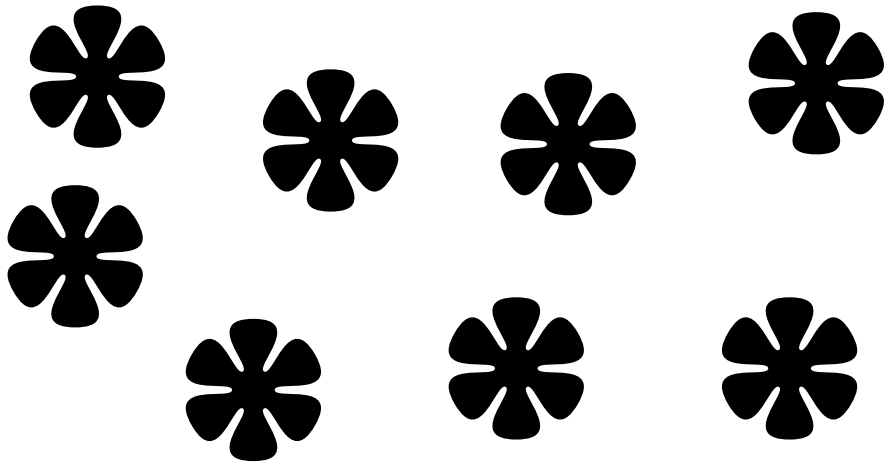

○ ÷ ○ = ○

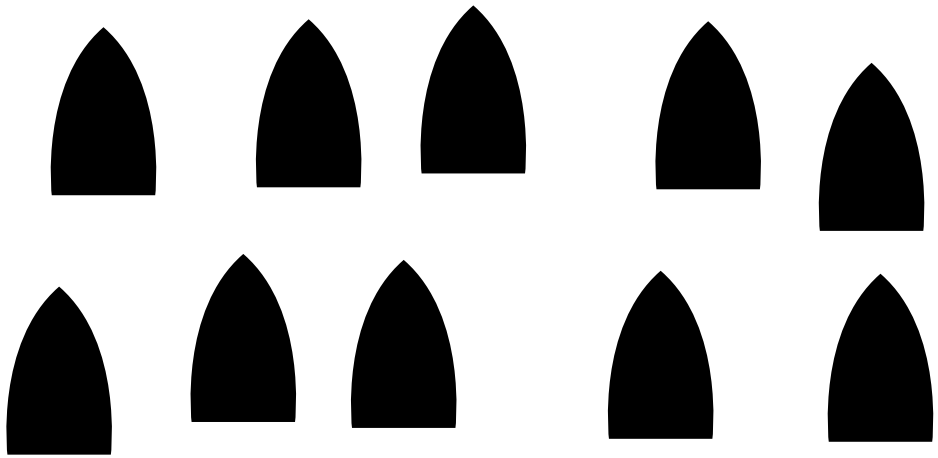