2º ANO

MATEMÁTICA

RUBRICA :

Nome : _____

Data : ___/___/____

INFORMAÇÃO :

_____

FICHA 1

1 – Escreve o tempo em cada relógio.

1.
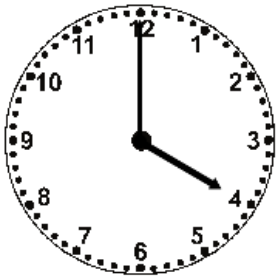

2.
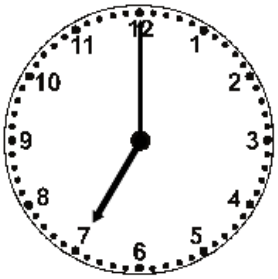

3.
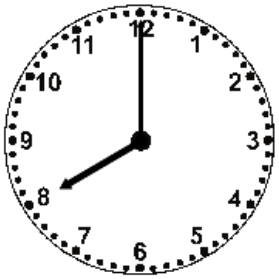

4.
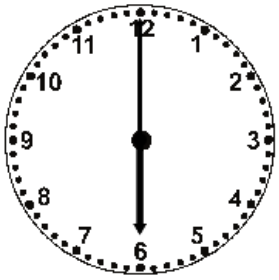

5.
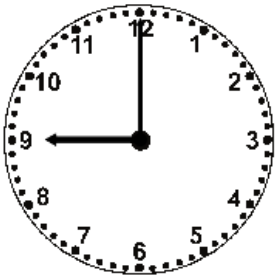

6.
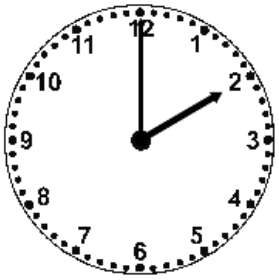

7.
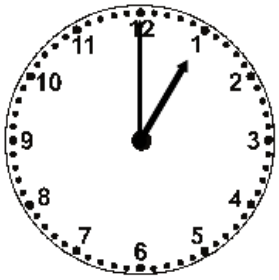

8.
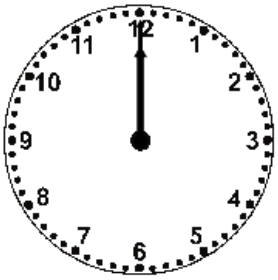

9.
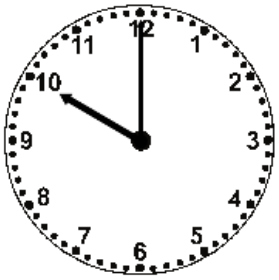

10.
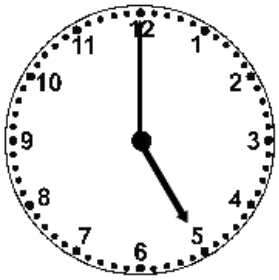

11.
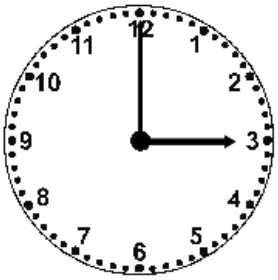

12.
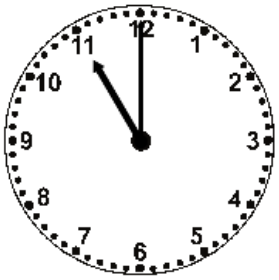

2º ANO

MATEMÁTICA

RUBRICA :

Nome : _____

Data : ___/___/____

INFORMAÇÃO :

_____

FICHA 2

1 – Escreve o tempo em cada relógio.

1.
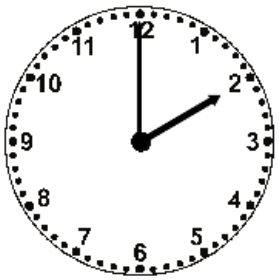

2.
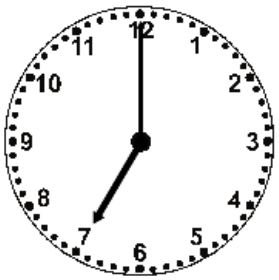

3.
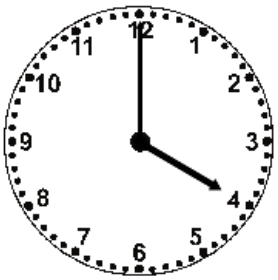

4.
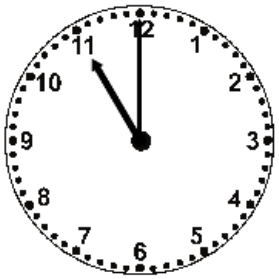

5.
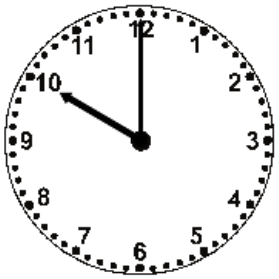

6.
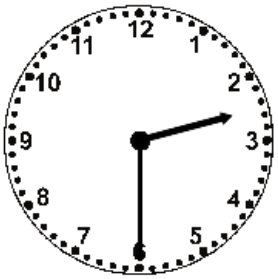

7.
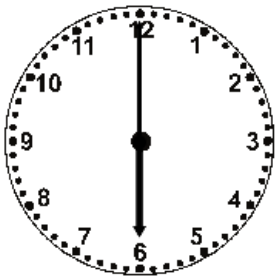

8.
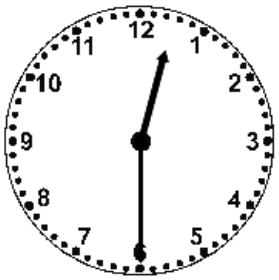

9.
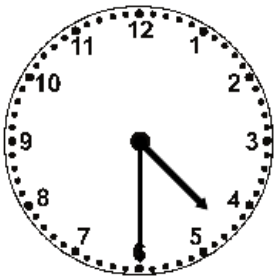

10.
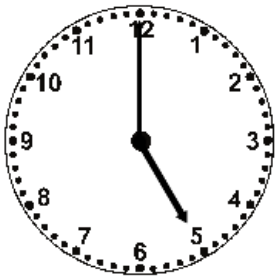

11.
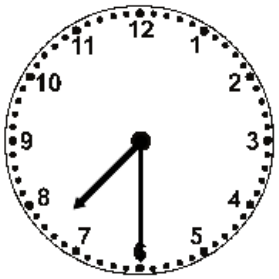

12.
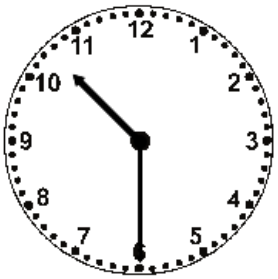

2º ANO

MATEMÁTICA

RUBRICA :

Nome : _____

Data : ___/___/____

INFORMAÇÃO :

_____

FICHA 3

1 – Escreve o tempo em cada relógio.

1.
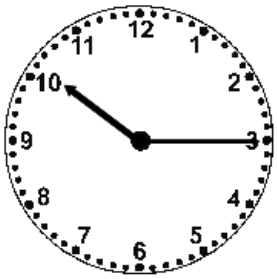

2.
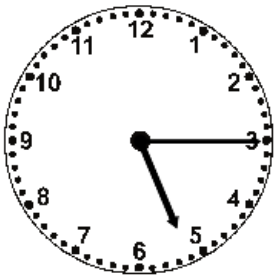

3.
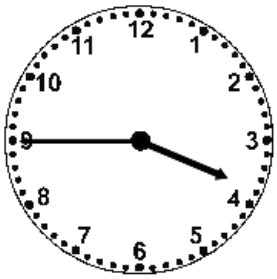

4.
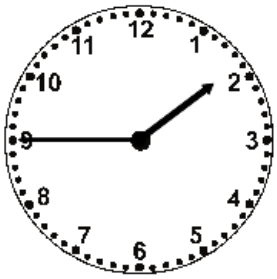

5.
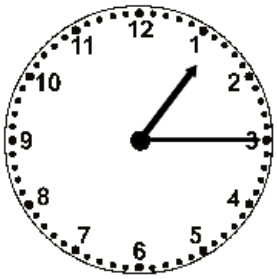

6.
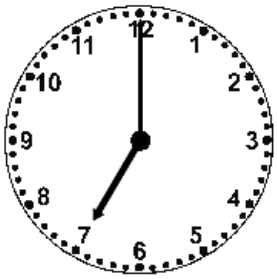

7.
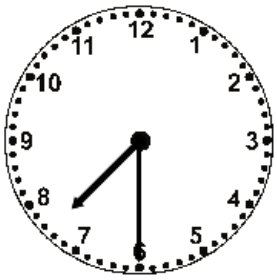

8.
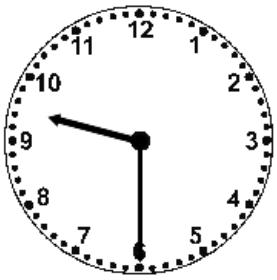

9.
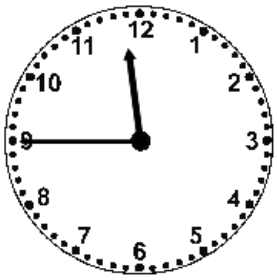

10.
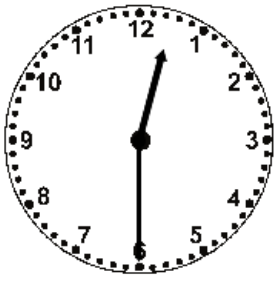

11.
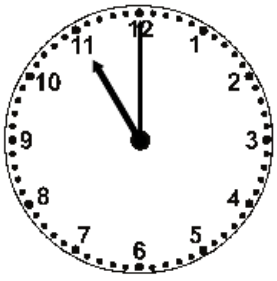

12.
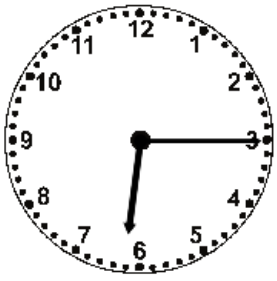

2º ANO

MATEMÁTICA

RUBRICA :

Nome : _____

Data : ___/___/____

INFORMAÇÃO : _____

FICHA 4

1 – Escreve o tempo em cada relógio.

1
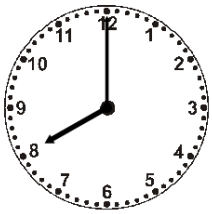

2
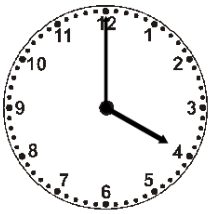

3
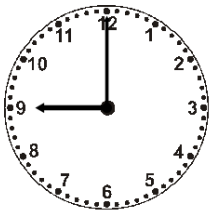

4
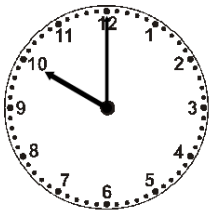

5
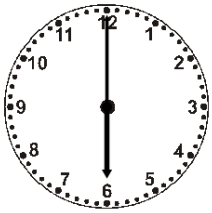

6
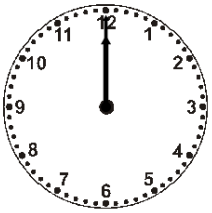

7
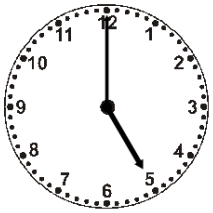

8
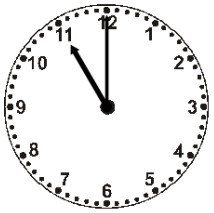

9
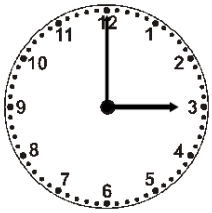

10
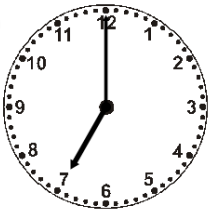

11
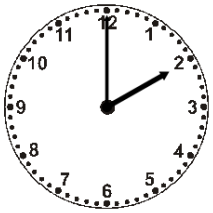

12
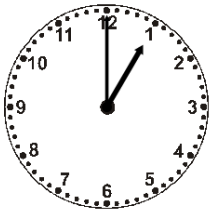

2 –

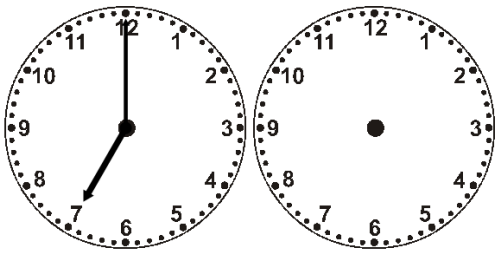

Desenha no relógio da direita a passagem do tempo.

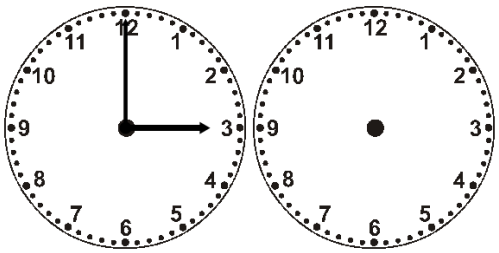

Que horas serão daqui a 2 horas?

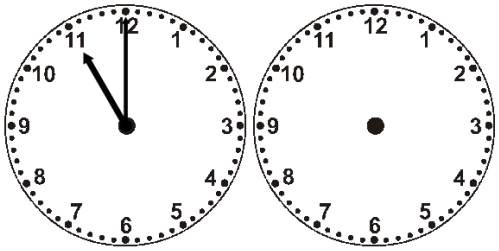

Que horas serão daqui a 1 hora?

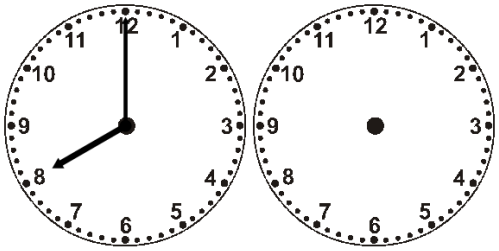

Que horas serão daqui a 4 horas?

Que horas serão daqui a 5 horas?

2º ANO

MATEMÁTICA

RUBRICA :

Nome : _____

Data : ___/___/____

INFORMAÇÃO : _____

FICHA 5

1 – Escreve o tempo em cada relógio.

1 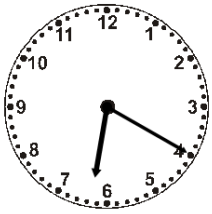

2 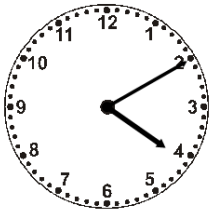

3 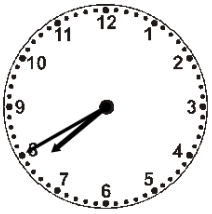

4 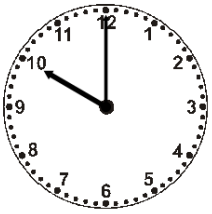

5 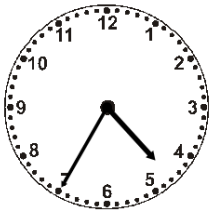

6 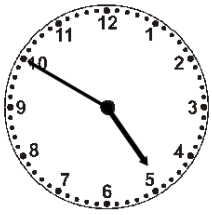

7 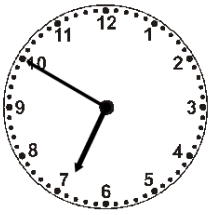

8 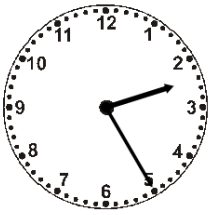

9 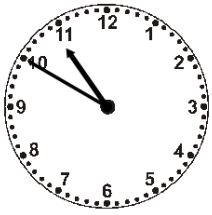

10 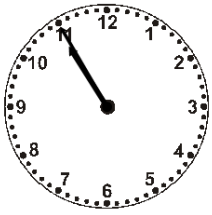

11 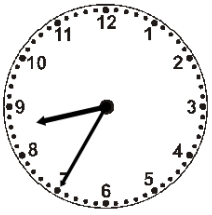

12 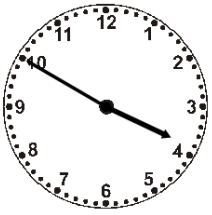

2 –

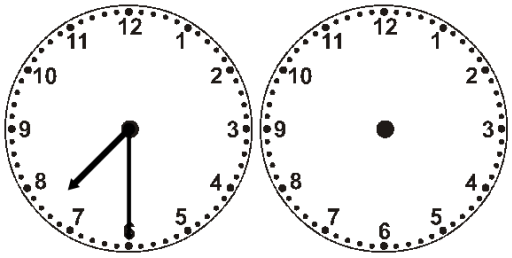

Desenha no relógio da direita a passagem do tempo.

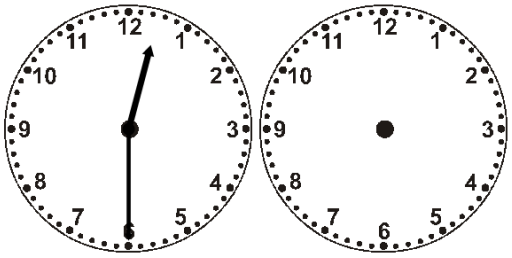

Que horas serão daqui a 5 horas e 30 minutos?

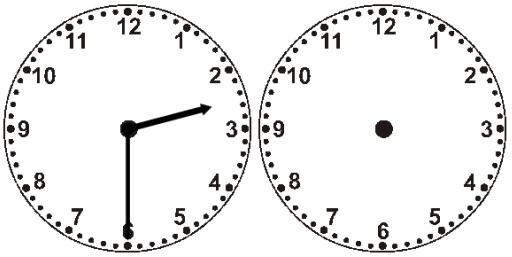

Que horas serão daqui a 4 horas?

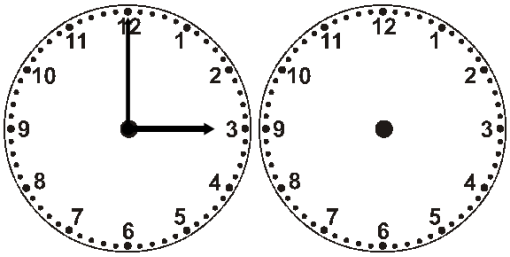

Que horas serão daqui a 4 horas?

Que horas serão daqui a 2 horas e 30 minutos?

2º ANO

MATEMÁTICA

RUBRICA :

Nome : _____

Data : ___/___/____

INFORMAÇÃO : _____

FICHA 6

1 – Escreve o tempo em cada relógio.

1
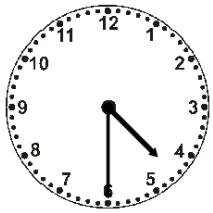

2
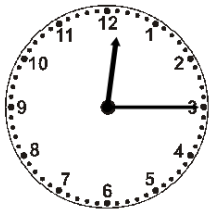

3
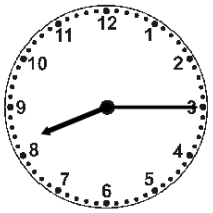

4
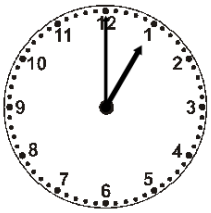

5
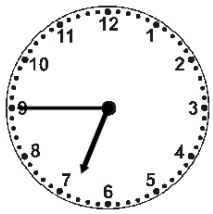

6
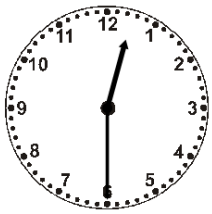

7
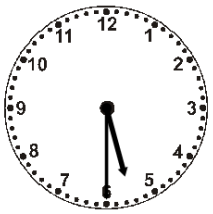

8
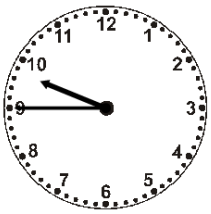

9
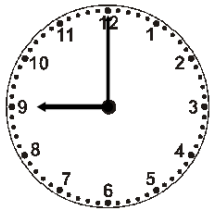

10
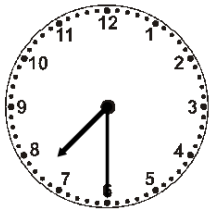

11
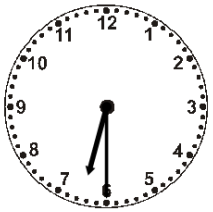

12
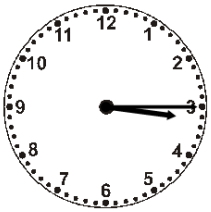

2 – Desenha no relógio da direita a passagem do tempo.

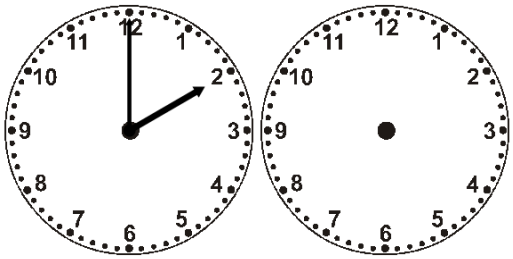

Que horas serão daqui a 2 horas e 15 minutos?

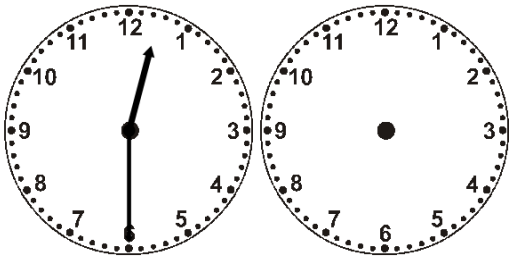

Que horas serão daqui a 3 horas e 15 minutos?

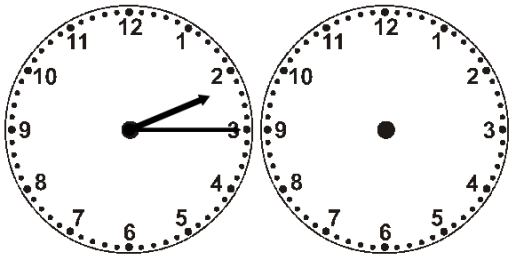

Que horas serão daqui a 4 horas e 45 minutos?

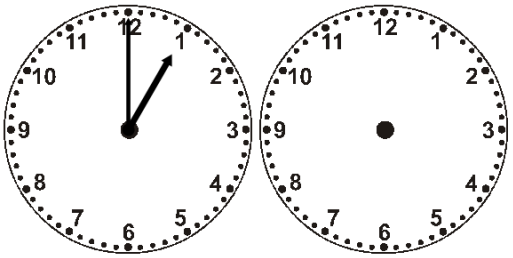

Que horas serão daqui a 1 hora e 30 minutos?